This work is protected by US copyright laws and is for instructors' use only.

Online Instructor's Solutions Manual
to accompany

Applied Mechanics for Engineering Technology

Keith M. Walker
Affiliation

PEARSON
Prentice Hall

Upper Saddle River, New Jersey
Columbus, Ohio

Visit TestBankDeal.com to get complete for all chapters

This work is protected by United States copyright laws and is provided solely for the use of instructors in teaching their courses and assessing student learning. Dissemination or sale of any part of this work (including on the World Wide Web) will destroy the integrity of the work and is not permitted. The work and materials from it should never be made available to students except by instructors using the accompanying text in their classes. All recipients of this work are expected to abide by these restrictions and to honor the intended pedagogical purposes and the needs of other instructors who rely on these materials.

Copyright © 2008 by Pearson Education, Inc., Upper Saddle River, New Jersey 07458.
Pearson Prentice Hall. All rights reserved. Printed in the United States of America. This publication is protected by Copyright and permission should be obtained from the publisher prior to any prohibited reproduction, storage in a retrieval system, or transmission in any form or by any means, electronic, mechanical, photocopying, recording, or likewise. For information regarding permission(s), write to: Rights and Permissions Department.

Pearson Prentice Hall™ is a trademark of Pearson Education, Inc.
Pearson® is a registered trademark of Pearson plc
Prentice Hall® is a registered trademark of Pearson Education, Inc.

Instructors of classes using Walker, *Applied Mechanics for Engineering Technology,* may reproduce material from the instructor's solutions manual for classroom use.

10 9 8 7 6 5 4 3 2 1

PEARSON
Prentice Hall

ISBN-13: 978-0-13-173455-5
ISBN-10: 0-13-173455-5

1-1

$$24 + 8x - 12x = 8x$$
$$8x - 12x - 8x = -24$$
$$x = 2$$

1-2

$$12 + 6x + 3 = 27$$
$$6x = 27 - 12 - 3$$
$$x = 2$$

1-3

$$28 = \frac{3}{4}x + \frac{5}{12}x$$
$$= \frac{9}{12}x + \frac{5}{12}x$$
$$= \frac{14}{12}x$$
$$\frac{28 \times 12}{14} = x$$
$$x = 24$$

1-4

$$① \times 5 \quad 10x + 40y = 100$$
$$② \times -2 \quad -10x + 6y = -20$$
$$46y = 80$$
$$y = 1.74$$

1-5

$$① \times 8 \quad 176x + 24y = 968$$
$$② \times 3 \quad 39x - 24y = 168$$
$$215x + 0 = 1136$$
$$x = 5.28$$

1-6

$$x = \frac{+2 \pm \sqrt{4 - (4)(13)(-8)}}{(2)(13)}$$
$$= \frac{+2 \pm 20.5}{26}$$
$$= 0.865 \text{ or } -0.712$$

1-7

$$(3x)x + \frac{5}{x}(x) = 8(x)$$
$$3x^2 - 8x + 5 = 0$$
$$x = \frac{-(-8) \pm \sqrt{(-8)^2 - (4)(3)(5)}}{6}$$
$$x = \frac{+8 \pm \sqrt{64 - 60}}{6}$$
$$x = 1.67 \text{ or } 1$$

1-8

$a = 35°$ opposite angle
$b = 180 - 35 - 90 = 55°$
$c = 180 - 55 = 125°$

1-9

$a = 80°$ opposite angle
$b = 180 - 80 = 100°$
$c = 100°$ opposite angle

1-10

$a = 90 - 40 = 50°$
$b = 15°$ opposite angle
$c = 180 - 50 - 15 = 115°$
$d = 180 - 115 = 65°$
$e = 65°$ opposite angle

1-11

$\frac{21}{7} = \frac{ED}{5}$ $\quad ED = \frac{21}{7} \times 5 = 15$ in.

1-12

$\frac{CE}{8} = \frac{12.5}{5}$ $\quad CE = \frac{12.5}{5} \times 8 = 20$ m

1-13

$A = 20 \sin 38° = 12.3$ m

1-14

$\cos\theta = \frac{4}{10}$ $\quad \theta = 66.4°$

1-15

$\tan\theta = \frac{6}{A}$ $\quad A = 16.5$ ft

1-16

$\tan 70° = \frac{y}{4}$ $\quad y = 11$ m

1-17

$R = 5$ in $\quad \theta = 36.9°$
$R = 13$ in $\quad \theta = 67.4°$
$R = 17 \quad \theta = 28.1°$

1-18

$\tan 20 = \frac{A}{6}$ $\quad A = 2.18$ in

$\tan 40 = \frac{A}{4}$ $\quad A = 3.36$ ft

$\tan 55 = \frac{20}{A}$ $\quad A = 14$ in.

1-19

$\sin\theta = \frac{25}{40}$ $\quad \theta = 38.7°$

1-20

$\tan 65 = \frac{y}{4}$ $\quad y = 8.58$ mm

1-21

$\sin\theta = \frac{33}{72}$ $\quad \theta = 27.3°$

1-22

$$c^2 = 15^2 + 42^2 - 2(15)(42)\cos 120$$
$$c = 51.2 \text{ cm}$$

1-23

$$c^2 = 15^2 + 25^2 - 2(15)(25)\cos 65$$
$$c = 23.1 \text{ ft}$$

1-24

$$(5.5)^2 = 3^2 + 4^2 - 2(3)(4)\cos\theta$$
$$\theta = 77.36° \text{ (2nd quadrant)}$$
$$\text{or } \theta = 102.6°$$

1-25

$$(CB)^2 = 55^2 + 90^2 - 2(55)(90)\cos 25$$
$$CB = 46.2 \text{ in.}$$

1-26

$$d^2 = 6^2 + 8^2 - 2(6)(8)\cos 130$$
$$d = 12.7 \text{ m}$$

1-27

$$(CD)^2 = (.25)^2 + (.4)^2 - 2(.25)(.4)\cos 16°$$
$$CD = 0.174 \text{ m}$$

1-28

$\frac{A}{\sin 120} = \frac{50}{\sin 20}$ $\quad A = 127$ m.

1-29

$\frac{AC}{\sin 73} = \frac{640}{\sin 42}$ $\quad AC = 913$ ft

$\frac{AD}{\sin 65} = \frac{640}{\sin 42}$ $\quad AD = 865$ ft

1-30

$\frac{d}{\sin 40} = \frac{14}{\sin 105}$ $\quad d = 9.32$ m

1-31

$\cos\theta = \frac{14}{48}$ $\quad \theta = 73°$

1-32

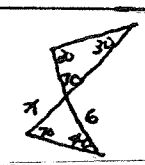

$\frac{6}{\sin 70} = \frac{x}{\sin 40}$

$x = 4.1$ ft

1-33

$\tan\theta = \frac{1}{10}$ $\quad \theta = 5.7°$

included angle $= 11.4°$

1-34

$\cos 50 = \frac{y}{10}$ $\quad y = 6.43$ in.

$h = 10 - 6.43 = 3.57$ in.

1-35

$x = 3.3 \cos 55 = 1.9$ in.
$y = 3.3 \sin 55 = 2.7$ in.

1-36

Corner width $= 1.875 / \cos 30 = 2.17$ in.

1-37 $d^2 = (3.75)^2 + (3.75)^2 - 2(3.75)^2 \cos 120$

$d = 6.49$ cm

1-38

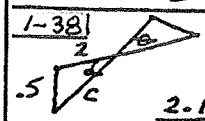

$c^2 = .5^2 + 2^2 - 2(.5)(2)\cos 105$

$c = 2.18$ m

$\frac{2.18}{\sin 105} = \frac{.5}{\sin \alpha}$ $\quad \alpha = 12.8°$

$\therefore \theta = 12.8°$

1-39

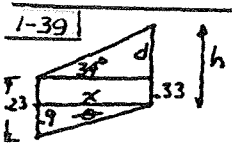

$x^2 = 20^2 - .9^2$

$x = 19.979$

$\tan 34° = \frac{d}{19.979}$

$d = 13.476$

$h = 13.476 + .33 = 13.867$ m

1-40 ① $(BD)^2 = 3^2 + 2^2 - 2(3)(2)\cos 120$

$BD = 4.36$ m

② $(BD)^2 = 3^2 + 2^2 - 2(3)(2)\cos 50$

$BD = 2.29$

A drops $4.36 - 2.29 = 2.07$ m

1-41

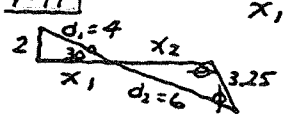

$x_1 = \frac{2}{\tan 30} = 3.47$

$d_1 = \frac{2}{\sin 30} = 4$

$\frac{6}{\sin\theta} = \frac{3.25}{\sin 30}$ $\quad \therefore \theta = 112.7°$

$\phi = 37.3°$

$\frac{x_2}{\sin 37.3} = \frac{3.25}{\sin 30}$ $\quad x_2 = 3.94$

horiz. dist. $= 3.47 + 3.94 = 7.41$ in.

1-42 $\frac{6}{\sin 105} = \frac{2.5}{\sin\theta}$ $\quad \theta = 23.7°$

$\phi = 180 - 23.7 - 105 = 51.3°$

$\frac{d}{\sin 51.3} = \frac{6}{\sin 105}$ $\quad d = 4.85$ m

$x = 2.5 \sin 51.3 = 1.95$ m

1-43

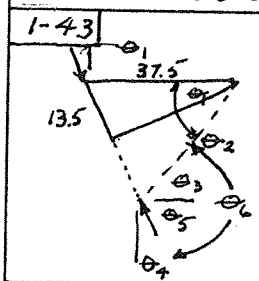

$\sin\theta = \frac{13.5}{37.5}$

$\theta_1 = 21.1°$

$\therefore \theta_2 = 42.2°$

$\theta_3 = 42.2°$

$\theta_4 = 21.1°$

$\theta_5 = 90 - 21.1 = 68.9°$

$\theta_6 = 68.9 + 42.2 = 111.1°$

R1-1 $x = 15 \cos 25 = 13.6$ m

$y = 15 \sin 25 = 6.34$ m

R1-2 $\cos 18 = \frac{4.5}{B}$ $\quad B = 4.73$ m

$\tan 18 = \frac{A}{4.5}$ $\quad A = 1.46$ m

R1-3 $9^2 = 6^2 + 5^2 - 2(6)(5)\cos\theta$

$\theta = 70.5$

or $\theta = 109.5°$ (2nd quadrant)

R1-4 $\frac{3.5}{\sin\phi} = \frac{2.8}{\sin 40}$ $\quad \phi = 53.5°$

$\theta = 180 - 40 - 53.5 = 86.5°$

R1-5 $(160)^2 = (120)^2 + (85)^2 - 2(120)(85)\cos\theta$

$\theta = 101°$

R1-6 $\frac{5}{\sin 40} = \frac{3}{\sin\theta}$ $\quad \theta = 22.69°$

$\phi = 180 - 22.69 - 40 = 117.3°$

$\frac{R}{\sin 117.3} = \frac{5}{\sin 40}$ $\quad R = 6.91$ m

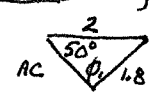

R1-7 original triangle ABC

$\frac{2}{\sin\phi_1} = \frac{1.8}{\sin 50}$ $\quad \phi_1 = 58.3°$

$180 - 50 - 58.3 = 71.7°$

$\frac{AC}{\sin 71.7} = \frac{1.8}{\sin 50}$ $\quad AC = 2.23$

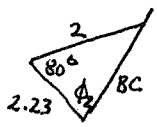

final triangle ABC

$(BC)^2 = 2^2 + 2.23^2 - 2 \times 2.23 \cos 80°$

$BC = 2.72$

$\frac{2}{\sin\phi_2} = \frac{2.72}{\sin 80}$ $\quad \phi_2 = 46.4°$

$\theta = 71.7 - 46.4 = 25.3°$

R1-8

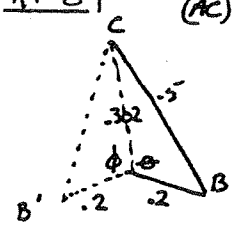

$(AC)^2 = .5^2 + .2^2 - 2(.2)(.5)\cos 6°$

$AC = 0.302$

$\frac{.302}{\sin 6°} = \frac{.5}{\sin\theta}$ $\quad \theta = 170°$

$\phi = 360 - 170 - 80 - 70$

$= 40°$

$(CB')^2 = (.2)^2 + (.302)^2 - 2(.2)(.302)\cos 40$

$CB' = 0.197$ m

R1-9 $(AB)^2 = (20)^2 + (60)^2 - 2(20)(60)\cos 115$

$AB = 70.81$

$\frac{20}{\sin\phi} = \frac{70.81}{\sin 115}$ $\quad \phi = 14.8°$

R1-10

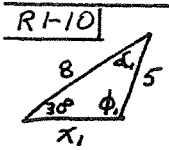

$\frac{8}{\sin\phi_1} = \frac{5}{\sin 30}$ $\quad \phi_1 = 126.87°$

$\therefore \alpha_1 = 23.13°$

$\frac{x_1}{\sin 23.13} = \frac{5}{\sin 30}$ $\quad x_1 = 3.928$

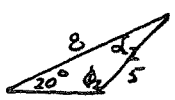

$\frac{8}{\sin\phi_2} = \frac{5}{\sin 20}$ $\quad \phi_2 = 146.82°$

$\therefore \alpha_2 = 13.18°$

$\frac{x_2}{\sin 13.18} = \frac{5}{\sin 20}$ $\quad x_2 = 3.333$

horiz. dist. of C $= 3.928 - 3.333 = 0.595$ in

R1-11 $(40)^2 = (35)^2 + (45)^2 - 2(35)(45)\cos\theta$

$\theta = 58.4°$

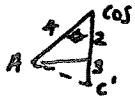

R1-12 $AC^2 = 4^2+5^2-2\times4\times5\cos 143.1$

$AC = 8.54$

$h = 5\sin 36.9 = 3$

$\cos\theta = 2/4 \quad \theta = 60°$

$(AC')^2 = 4^2+5^2-2\times4\times5\cos 60$

$AC' = 4.58$

$\Delta AC = 3.96$ in

2-1 $R = 42.7$ lb $\angle 8/3$

2-2 60.2 lb $\angle 73.9$ $\quad 126$ lb $\angle 71.6$ $\quad 1060$ lb $\angle 32.6$

2-3 $R = 80.8$ lb $\angle 21.8$ $\quad R = 539$ lb $\angle 68.2$

$R = 7210$ lb $\angle 32.7$

2-4 $R = 15.2$ kN $\angle 23.2°$

$R = 10.2$ MN $\angle 78.7$

$R = 25$ N $\angle 36.9$

2-5 $R = 632$ N $\angle 3/8$

2-6 $R = 17$ lb $\angle 15/8$

2-7 $\tan\theta = \frac{250}{1500} \quad \theta = 9.5°$

$\therefore R = 1.5$ kN $\angle 29.5°$

2-8 $R = \sqrt{(1.5)^2+4^2} = 4.27$

$\tan\theta = \frac{4}{1.5} \quad \theta = 69.4°$

$69.4+12 = 81.4°$

$R = 4.27$ kN $\angle 81.4°$

2-9

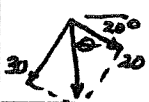

$R = \sqrt{30^2+20^2}$

$= 36.1$ lb $\angle 76.3°$

$\tan^{-1}\frac{30}{20} = 56.3°$

$56.3+20 = 76.3°$

2-10 $R^2 = 120^2+250^2-2(120)(250)\cos 122$

$R = 300$ N $\angle 80°$

$\frac{330}{\sin 122} = \frac{250}{\sin\theta} \quad \theta = 40°$

$40+40 = 80°$

2-11 $R^2 = 30^2+40^2-2(30)(40)\cos 130$

$R = 63.6$ kN $\angle 38.8°$

$\frac{\sin\phi}{40} = \frac{\sin 50}{63.5} \quad \phi = 28.8°$

2-12 $R^2 = 20^2+15^2-2(20)(15)\cos 100$

$R = 27$ lb $\angle 61.8°$

$\frac{27}{\sin 100} = \frac{20}{\sin\theta} \quad \theta = 46.8°$

$46.8+15 = 61.8°$

2-13 $R^2 = (6.5)^2+(8)^2-2(6.5)(8)\cos 151.6°$

$R^2 = 197.7$

$R = 14.1$ kN $\angle 34.5°$

$\frac{6.5}{\sin\phi} = \frac{14.1}{\sin 151.6} \quad \phi = 12.7°$

$21.8+12.7 = 34.5°$

2-14 $R^2 = 400^2+150^2-2(400)(150)\cos 40$

$R = 301$ lb $\angle 48.7$

$\frac{301}{\sin 40} = \frac{150}{\sin\theta} \quad \theta = 18.7°$

$30+18.7 = 48.7°$

2-15

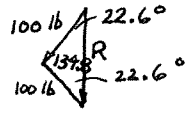

$\sin\theta = \frac{2.5}{6.5} \quad \theta = 22.6°$

$\frac{R}{\sin 134.8} = \frac{100}{\sin 22.6°}$

$R = 185$ lb ↓

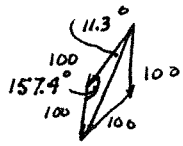

$\frac{R}{\sin 157.4} = \frac{100}{\sin 11.3}$

$R = 196$ lb $\angle 11.3°$

2-16

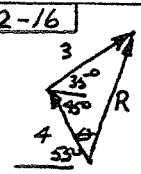

$\tan\theta = \frac{3}{4} \quad \theta = 36.9°$

$180-55-36.9 = 88.1°$

$R = 5$ kips $\angle 88.1°$

2-17 $P_x = 25\sin 20 = 8.55$ lb ←

$P_y = 25\cos 20 = 23.5$ lb ↓

$P_x = 2\cos 50 = 1.29$ kips →

$P_y = 2\sin 50 = 1.53$ kips ↑

$P_x = 20\cos 30 = 17.3$ lb ←

$P_y = 20\sin 30 = 10$ lb ↑

2-18 $F_x = 8/17 \times 85 = 40$ N →

$F_y = 15/17 \times 85 = 75$ N ↑

$F_x = .707\times 40 = 28.3$ kN ←

$F_y = .707\times 40 = 28.3$ kN ↓

$F_x = 4/5 \times 120 = 96$ N →

$F_y = 3/5 \times 120 = 72$ N ↑

$F_x = 12/13 \times 52 = 48$ kN ←

$F_y = 5/13 \times 52 = 20$ kN ↓

2-19 $F_y = 30$ lb ↑ $\quad F_x = 52$ lb →

$F_y = 75.2$ kips ↓ $\quad F_x = 27.4$ kips ←

$v_y = 400$ ft/sec ↑ $\quad v_x = 300$ ft/sec ←

$v_y = 16$ mph ↓ $\quad v_x = 30$ mph ←

2-20 $F_x = 200\cos 38 = 158$ lb ←

$F_y = 200\sin 38 = 123$ lb ↑

$F_x = 28\sin 25 = 11.8$ ft/sec ←

$F_y = 28\cos 25 = 25.4$ ft/sec ↓

$F_x = 190\sin 63 = 169$ lb →

$F_y = 190\cos 63 = 86.3$ lb ↑

$F_x = 860\cos 20.5 = 806$ lb →

$F_y = 860\sin 20.5 = 301$ lb ↓

2-21 $F_x = 1.8\cos 80 = 0.313$ kN →

$F_y = 1.8\sin 80 = 1.77$ kN ↓

2-22 $A_x = 637.6\cos 45 = 451$ N →

$A_y = 451$ N ↓

2-23

$P_y = 100 \sin 40 = 64.3\ N$ ↘ 20

$P_x = 100 \cos 40 = 76.6\ N$ ↗ 20°

$Q_y = 12 \cos 10 = 11.8\ kN$ ↘ 70°

$Q_x = 12 \sin 10 = 2.1\ kN$ ↗ 20°

$R_y = 40 \sin 16.8 = 11.6\ N$ ↘ 70°

$R_x = 40 \cos 16.8 = 38.3\ N$ ↗ 20°

2-24

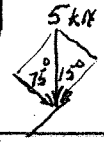

$\cos 75 = \frac{P}{5}$

$P = 1.29\ kN$

2-25 $F_x = 20 \sin 30 = 10\ lb$ ↗ 15°

2-26 $P_y = 80 \sin 32 = 42.4\ N$ ↘ 70°

$P_x = 80 \cos 32 = 67.8\ N$ ↗ 20°

2-27

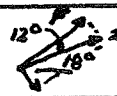

$\cos 12° = \frac{F}{25}$

$F = 24.5\ lb$ ↗ 30°

2-28

$P_x = 400 \cos 10°$

$= 394\ N$ ↗ 10°

$P_y = 400 \sin 10°$

$= 69.5\ N$ ↘ 10°

2-29 $R_y = \frac{4}{5} \times 50 + \frac{5}{13} \times 52 = 60\ N$ ↑

$R_x = \frac{12}{13} \times 52 - \frac{3}{5} \times 50 = 19\ N$ →

$R = 62.6\ N$ ↗ 10 (3)

2-30 $R_y = \frac{3}{5} \times 50 + \frac{1}{4.12} \times 100 = 54.3\ lb$ ↑

$R_x = \frac{4}{5} \times 50 + 65 - 25 - \frac{4}{4.12} \times 100 = 17\ lb$ ←

$R = 56.9\ lb$ ↖ 72.6°

2-31 $R_x = \frac{15}{17}(204) - 160 \sin 15 + 70 \cos 65$

$= 168.2$

$R_y = \frac{8}{17}(204) - 160 \cos 15 - 70 \sin 65$

$= -73.9$

$R = 184\ N$ ↘ 23.7°

2-32 $R_x = 90 \sin 75 - 70 \cos 10 - \frac{5}{13} \times 104$

$= -22$

$R_y = +80 + 90 \cos 75 + 70 \sin 10 + \frac{12}{13} \times 104$

$= +211.5$

$R = 213\ lb$ ↖ 84.1°

2-33 $R_x = 4 \sin 20 + 2 - 3 \cos 30 - 5 \sin 15$

$= -0.524$

$R_y = 4 \cos 20 - 3 \sin 30 + 5 \cos 15$

$= +7.09$

$R = 7.11\ kN$ ↖ 85.8°

2-34 $R_x = -1200 \cos 20 - 700 \sin 35$

$= -1530$

$R_y = 1200 \sin 20 - 700 \cos 35 - 800$

$= -963.4$

$R = 1810\ lb$ ↘ 57.8°

2-35 $R_x = \frac{12}{13} \times 52 - 20 - \frac{3}{5}(30) - 40 \cos 80$

$= +3.054$

$R_y = \frac{5}{13}(52) + \frac{4}{5}(30) - 40 \sin 80$

$= 4.608$

$R = 5.53\ kN$ ↗ 56.5°

2-36 $R_x = 70 \cos 25 + 150 \sin 30 + 200 \cos 70$

$= 206.8$

$R_y = 70 \sin 25 + 150 \cos 30 + 200 \sin 70$

$= 87.6$

$R = 225\ lb$ ↗ 23°

2-37 $R_x = -40 \sin 20 - 20 \cos 40 + \frac{12}{13}(39)$

$= +6.99$

$R_y = 40 \cos 20 - 20 \sin 40 - \frac{5}{13} \times 39$

$= 9.73$

$R = 12\ lb$ ↗ 54.3°

R2-1 $R = 65\ N$ (12, 5)

$R = 8.54\ kN$ ↗ 8 (3) $\quad R = 102\ N$ ↗ 15 (8)

R2-2 $\tan\theta = \frac{6}{3} \quad \theta = 63.4°$

$180 - 30 - 63.4 = 86.6°$

$R = 6.7\ kips$ ↘ 86.6°

R2-3 $R_x = -180 \cos 45 - 300 \cos 10$

$= -422.7$

$R_y = 180 \sin 45 + 300 \sin 10$

$= +179.4$

$R = 459\ N$ ↖ 23°

R2-4 $F_x = 80 \sin 15 = 20.7\ lb$ ←

$F_y = 80 \cos 15 = 77.3\ lb$ ↓

$v_x = 19 \cos 37 = 15.2\ ft/sec$ ←

$v_y = 19 \sin 37 = 11.4\ ft/sec$ ↑

$F_x = 2 \cos 48 = 1.34\ lb$ →

$F_y = 2 \sin 48 = 1.49\ lb$ ↓

$F_x = 420 \cos 21.8 = 390\ lb$ ←

$F_y = 420 \sin 21.8 = 156\ lb$ ↓

R2-5 $v_x = 6 \cos 55 = 3.44\ m/s$ ←

$v_y = 6 \sin 55 = 4.91\ m/s$ ↓

$s_x = 18 \sin 10 = 3.13\ m$ →

$s_y = 18 \cos 10 = 17.7\ m$ ↑

$a_x = \frac{15}{17}(68) = 60\ m/s^2$ ←

$a_y = \frac{8}{17}(68) = 32\ m/s^2$ ↑

$P_x = \frac{2}{3.605}(65) = 36.1\ N$ →

$P_y = \frac{3}{3.605}(65) = 54.1\ N$ ↑

R2-6 initial $F_x = 3 \cos 6 = 2.98\ kN$ ↗ 40°

Final $F_x = 3 \cos 15 = 2.9\ kN$ ↗ 40°

R2-1 $F_x = -400\cos 10 + 150\cos 50 + 200\sin 15$
$= -245.7$
$F_y = +300 + 400\sin 10 + 150\sin 50 - 200\cos 15$
$= +291.2$
$R = 381\ N\ \angle 49.8°$

R2-8 $R_x = 120 - \frac{12}{13}(26) - \frac{8}{17}(170)$
$= +16$
$R_y = -90 - \frac{5}{13}(26) + \frac{15}{17}(170)$
$= +50$
$R = 52.5\ N\ \angle 72.3°$

3-1 $M_A = -12\times 2 - 9\times 1 - 24\times 2 + 10\times 4 + 30\times 3 - 16\times 3$
$M_A = 1\ lb\text{-}ft$ ↺

3-2 $M_A = -48\times 2 + 36\times 1 - 20\times 4 + 15\times 3$
$M_A = 95\ N\cdot m$ ↻

3-3 $M_A = +(60)(20) + (36)(32)$
$M_A = 2350\ lb\text{-}in$ ↺

3-4 $M_A = -5.66(.5) - 3(.5) - 5.2(.3) - 4(.4)$
$M_A = 7.49\ Nm$ ↻

3-5 $M_A = -160(7) + 400(10) - 800(2)$
$M_A = 1280\ lb\text{-}ft$ ↺

3-6 $M_A = -800(5\sin 38)$
$= 2460\ N\cdot m$ ↻

3-7 $M_A = 850(63\sin 30) = 26{,}800\ lb\text{-}in$ ↻

3-8 $M_C = 1800\times 2.3 = 4140\ N\cdot m$ ↺
$M_B = (1800)(1.7) = 3060\ N\cdot m$ ↺

3-9 $M_A = 360(24) - 150(18) = 5940\ lb\text{-}in$ ↺

3-10 $M_P = -36(15) + 15(8) = 420\ lb\text{-}in$ ↻

3-11 $M_A = F\times d$
$500 = P\cos 28(1.8)$ $\quad P = 315\ N\ \angle 75°$

3-12 $M_A = 200(3) + 360(6) - 150(4)$
$= 2160\ Nm$ ↺

3-13 $M_A = 90(.1) - 120(.24)$
$= 19.8\ N\cdot m$ ↻

3-14 $M_A = -60(3) + 240(1) + 200(0) + 80(0)$
$= 60\ kN\cdot m$ ↻

3-15 $M_A = (1200\cos 20)1 - (1200\sin 20)9.5 + (600)4.5 + (160)1.5 + (120)6$
$= 889\ lb\text{-}ft$ ↺

3-16 $M_B = (500\sin 15)(2\cos 25) + (500\cos 15)(2\sin 25)$
$= 643\ Nm$ ↻
$643 = F\times .8\cos 25$
$F = 887\ N$

3-17 $M_A = -4000(8) - 1500(68)$
$= -134{,}000\ lb\text{-}in$
$= 11.2\ Kip\text{-}ft$ ↻
$M_B = 4000(38) - 1500(22)$
$= 119{,}000\ lb\text{-}in$
$= 9.92\ Kip\text{-}ft$ ↺

3-18 Moment about wheels = hitch load × 2
$= 45\times 2$
$= 90\ N\cdot m$
Moment about wheels = dolly load × 1.5
90 = dolly load × 1.5
dolly load = 60N

3-19 Top Arm $M_B = (30\cos 21.1)(34)$
$= 952\ lb\text{-}in$ ↺
Bottom Arm $M_C = (30\cos 21.1)(32.77)$
$= 917\ lb\text{-}in$ ↻
∴ greater moment in upper arm

3-20 $M_A = M_B = 8(2) = 16\ N\cdot m$ ↻

3-21 $M_A = 1.294(.3) - 2(.5)$
$= 0.612\ kN\cdot m$ ↻

3-22 $M_A = -10(4\cos 10) + 8(6)$
$= 8.6\ lb\text{-}ft$ ↺

3-23
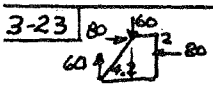

$M_A = -80(2) - 60(4.2) = -412$
$= 412\ lb\text{-}ft$ ↻

3-24
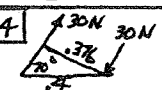

$M_A = 30\times .376$
$= 11.3\ N\cdot m$ ↻

3-25 $M_A = 10(8) - 25(15)$
$= 280\ lb\text{-}in$ ↻

3-26
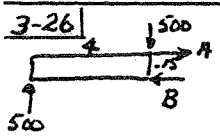

$500(4) = F\times .5$
$F = 13{,}300$
∴ $A = 13{,}300$ →
$B = 13{,}300$ ←

3-27

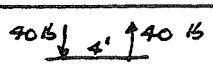

$M = 20\times 8$
$= 160$

3-28

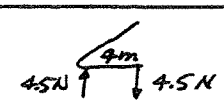

$6\times 3 = F(4)$
$F = 4.5\ N$

3-29

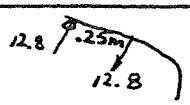

$0.4(8) = F(.25)$
$F = 12.8\ kN$

3-30

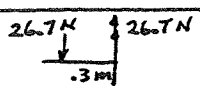

$4(2000) = F(300)$
$F = 26.7\ N$

3-31

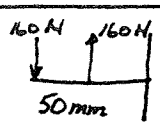

$4(2000) = 50F$
$F = 160\ N$

R3-1

$M_A = -24(4) + 10(0) - 30(1) + 16(3) - 6(1) - 8(2) + 8(1)$

$= 92\ N\cdot m$ ↻

R3-2

$M_A = 1200(15\cos 18) = 17{,}120\ lb\text{-}ft$ ↻

$17{,}120 = B(8\sin 20)$

$B = 6260\ lb\ \angle 38°$

R3-3

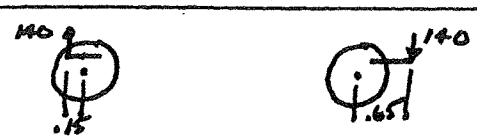

$M_A = 140 \times .15 = 21\ N\cdot m$ ↻

$M_A = 140 \times .65 = 91\ N\cdot m$ ↻

R3-4

$M_A = -10(1.5) - 30(1) = 45\ N\cdot m$ ↻

$M_B = -10(1.5) - 30(1) = 45\ N\cdot m$ ↻

R3-5

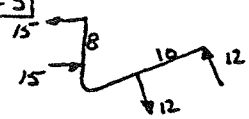

$15(B) = F(10)$

$F = 12\ lb$

4-1

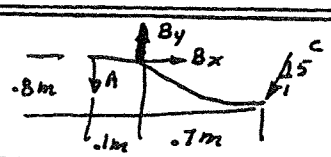

4-2

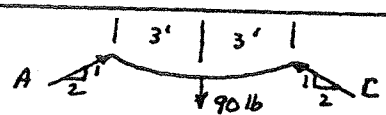

4-3

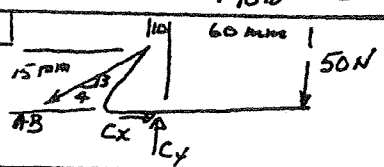

4-4

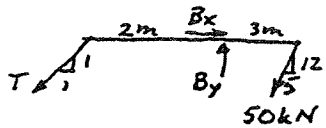

4-5

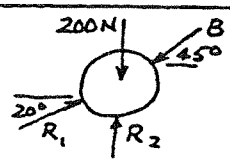

4-6

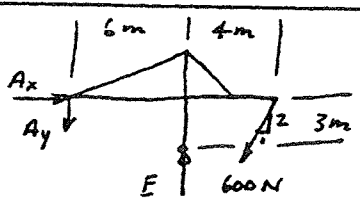

4-7

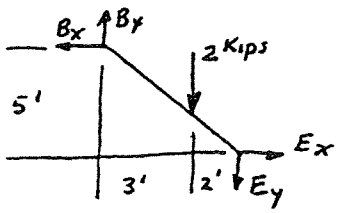

4-8

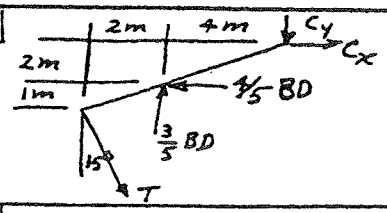

4-9

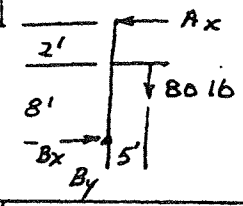

4-10

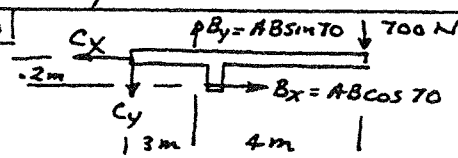

4-11

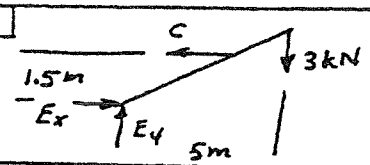

4-12

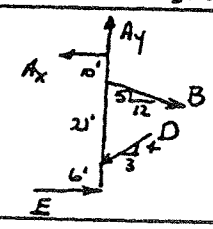

4-13

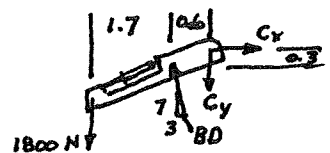

4-14

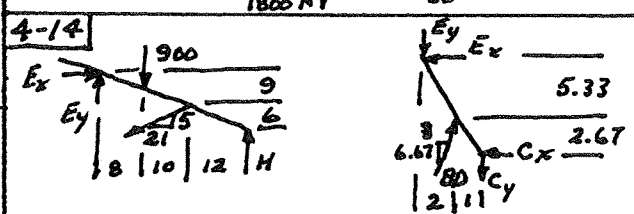

4-15

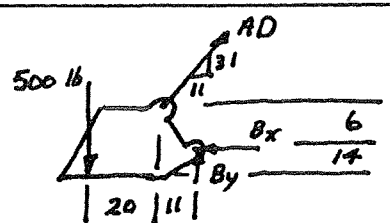

4-16

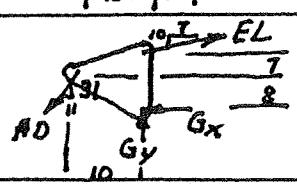

4-17

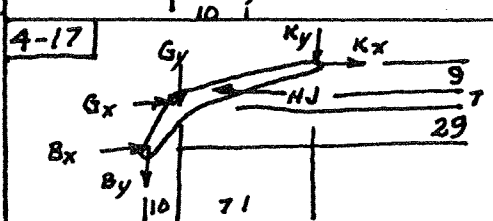

4-18

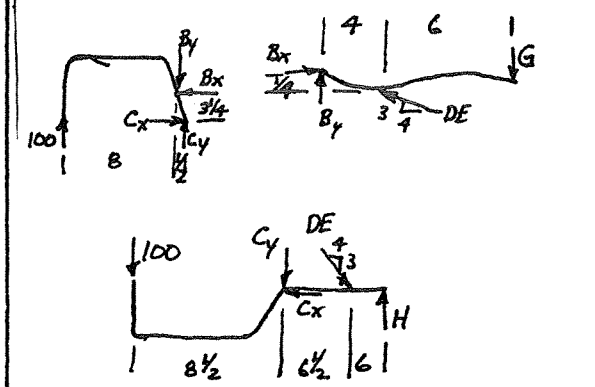

4-19

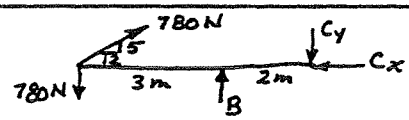

4-20

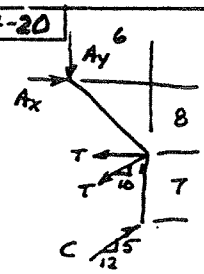

4-21

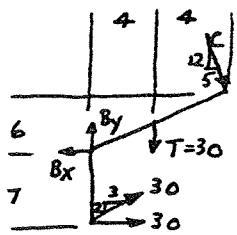

4-22

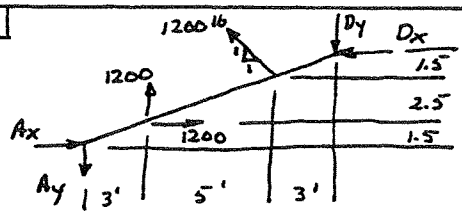

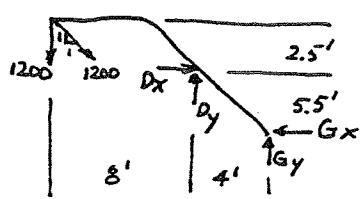

4-23

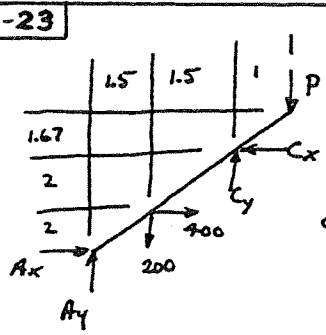

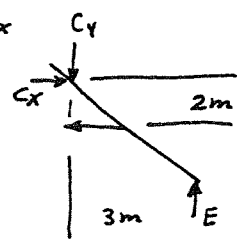

4-24

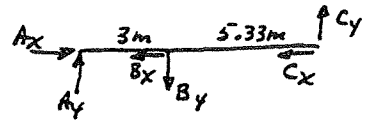

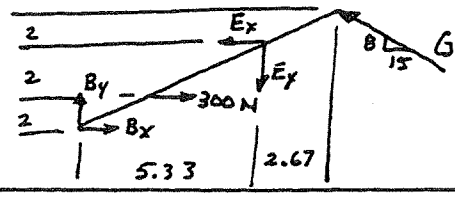

4-25

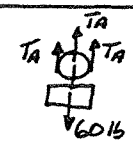

$\Sigma F_y = 0$

$3T_A = 60$

$T_A = 20$ lb

4-26

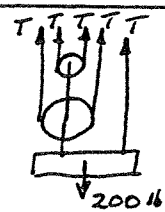

$\Sigma F_y = 0$

$5T = 200$

$T = 40$ lb

4-27

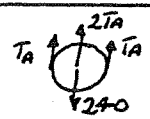

$\Sigma F_y = 0$

$4T_A = 240$

$T_A = 60$ lb

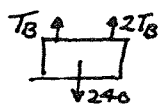

$\Sigma F_y = 0$

$3T_B = 240$

$T_B = 80$ lb

4-28

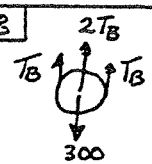

$\Sigma F_y = 0$

$4T_B = 300$

$T_B = 75$ kg

4-29

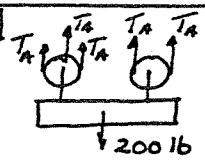

$\Sigma F_y = 0$

$5T_A = 200$

$T_A = 40$ lb

Top Pulley

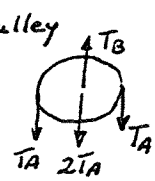

$\Sigma F_y = 0$

$T_B = 4T_A = 4 \times 40$

$T_B = 160$ lb

4-30

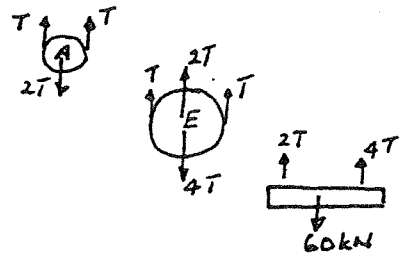

$6T = 60$

$T = 10\ kN$

4-31

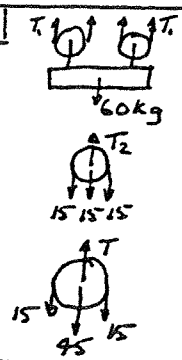

$4T_1 = 60$

$T_1 = 15\ kg$

$T_2 = 45\ kg$

$T = 75\ kg$

$= 736\ N$

4-32

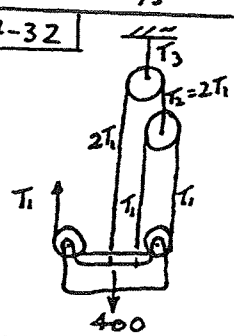

$5T_1 = 400$

$T_1 = 80\ lb$

$T_2 = 2 \times 80$
$= 160\ lb$

$T_3 = 4T_1$ or $2T_2$

$T_3 = 320\ lb$

4-33

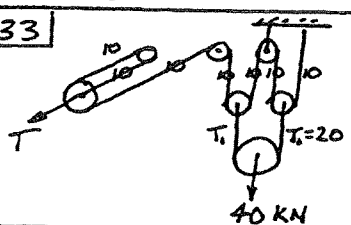

$2T_1 = 40$

$T_1 = 20$

$T = 3 \times 10$

$T = 30\ kN$

4-34

FBD of C

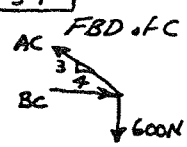

$\Sigma F_y = 0$

$\frac{3}{5} AC = 600$

$AC = 1000\ N\ T$

$\Sigma F_x = 0$

$\frac{4}{5} \times 1000 = BC$

$BC = 800\ N\ C$

4-35

FBD of B

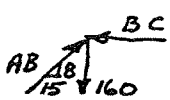

$\Sigma F_y = 0$

$\frac{8}{17} AB = 160$

$AB = 340\ lb\ C$

$\Sigma F_x = 0$

$\frac{15}{17} \times 340 = BC$

$BC = 300\ lb\ C$

4-36

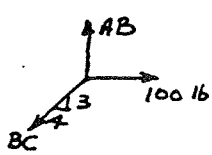

FBD of B

$\Sigma F_x = 0$

$\frac{4}{5} BC = 100$

$BC = 125\ lb\ T$

$\Sigma F_y = 0$

$AB = \frac{3}{5} \times 125$

$AB = 75\ lb\ T$

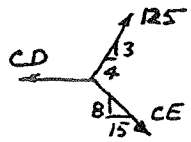

FBD of C

$\Sigma F_y = 0$

$\frac{8}{17} CE = \frac{3}{5} \times 125$

$CE = 160\ lb\ T$

$\Sigma F_x = 0$

$CD = \frac{4}{5}(125) + \frac{15}{17}(160)$

$CD = 241\ lb\ T$

4-37

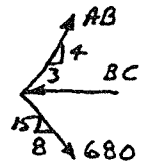

FBD of B

$\Sigma F_y = 0$

$\frac{4}{5} AB - \frac{15}{17}(680) = 0$

$AB = 750\ N\ T$

$\Sigma F_x = 0$

$BC = \frac{8}{17}(680) + \frac{3}{5}(750)$

$BC = 770\ N\ C$

4-38

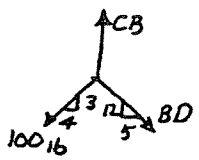

FBD of B

$\Sigma F_x = 0$

$\frac{5}{13} BD = \frac{4}{5}(100)$

$BD = 208\ lb\ T$

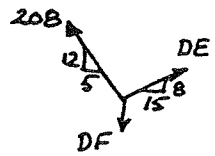

FBD of D

$\Sigma F_x = 0$

$\frac{15}{17} DE = \frac{5}{13}(208)$

$DE = 90.7\ lb\ T$

$\Sigma F_y = 0$

$DF = \frac{8}{17}(90.7) + \frac{12}{13}(208)$

$DF = 234\ lb\ T$

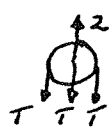

FBD of F

$\Sigma F_y = 0$

$3T = 234$

$T = 78.2\ lb$

FBD of G

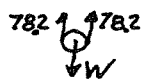

ΣF_y

$W = 156\ lb$

4-39

FBD of B

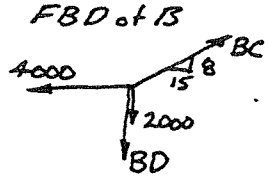

$\Sigma F_x = 0$

$\frac{15}{17} BC = 4000$

$BC = 4530\ lb\ T$

$\Sigma F_y = 0$

$BD + 2000 = \frac{8}{17}(4530)$

$BD = 130\ lb\ T$

4-40

FBD of A

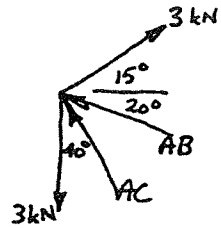

$\Sigma F_y = 0$

$AC \sin 50 + AB \sin 20 + 3 \sin 15 = 3$

$AC = 2.9 - .446\,AB \quad \cdots (1)$

$\Sigma F_x = 0$

$3 \cos 15 = AB \cos 20 - AC \cos 50$

Subst. (1)

$AB = 1.59\ kN\ C$

$\therefore AC = 2.19\ kN\ C$

4-41

FBD of D

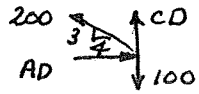

$\Sigma F_x = 0$

$AD = \frac{4}{5}(200)$

$= 160$ lb

4-42

FBD of B

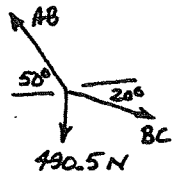

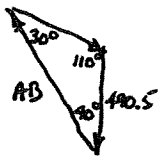

$\frac{490.5}{\sin 30} = \frac{AB}{\sin 110}$

$AB = 922$ N T

$\frac{490.5}{\sin 30} = \frac{BC}{\sin 40}$

$BC = 631$ N T

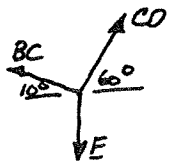

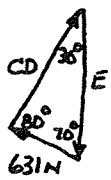

FBD of C

$\frac{631}{\sin 30} = \frac{CD}{\sin 70}$

$CD = 1190$ N T

$\frac{E}{\sin 80} = \frac{631}{\sin 30}$

$E = 1242$ N

$= 126$ kg

4-43

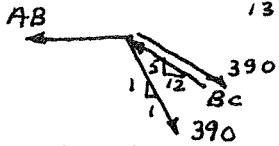

FBD of B

$\Sigma F_y = 0$

$\frac{5}{13}BC = \frac{5}{13}(390) + .707(390)$

$BC = 1107$ N

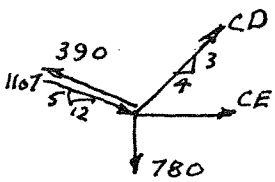

FBD of C

$\Sigma F_y = 0$

$\frac{5}{13}(390) + \frac{3}{5}CD$

$= \frac{5}{13}(1107) + 780$

$CD = 1760$ N T

4-44

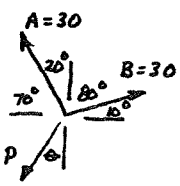

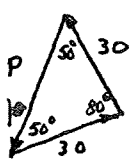

$\frac{P}{\sin 80} = \frac{30}{\sin 50}$

$P = 38.6$ [illegible]

4-45

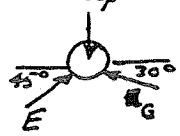

FBD Top roller

$\Sigma F_x = 0$

$E\cos 45 = G\cos 30$

$E = 1.225G$ - - - - ①

$\Sigma F_y = 0$

$E\sin 45 + G\sin 30 = 50$

Subst ①

$G = 36.6$

$E = 44.8$

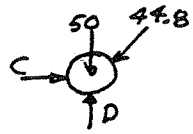

FBD middle roller

$\Sigma F_x = 0$

$C = 44.8\cos 45$

$= 31.7$ lb

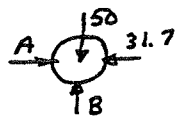

FBD left roller

$\Sigma F_x = 0$

$A = 31.7$ lb →

$\Sigma F_y = 0$

$B = 50$ lb ↑

4-46

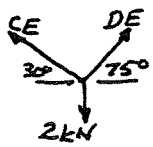

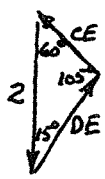

FBD of E

$\frac{CE}{\sin 15} = \frac{2}{\sin 105}$

$CE = 0.536$ kN T

$\frac{DE}{\sin 60} = \frac{2}{\sin 105}$

$DE = 1.79$ kN T

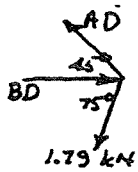

FBD of D

$\Sigma F_y = 0$

$1.79\sin 75 = AD\sin 45$

$AD = 2.45$ kN T

$\Sigma F_x = 0$

$BD = 2.45\cos 45 + 1.79\cos 75$

$BD = 2.2$ kN C

4-47

$\tan\theta = \frac{.25}{15}$ $\theta = 1°$

& $\sin\theta \approx \tan\theta$

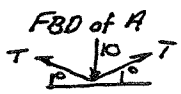

FBD of A

$\Sigma F_y = 0$

$2(T\sin 1°) = 10$

$T = 300$ lb

4-48

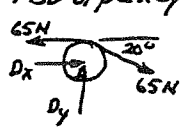

FBD of pulley

$\Sigma F_y = 0$

$D_y = 65\sin 20 = 22.2$ N

$\Sigma F_x = 0$

$D_x + 65\cos 20 = 65$

$D_x = 3.9$ N

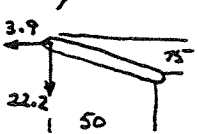

$M_B = 3.9(.075) + 22.2(.050)$

$M_B = 1.4$ N·m ↺

4-49

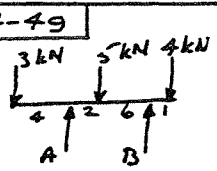

$\Sigma M_A = 0$

$5(2) + 4(9) = 3(4) + B(8)$

$B = 4.25$ kN ↑

$\Sigma F_y = 0$

$4.25 + A = 3 + 5 + 4$

$A = 7.75$ kN ↑

4-50

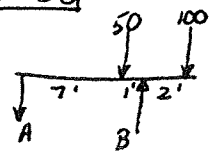

$\Sigma M_A = 0$

$8B = 50(7) + 100(10)$

$B = 169 \text{ lb} \uparrow$

$\Sigma F_y = 0$

$A + 50 + 100 = 169$

$A = 19 \text{ lb} \downarrow$

4-51

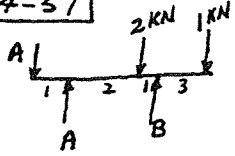

$\Sigma M_A = 0$

$.8(1) + 4B = 2(3) + 1(7)$

$B = 3.05 \text{ kN} \uparrow$

$\Sigma F_y = 0$

$A + 2 + 1 = 0.8 + 3.05$

$A = 0.85 \text{ kN} \downarrow$

4-52

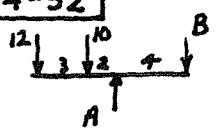

$\Sigma M_B = 0$

$4A = 10 \times 6 + 9 \times 12$

$A = 42 \text{ kN} \uparrow$

$\Sigma M_A = 0$

$4B = 2 \times 10 + 12 \times 5$

$B = 20 \text{ kN} \downarrow$

4-53

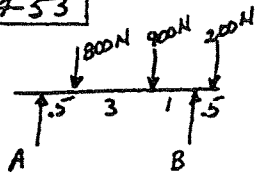

$\Sigma M_A = 0$

$800(.5) + 900(3.5)$

$+ 200(5) = B(4.5)$

$B = 1.01 \text{ kN} \uparrow$

$\Sigma F_y = 0$

$800 + 900 + 200 = 1010 + A$

$A = 890 \text{ N} = 0.89 \text{ kN} \uparrow$

4-54

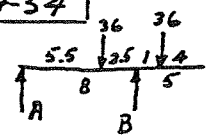

$\Sigma M_A = 0$

$8B = 36(5.5) + 36(9)$

$B = 65.2 \text{ kN} \uparrow$

$\Sigma M_B = 0$

$8A + 36(1) = 36(2.5)$

$A = 6.8 \text{ kN} \uparrow$

4-55

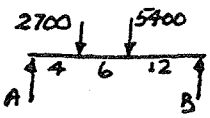

$\Sigma M_A = 0$

$22B = 2700(4) + 5400(10)$

$B = 2950 \text{ N} \uparrow$

$\Sigma M_B = 0$

$22A = 5400(12) + 2700(18)$

$A = 5150 \text{ N} \uparrow$

4-56

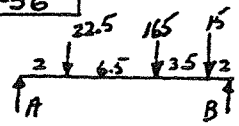

$\Sigma M_A = 0$

$14B = 22.5(2) + 165(8.5)$

$+ 15(12)$

$B = 116 \text{ kN} \uparrow$

$\Sigma F_y = 0$

$A + 116 = 22.5 + 165 + 15$

$A = 86.5 \text{ kN} \uparrow$

4-57

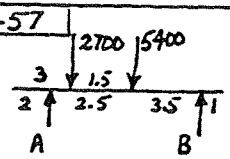

$\Sigma M_A = 0$

$2700(1) + 5400(2.5) = 6B$

$B = 2.7 \text{ kN} \uparrow$

$\Sigma M_B = 0$

$6A = 5400(3.5) + 2700(1.5)$

$A = 5.4 \text{ kN} \uparrow$

4-58

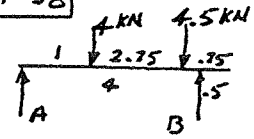

$\Sigma M_A = 0$

$4B = 4(1) + 4.5(3.75)$

$B = 5.22 \text{ kN} \uparrow$

$\Sigma F_y = 0$

$A + 5.22 = 4 + 4.5$

$A = 3.28 \text{ kN} \uparrow$

4-59

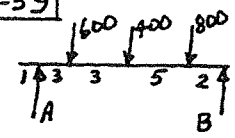

$\Sigma M_B = 0$

$13A = 800(2) + 400(7) + 600(10)$

$A = 800 \text{ lb} \uparrow$

$\Sigma M_A = 0$

$13B = 600(3) + 400(6) + 800(11)$

$B = 1000 \text{ lb} \uparrow$

4-60

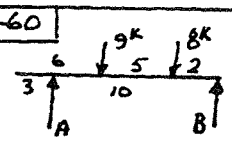

$\Sigma M_A = 0$

$10B = 9(3) + 8(8)$

$B = 9.1 \text{ Kips} \uparrow$

$\Sigma F_y = 0$

$A = 17 - 9.1$

$A = 7.9 \text{ Kips} \uparrow$

4-61

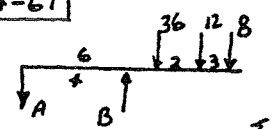

$\Sigma M_A = 0$

$4B = 30(5) + 12(8) + 14(11)$

$B = 100 \text{ kN} \uparrow$

$\Sigma F_y = 0$

$A + 30 + 12 + 14 = 100$

$A = 44 \text{ kN} \downarrow$

4-62

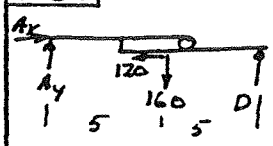

$\Sigma M_D = 0$

$A_y(10) = 5(160)$

$A_y = 80 \text{ lb}$

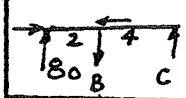

$\Sigma M_C = 0$

$4B = 80(6)$

$B = 120 \text{ lb } T$

4-63

FBD Frame

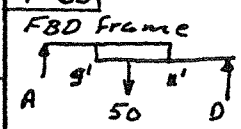

$\Sigma M_D = 0$

$50(11) = A(20)$

$A = 27.5 \text{ lb}$

FBD of AC

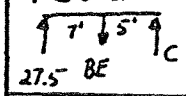

$\Sigma M_C = 0$

$5BE = 12(27.5)$

$BE = 66 \text{ lb } T$

4-64

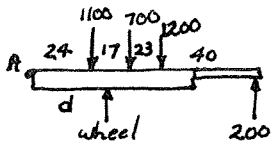

$\Sigma F_y = 0$

wheel + 200 = 3000

wheel = 2800 lb

$\Sigma M_A = 0$

$(200)(104) + 2800d = (1100)(24) + 700(41)$

$+ 1200(64)$

$d = 39.7 \text{ in.}$

4-65

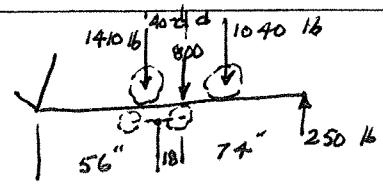

$\Sigma M_A = 0$

$(800)(18) + 1040d = 1410(40-d) + 250(92)$

$d = 26.5''$

4-66

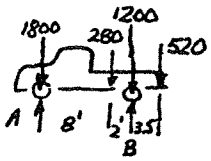

$\Sigma M_A = 0$

$10B = (280)8 + (1200)10 + (520)13.5$

$B = 2130$ lb ↑

$\Sigma M_B = 0$

$10A + (520)3.5 = (280)2 + (1800)10$

$A = 1670$ lb ↑

4-67

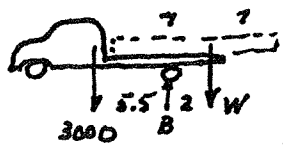

$\Sigma M_B = 0$

$3000 \times 5.5 = W \times 2$

$W = 8250$ lb

$\frac{8250}{800} = 10.3$

wheels lift @ 11

4-68

FBD trailer

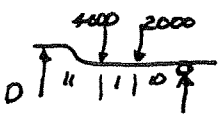

$\Sigma M_D = 0$

$22C = 4000(11) + 2000(12)$

$C = 3090$ lb ↑

$\Sigma F_y = 0$

$D + 3090 = 6000$

$D = 2910$ lb ↑

FBD tractor

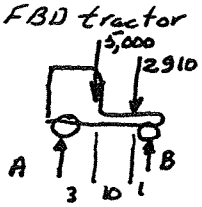

$\Sigma M_A = 0$

$15B = 5000(3) + 2910(13)$

$B = 3520$ lb ↑

$\Sigma F_y = 0$

$A + 3520 = 5000 + 2910$

$A = 4390$ lb

4-69

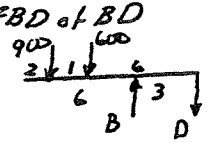

FBD of BD

$\Sigma M_D = 0$

$3B = 600(6) + 900(7)$

$B = 3300$ lb ↑

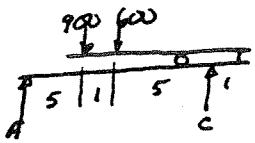

FBD frame

$\Sigma M_A = 0$

$11C = 900(5) + 600(6)$

$C = 736$ lb ↑

4-70

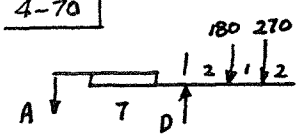

$\Sigma M_D = 0$

$7A = 180(2) + 270(3)$

$A = 167$ lb ↓

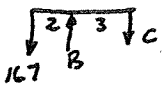

$\Sigma M_B = 0$

$3C = 167(2)$

$C = 111$ lb T

4-71

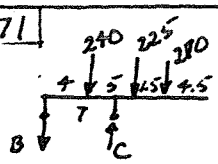

$\Sigma M_B = 0$

$7C = 240(4) + 225(9) + 270(10.5)$

$C = 831$ lb

$\Sigma F_y = 0$

$831 = 240 + 225 + 270 + B$

$B = 96$ lb ↓

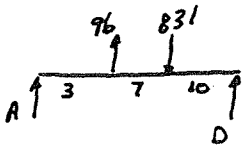

$\Sigma M_A = 0$

$20D + 96(3) = 831(10)$

$D = 401$ lb ↑

$\Sigma F_y = 0$

$A + 401 + 96 = 831$

$A = 334$ lb ↑

4-72 from 4-71

$A + D = 334 + 401 = 735$

$\therefore A = D = 367.5$ lb

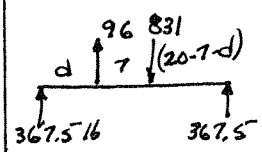

$\Sigma M_A = 0$

$96d + 367.5(20) = 831(d+7)$

$d = 2.09$ ft

4-73

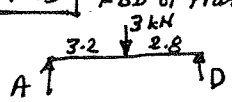

FBD of frame

$\Sigma M_A = 0$

$6D = 3(3.2)$

$D = 1.6$ kN ↑

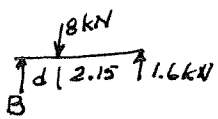

FBD of BD

$\Sigma M_B = 0$

$8d = 1.6(2.15 - d)$

$d = 0.538$ m

4-74

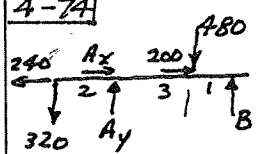

$\Sigma F_x = 0$

$A_x + 200 = 240$

$A_x = 40$ N →

$\Sigma M_A = 0$

$320(2) + B(4) = 480(3)$

$B = 200$ N ↑

$\Sigma F_y = 0$

$A_y + 200 = 480 + 320$

$A_y = 600$ N ↑

4-75

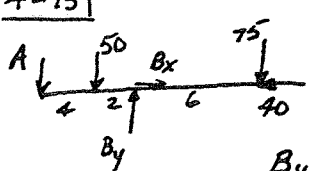

$\Sigma M_B = 0$

$6A + 50(2) = 75(6)$

$A = 58.3$ kN ↓

$\Sigma F_y = 0$

$B_y = 58.3 + 50 + 75$

$B_y = 183$ kN ↑

$\Sigma F_y = 0$

$B_x = 40$ kN →

4-76

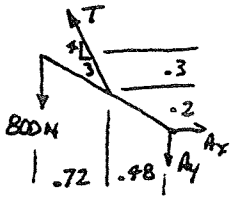

$\Sigma M_A = 0$

$800(1.2) + \frac{3}{5}T(.2) = \frac{4}{5}T(.48)$

$T = 3640\ N$

$\Sigma F_x = 0$

$A_x = \frac{3}{5}(3640)$

$= 2180\ N \rightarrow$

$\Sigma F_y = 0$

$A_y + 800 = \frac{4}{5}(3640)$

$A_y = 2110\ N \downarrow$

4-77

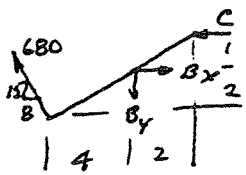

$\Sigma F_y = 0$

$B_y = \frac{15}{17}(680) = 600N \downarrow$

$\Sigma M_B = 0$

$C(1) = \frac{15}{17}(680)(4) + \frac{8}{17}(680)(2)$

$C = 3040\ N \leftarrow$

$\Sigma F_x = 0$

$B_x = 3040 + \frac{8}{17}(680)$

$B_x = 3360\ N \rightarrow$

4-78

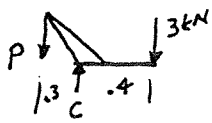

$\Sigma M_C = 0$

$P(.3) = 3(.4)$

$P = 4kN \downarrow$

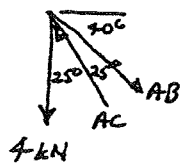

FBD of A

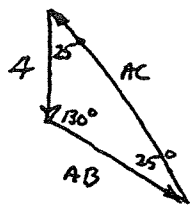

$\frac{AC}{\sin 130} = \frac{4}{\sin 25°}$

$AC = 7.25kN\ C$

$\frac{AB}{\sin 25°} = \frac{4}{\sin 25°}$

$AB = 4kN\ T$

4-79

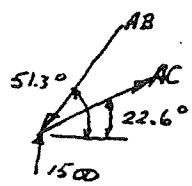

FBD of A

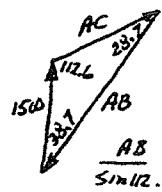

$\frac{AB}{\sin 112.6} = \frac{1500}{\sin 28.7}$

$AB = 2880\ lb\ C$

& $DE = 2880\ lb\ C$

$\frac{AC}{\sin 38.7} = \frac{1500}{\sin 28.7}$

$AC = 1950\ lb\ T$

$CE = 1950\ lb\ T$

4-80

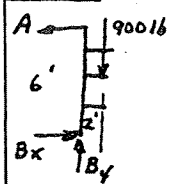

$\Sigma F_y = 0$

$B_y = 900lb \uparrow$

$\Sigma M_B = 0$

$A(6) = 900(2)$

$A = 300lb \leftarrow$

$\Sigma F_x = 0$

$B_x = 300\ lb \rightarrow$

4-81

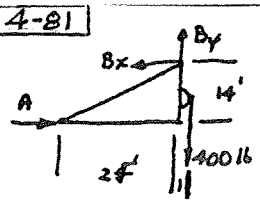

$\Sigma F_y = 0$

$B_y = 400\ lb \uparrow$

$\Sigma M_B = 0$

$A(14) = 400(1)$

$A = 28.6\ lb \rightarrow$

$\Sigma F_x = 0$

$B_x = 28.6\ lb \leftarrow$

4-82

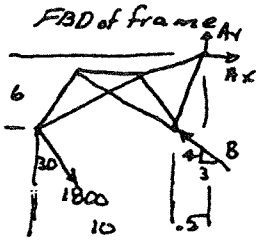

FBD of frame

$\Sigma M_A = 0$

$\frac{3}{5}B(6) + \frac{4}{5}B(.5) = 1800\sin 30(6)$

$+ 1800\cos 30(10.5)$

$B = 5440\ lb$ $\frac{4}{3}$

$\Sigma F_x = 0$

$900 + A_x = \frac{3}{5}(5440)$

$A_x = 2370\ lb \rightarrow$

$\Sigma F_y = 0$

$A_y + \frac{4}{5}(5440) = 1800\cos 30$

$A_y = -2790$

$A_y = 2790\ lb \downarrow$

4-83

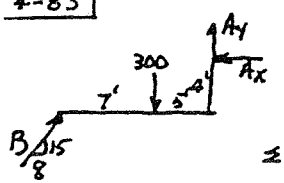

$\Sigma M_A = 0$

$\frac{15}{17}B(12) = 300(5) + \frac{8}{17}B(4)$

$B = 172\ lb$ $\frac{15}{8}$

$\Sigma F_x = 0$

$A_x = \frac{8}{17}(172) = 81.1\ lb \leftarrow$

$\Sigma F_y = 0$

$A_y + \frac{15}{17}(172) = 300$

$A_y = 148\ lb \uparrow$

4-84

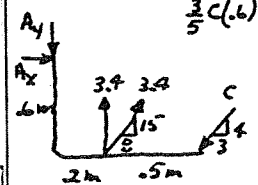

$\Sigma M_A = 0$

$\frac{3}{5}C(.6) + \frac{4}{5}C(.7) = 3.4(2) + \frac{15}{17}(3.4)(.2) + \frac{8}{17}(3.4)(.6)$

$C = 2.43\ kN$ $\frac{4}{3}$

$\Sigma F_x = 0$

$A_x + \frac{8}{17}(3.4) = \frac{3}{5}(2.43)$

$A_x = -.139 = .139kN \leftarrow$

$\Sigma F_y = 0$

$A_y + \frac{4}{5}(2.43) = 3.4 + \frac{15}{17}(3.4)$

$A_y = 4.45kN \downarrow$

4-85

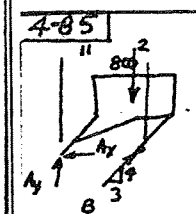

$\Sigma M_A = 0$

$\frac{4}{5}B(13) = 800(11)$

$B = 846\ lb$ $\frac{4}{3}$

$\Sigma M_B = 0$

$A_y(13) = 800(2)$

$A_y = 123\ lb \uparrow$

$\Sigma F_x = 0$

$A_x = \frac{3}{5} \times 846 = 508\ lb \leftarrow$

4-86

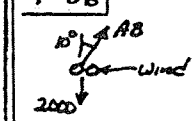

$\Sigma F_y = 0$

$AB\cos 10 = 2000$

$AB = 2030\ lb\ T$

$\Sigma F_x = 0$

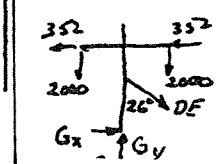

wind force $= 2030\sin 10$

$= 352\ lb \leftarrow$

$\Sigma M_G = 0$

$2(352)(13T) + 2000(22)$

$= 2000(22) + DE\sin 26(123)$

$DE = 1790\ lb\ T$

R4-1

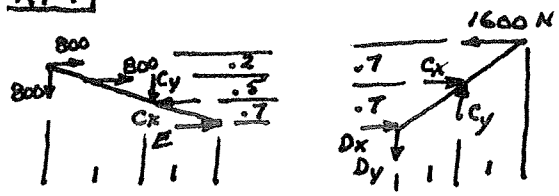

R4-2

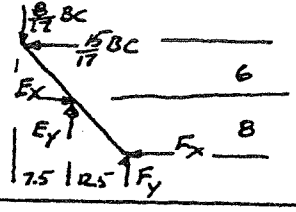

R4-3

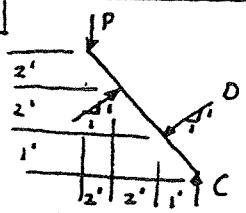

R4-4

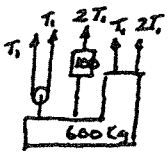

$\Sigma F_y = 0$

$7T_1 = 700$

$T_1 = 100\,kg = 981\,N$

$\therefore T_2 = 1960\,N$

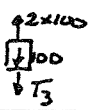

$\Sigma F_y = 0$

$T_3 + 100 = 200$

$T_3 = 100\,kg = 981\,N$

R4-5

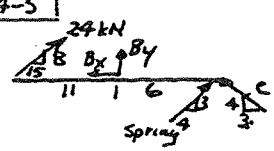

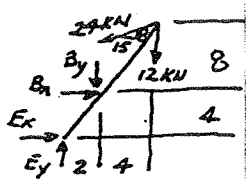

R4-6

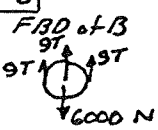

FBD of B

$\Sigma F_y = 0$

$27T = 6000$

$T = 222\,N$

R4-7

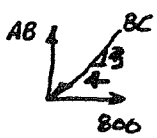

FBD of B

$\Sigma F_x = 0$

$\frac{4}{5} BC = 800$

$BC = 1000\,N \quad C$

$\Sigma F_y = 0$

$AB = \frac{3}{5}(1000) = 600\,N \quad T$

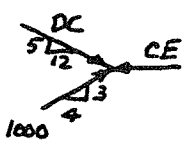

FBD of C

$\Sigma F_y = 0$

$\frac{5}{13} DC = \frac{3}{5}(1000)$

$DC = 1560\,N \quad C$

$\Sigma F_x = 0$

$CE = \frac{4}{5}(1000) + \frac{12}{13}(1560)$

$CE = 2240\,N \quad C$

R4-8

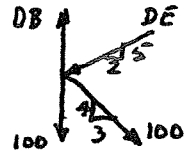

FBD of D

$\Sigma F_x = 0$

$\frac{12}{13} DE = \frac{3}{5}(100)$

$DE = 65\,lb \quad C$

$\Sigma F_y = 0$

$DB = 100 + \frac{4}{5}(100) + \frac{5}{13}(65)$

$DB = 205\,lb \quad T$

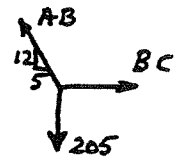

FBD of B

$\Sigma F_y = 0$

$\frac{12}{13} AB = 205$

$AB = 222\,lb \quad T$

$\Sigma F_x = 0$

$BC = \frac{5}{13}(222)$

$BC = 85.4\,lb \quad T$

R4-9

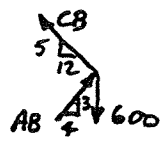

Position A

$\Sigma F_x = 0$

$\frac{4}{5} AB = \frac{12}{13} CB$

$AB = 1.154\,CB \cdots (1)$

$\Sigma F_y = 0$

$\frac{5}{13} CB + \frac{3}{5} AB = 600$

Subst. (1) $CB = 557\,lb \quad T$

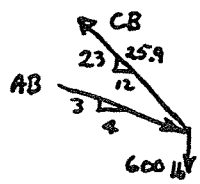

Position B

$\Sigma F_x = 0$

$\frac{4}{5} AB = \frac{12}{25.9} CB$

$AB = 0.578\,CB \cdots (1)$

$\Sigma F_y = 0$

$\frac{23}{25.9} CB = \frac{3}{5} AB + 600$

Subst. (1) $CB = 1110\,lb \quad T$

R4-10

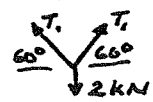

FBD of E

$\Sigma F_y = 0$

$2(T_1 \sin 60) = 2$

$T_1 = 1.155\,kN$

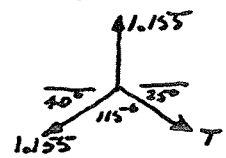

FBD of B

$\Sigma F_x = 0$

$1.155 \cos 40 = T \cos 25$

$T = 0.973\,kN$

R4-11

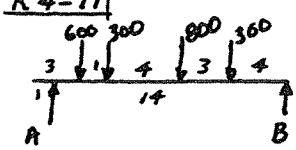

$\Sigma M_B = 0$

$300(4) + 800(7) + 300(11) + 600(12) = 14A$

$A = 1240\,lb \uparrow$

$\Sigma F_y = 0$

$1236 + B = 600 + 300 + 800 + 300$

$B = 764\,lb \uparrow$

R4-12

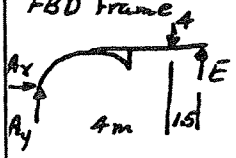

FBD Frame

$\Sigma M_A = 0$

$E(5.5) = 4(4)$

$E = 2.91$ kN

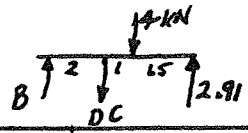

FBD of BE

$\Sigma M_B = 0$

$DC(2) + 4(3) = 2.91(4.5)$

$DC = 0.55$ kN T

R4-13

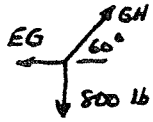

FBD of G

$\Sigma F_y = 0$

$GH \sin 60 = 800$

$GH = 924$ lb

$\Sigma F_x = 0$

$EG = 924 \cos 60 = 462$ lb T

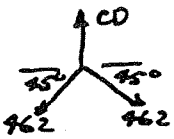

FBD of C

$\Sigma F_y = 0$

$CD = 2(462 \sin 45)$

$CD = 653$ lb T

$\therefore P = 653$ lb ↓

R4-14

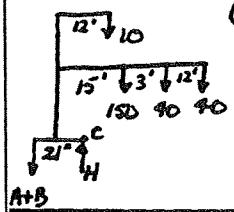

$\Sigma M_C = 0$

$(A+B)\left(\frac{21}{12}\right) = 10(11) + 150(14) + 40(17) + 40(29)$

$A+B = 2314$

$\therefore A = B = 1160$ lb T

5-1

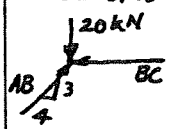

FBD of B

$\Sigma F_y = 0$

$\frac{3}{5} AB = 20$

$AB = 33.3$ kN C

$\Sigma F_x = 0$

$BC = \frac{4}{5}(33.3) = 26.6$ kN C

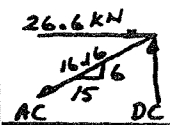

FBD of C

$\Sigma F_x = 0$

$\frac{15}{16.16} AC = 26.6$

$AC = 28.6$ kN T

5-2

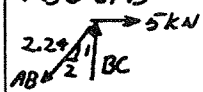

FBD of B

$\Sigma F_x = 0$

$\frac{2}{2.24} AB = 5$

$AB = 5.6$ kN T

$\Sigma F_y = 0$

$BC = \frac{1}{2.24}(5.6) = 2.5$ kN C

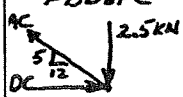

FBD of C

$\Sigma F_y = 0$

$\frac{5}{13} AC = 2.5$ AC = 6.5 kN T

$\Sigma F_x = 0$

$DC = \frac{12}{13}(6.5) = 6$ kN C

5-3

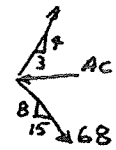

FBD of A

$\Sigma F_y = 0$

$\frac{8}{17}(68) = \frac{4}{5} AB$

$AB = 40$ kN T

$\Sigma F_x = 0$

$AC = \frac{15}{17}(68) + \frac{3}{5}(40)$

$AC = 84$ kN C

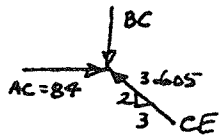

FBD of C

$\Sigma F_x = 0$

$\frac{3}{3.605} CE = 84$

$CE = 101$ kN C

$\Sigma F_y = 0$

$BC = \frac{2}{3.605}(101) = 56$ kN C

5-4

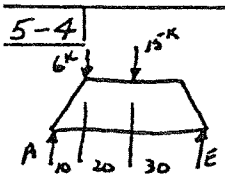

$\Sigma M_A = 0$

$60E = 6(10) + 15(30)$

$E = 8.5$ kips ↑

$\Sigma F_y = 0$

$A = 21 - 8.5 = 12.5$ kips ↑

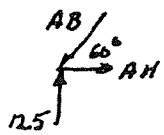

FBD of A

$\Sigma F_y = 0$

$AB \sin 60 = 12.5$

$AB = 14.4$ Kips C

$\Sigma F_x = 0$

$AH = 14.4 \cos 60$

$AH = 7.21$ Kips T

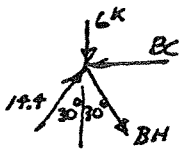

FBD of B

$\Sigma F_y = 0$

$BH \cos 30 + 6 = 14.4 \cos 30$

$BH = 7.51$ Kips T

$\Sigma F_x = 0$

$BC = 14.4 \sin 30 + 7.51 \sin 30$

$BC = 11^K$ C

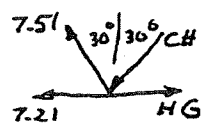

FBD of H

$\Sigma F_y = 0$

$CH = 7.51$ Kips C

5-5

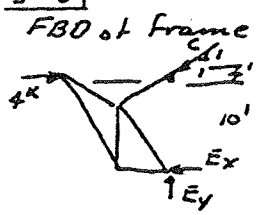

FBD of Frame

$\Sigma M_C = 0$

$14 E_x = 4(4)$

$E_x = 1.14$ Kips

$\Sigma F_x = 0$

$C_x = 4 - 1.14$

$C_x = 2.86$ Kips

$\Sigma F_y = 0$

$E_y = 2.86$ Kips

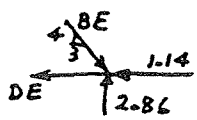

FBD of E

$\Sigma F_y = 0$

$\frac{4}{5} BE = 2.86$

$BE = 3.57$ Kips

$\Sigma F_x = 0$

$DE = \frac{3}{5}(3.57) - 1.14$

$DE = 1$ Kip

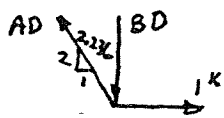

FBD of D

$\Sigma F_x = 0$

$\frac{1}{2.236} AD = 1$

$AD = 2.24$ Kips T

$\Sigma F_y = 0$

$BD = 2$ Kips C

5-6

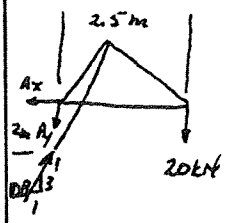

FBD frame

$\Sigma M_A = 0$

$\frac{1}{3.16} DB(2) = 20(2.5)$

$DB = 79$ kN C

$\Sigma F_y = 0$

$A_y + 20 = \frac{3}{3.16}(79)$

$A_y = 55$ kN ↓

$\Sigma F_x = 0$

$A_x = \frac{1}{3.16}(79) = 25$ kN ←

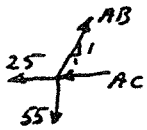

FBD of A

$\Sigma F_y = 0$

$0.707 AB = 55$

$AB = 77.8$ kN T

$\Sigma F_x = 0$

$AC + 25 = .707(77.8)$

$AC = 30$ kN C

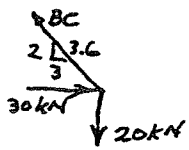

FBD of C

$\Sigma F_x = 0$

$\frac{3}{3.6} BC = 30$

$BC = 36$ kN T

5-7

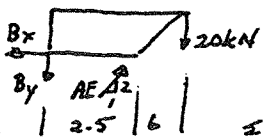

FBD of frame

$\Sigma M_B = 0$

$\frac{2}{2.236} AE(2.5) = 20(8.5)$

$AE = 76$ kN C

$\Sigma F_x = 0$

$B_x = \frac{1}{2.236}(76) = 34$ kN ←

$\Sigma F_y = 0$

$B_y + 20 = \frac{2}{2.236}(76)$

$B_y = 48$ kN ↓

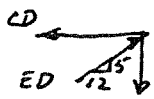

FBD of D

$\Sigma F_y = 0$

$\frac{5}{13} ED = 20$ $\quad ED = 52$ kN C

$\Sigma F_x = 0$

$CD = \frac{12}{13}(52) = 48$ kN T

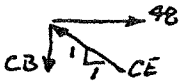

FBD of C

$\Sigma F_x = 0$

$.707 CE = 48$ $\quad CE = 67.8$ kN C

$\Sigma F_y = 0$

$CB = .707(67.8) = 48$ kN T

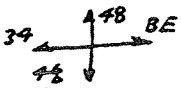

FBD of B

$\Sigma F_x = 0$

$BE = 34$ kN T

5-8

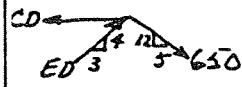

FBD of D

$\Sigma F_y = 0$

$\frac{12}{13}(650) = \frac{4}{5} ED$

$ED = 750$ lb C

$\Sigma F_x = 0$

$CD = \frac{3}{5}(750) + \frac{5}{13}(650)$

$CD = 700$ lb T

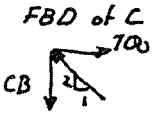

FBD of C

$\Sigma F_x = 0$

$\frac{1}{2.236} CE = 700$ $\quad CE = 1570$ lb C

$\Sigma F_y = 0$

$CB = \frac{2}{2.236}(1570) = 1400$ lb T

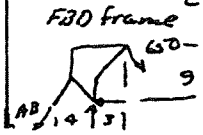

FBD frame

$\Sigma M_G = 0$

$\frac{5}{5.385} AB(4) = 200(9) + 600(3)$

$AB = 1090$ lb T

5-8 cont.

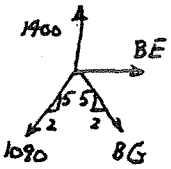

FBD of B

$\Sigma F_y = 0$

$\frac{5}{5.385} BG + \frac{5}{5.385}(1090) = 1400$

$BG = 418$ lb T

$\Sigma F_x = 0$

$BE + \frac{2}{5.385}(418) = \frac{2}{5.385}(1090)$

$BE = 250$ lb T

5-9

Joint C	BC = 3.33 Kips T	DC = 2.66 Kips C
Joint B	AB = 2.66 Kips T	BD = 2 Kips C
Joint D	AD = 11.4 Kips T	ED = 13.3 Kips C
Joint E	AE = 3.33 Kips T	FE = 16 Kips C
Joint F	AF = 0	

5-10

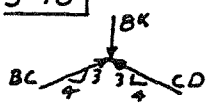

$\Sigma F_y = 0$

$\frac{3}{5}(BC) + \frac{3}{5} CD = 8$ but $BC = CD$

$CD = BC = 6.67$ kN C

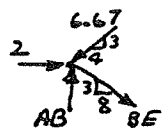

$\Sigma F_x = 0$

$\frac{8}{8.54} BE + 2 = \frac{4}{5}(6.67)$

$BE = 3.55$ kN T

$\Sigma F_y = 0$

$AB = \frac{3}{5}(6.67) + \frac{3}{8.54}(3.55)$

$AB = 5.25$ kN C

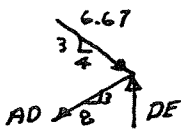

$\Sigma F_x = 0$

$\frac{8}{8.54} AD = \frac{4}{5}(6.67)$ $\quad AD = 5.69$ kN T

$\Sigma F_y = 0$

$DE = \frac{3}{5}(6.67) + \frac{3}{8.54}(5.69) = 6$ kN C

5-11

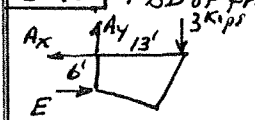

FBD of frame

$\Sigma F_y = 0$

$A_y = 3$ Kips

$\Sigma M_E = 0$

$6 A_x = 3(13)$

$A_x = 6.5$ Kips

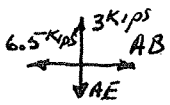

FBD of A

$\Sigma F_y = 0$

$AB = 6.5$ Kips T

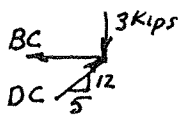

FBD of C

$\Sigma F_y = 0$

$\frac{12}{13} DC = 3$

$DC = 3.25$ Kips C

$\Sigma F_x = 0$

$BC = \frac{5}{13}(3.25)$

$BC = 1.25$ Kips T

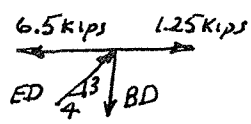

FBD of B

$\Sigma F_x = 0$

$\frac{4}{5} EB + 1.25 = 6.5$

$EB = 6.56$ Kips C

$\Sigma F_y = 0$

$BD = \frac{3}{5}(6.56)$

$BD = 3.94$ Kips T

5-12

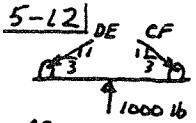

$\Sigma F_y = 0$

$DE = CF = 1570$ lb C

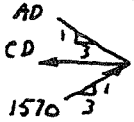

$\Sigma F_y = 0$

$AD = 1570$ lb C

$\Sigma F_x = 0$

$CD = (2)\frac{3}{3.14}(1570) = 3000$ lb T

5-13

Joint B $AB = 0$ $BD = 4$ kps C

Joint A $AD = 3.75$ Kips C $AC = 2.25$ Kips T

Joint D $CD = 3$ Kips T $DG = 6.25$ Kips C

Joint C $CG = 3.75$ Kips C $CE = 4.5$ Kips T

5-14

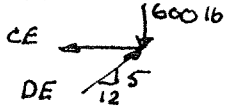

FBD of E

$\Sigma F_y = 0$

$\frac{5}{13} DE = 600$

$DE = 1560$ lb C

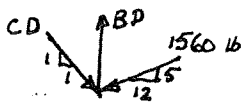

FBD of D

$\Sigma F_x = 0$

$0.707\, CD = \frac{12}{13}(1560)$

$CD = 2037$

$\Sigma F_y = 0$

$BD = .707(2037) + \frac{5}{13}(1560)$

$BD = 2040$ lb T

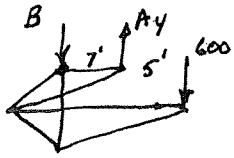

FBD of frame

$\Sigma M_B = 0$

$7 A_y = 600(12)$

$A_y = 1029$ lb

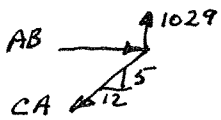

FBD of A

$\Sigma F_y = 0$

$\frac{5}{13} CA = 1029$

$CA = 2670$ lb T

5-15

Joint C $CE = 0$

Joint D $AD = 450$ lb T

Joint A $AB = 649$ lb T $AC = 810$ lb C

5-16

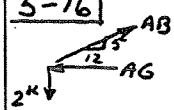

$\Sigma F_y = 0$

$\frac{5}{13} AB = 2$ $AB = 5.2$ Kips T

$\Sigma F_x = 0$

$AG = \frac{12}{13}(5.2) = 4.8$ Kips C

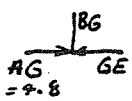

$\Sigma F_y = 0$ $BG = 0$

$\Sigma F_x = 0$ $GE = 4.8$ Kips

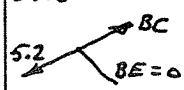

$BC = 5.2$ Kips T

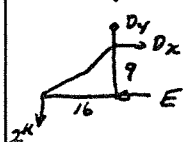

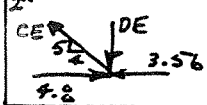

$\Sigma M_D = 0$

$9E = 2(16)$

$E = 3.56$ Kips

$\Sigma F_x = 0$

$\frac{4}{6.4} CE + 3.56 = 4.8$

$CE = 1.99$ Kips T

5-17

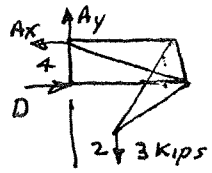

FBD of frame

$\Sigma F_y = 0$

$A_y = 3$ Kips

$\Sigma M_D = 0$

$4 A_x = 3(2)$

$A_x = 1.5$ Kips

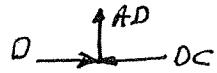

FBD of D

$\Sigma F_y = 0$

$AD = 0$

FBD of A

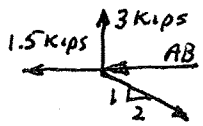

$\Sigma F_y = 0$

$\frac{1}{2.236} AC = 3$ Kips

$AC = 6.71$ Kips T

5-18

Joint E $BE = 50$ kN T $ED = 56$ kN C

Joints D & B $BD = 0$ $BC = 0$ $AB = 50$ kN T

$DC = 56$ kN C

Joint C $AC = 0$

5-19

Joint D $CD = 46.6$ kN T $ED = 45$ kN C

Joint C $CE = BE = BG = AG = 0$

$AB = BC = 46.6$ kN T

$HG = GE = 45$ kN C

Joint H $AH = 0$

5-20 FBD of B $BE = 0$

FBD of E $CE = 0$

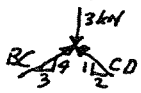

FBD of C

$\Sigma F_x = 0$

$\frac{2}{2.236} CD = \frac{3}{5} BC$

$CD = 0.671\, BC$ ..... ①

$\Sigma F_y = 0$

$\frac{4}{5} BC + \frac{1}{2.236} CD = 3$ subst. ①

$BC = 2.73$ kN C $CD = 1.83$ kN C

FBD of B $AB = 2.73$ kN C

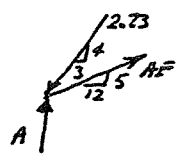

FBD of A

$\Sigma F_x = 0$

$\frac{12}{13} AE = \frac{3}{5}(2.73)$

$AE = 1.77$ kN T

FBD of E $ED = 1.77$ kN T

5-21

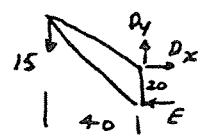

All internal members including CG have zero load

$\Sigma M_E = 0$

$20 D_x = 15(40)$

$D_x = 30$ Kips →

$\Sigma F_y = 0$ $D_y = 15$ Kips ↑

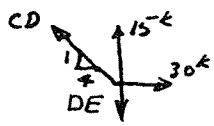

FBD of D

$\Sigma F_x = 0$

$\frac{4}{4.12} CD = 30$

$CD = 30.9$ kips T

$\therefore BC = 30.9$ Kips T

5-22

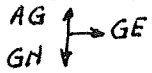

FBD of G

$\Sigma F_x = 0$

$GE = 0$

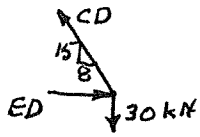

FBD of D

$\Sigma F_y = 0$

$\frac{15}{17} CD = 30$

$CD = 34 \text{ kN } T$

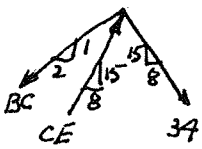

FBD of C

$\Sigma F_y = 0$

$\frac{15}{17}(34) + \frac{1}{2.235} BC = \frac{15}{17} CE$

$BC = 1.9676 CE - 66.9 \cdots (1)$

$\Sigma F_x = 0$

$\frac{2}{2.235} BC = \frac{8}{17} CE + \frac{8}{17}(34)$

$BC = 0.5427 CE + 17.84 \quad (2)$

Equating (1) & (2)

$CE = 58.7 \text{ kN } C$

5-23

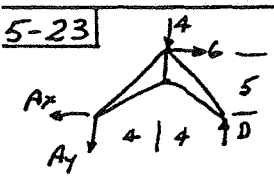

$\Sigma M_A = 0$

$D(8) = 4(4) + 6(5)$

$D = 5.75 \text{ kN } \uparrow$

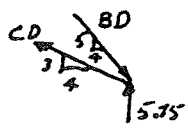

FBD of D

$\Sigma F_x = 0$

$\frac{4}{5} CD = \frac{4}{6.4} BD$

$CD = 0.781 BD \cdots (1)$

$\Sigma F_y = 0$

$\frac{5}{6.4} BD = \frac{3}{5} CD + 5.75$

Subst. (1) $BD = 18.5 \text{ kN } C$

$CD = 14.4 \text{ kN } T$

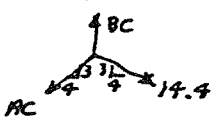

FBD of C

$\Sigma F_x = 0$

$AC = CD = 14.4 \text{ kN } T$

$\Sigma F_y = 0$

$BC = 2\left(\frac{3}{5}(14.4)\right) = 17.3 \text{ kN } T$

5-24

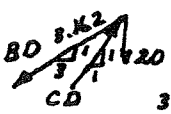

FBD of D

$\Sigma F_x = 0$

$\frac{3}{3.162} BD = .707 CD$

$BD = .745 CD \cdots (1)$

$\Sigma F_y = 0$

$\frac{1}{3.162} BD + 20 = .707 CD$

Subst. (1)

$CD = 42.4 \text{ kN } C$

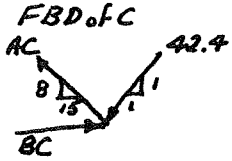

FBD of C

$\Sigma F_y = 0$

$\frac{8}{17} AC = .707 \times 42.4$

$AC = 63.8 \text{ kN } T$

5-25

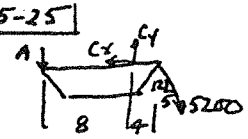

$\Sigma M_C = 0$

$8A = \frac{12}{13}(5200)(4)$

$A = 2400 \text{ N } \downarrow$

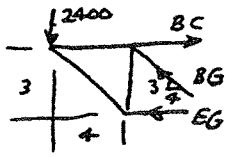

$\Sigma M_G = 0$

$EG(3) = 2400(4)$

$EG = 3200 \text{ N } C$

$\Sigma F_y = 0$

$\frac{3}{5} BG = 2400$

$BG = 4000 \text{ N } C$

$\Sigma F_x = 0$

$BC = \frac{4}{5}(4000) + 3200 = 6400 \text{ N } T$

5-26

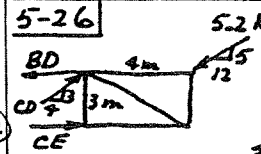

$\Sigma F_y = 0$

$\frac{3}{5} CD = 2$ $\quad CD = 3.33 \text{ kN } C$

$\Sigma M_D = 0$

$3CE = 24$ $\quad CE = 2.67 \text{ kN } C$

$\Sigma F_x = 0$

$BD + 8 = 2.67 + \frac{4}{5}(3.33)$

$BD = 0.537 \text{ kN } T$

5-27

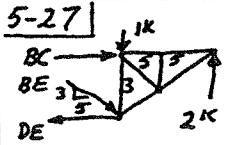

$\Sigma M_E = 0$

$BC(3) = 2(10)$

$BC = 6.67 \text{ kips } C$

$\Sigma F_y = 0$

$\frac{3}{5.83} BE + 1 = 2$

$BE = 1.94 \text{ kips } C$

$\Sigma F_x = 0$

$DE = \frac{5}{5.83}(1.94) + 6.67$

$DE = 8.33 \text{ kips } T$

FBD at D $\quad \therefore BD = 0$

5-28

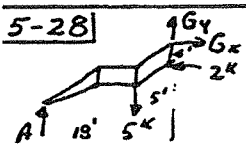

$M_G = 0$

$2(4) + 23A = 5(5)$

$A = 0.739 \text{ Kips}$

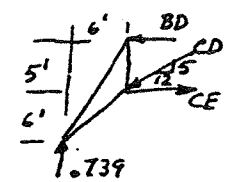

$\Sigma F_y = 0$

$\frac{5}{13} CD = 0.739$ $\quad CD = 1.92 \text{ Kips } C$

$\Sigma M_C = 0$

$0.739(6) = 5BD$ $\quad BD = 0.887 \text{ Kips } C$

$\Sigma F_x = 0$

$CE = 0.887 + \frac{12}{13}(1.92) = 2.66 \text{ Kips } T$

5-29

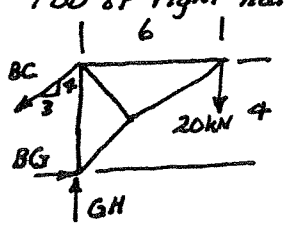

FBD of right half

$\Sigma M_G = 0$

$\frac{3}{5} BC \times 4 = 20 \times 6$

$BC = 50 \text{ kN } T$

$\Sigma F_x = 0$

$BG = \frac{3}{5} \times 50$

$BG = 30 \text{ kN } C$

5-30

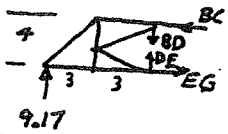

FBD frame – $\Sigma M_H = 0$ $A = 9.17\,kN\uparrow$

$\Sigma M_B = 0$

$9.17(6) = EG(4)$

$EG = 13.7\ kN\ T$

5-31

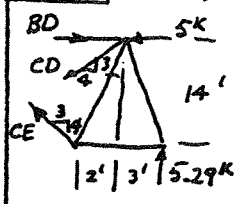

FBD frame $\Sigma M_A = 0$ $G = 5.29\,Kips$

$\Sigma M_D = 0$

$\frac{3}{5}CE(14) + \frac{4}{5}CE(2) = 5.29(3)$

$CE = 1.59\ Kips\ T$

$\Sigma F_y = 0$

$\frac{3}{5}CD = \frac{4}{5}(1.59) + 5.29$

$CD = 10.9\ Kips\ T$

5-32

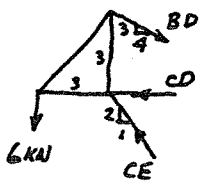

$\Sigma M_C = 0$

$\frac{4}{5}BD(3) = 6\ (3)$

$BD = 7.5\ kN\ T$

$\Sigma F_y = 0$

$\frac{2}{2.24}CE = 6 + \frac{3}{5}(7.5)$

$CE = 11.8\ kN\ C$

$\Sigma F_x = 0$

$\frac{4}{5}(7.5) = CD + \frac{1}{2.24}(11.76)$

$CD = 0.75\ kN\ C$

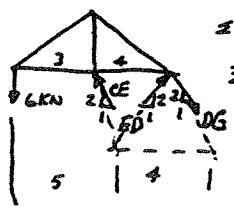

$\Sigma M_E = 0$

$\frac{2}{2.24}DG(4) = 6\ (5)$

$DG = 8.4\ kN\ T$

$\Sigma F_x = 0$

$\frac{1}{2.24}(8.4) + \frac{1}{2.24}ED = \frac{1}{2.24}(11.76)$

$ED = 3.36\ kN\ C$

5-33

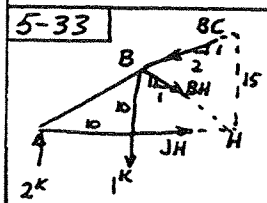

$\Sigma M_B = 0$

$10\,JH = 2(10)$

$JH = 2\ Kips\ T$

$\Sigma M_H = 0$

$\frac{2}{2.24}BC(15) + 1(10) = 2(20)$

$BC = 2.24\ Kips\ C$

$\Sigma F_x = 0$

$JH + .707\,BH = \frac{2}{2.24}(2.24)$

$BH = 0$

5-34

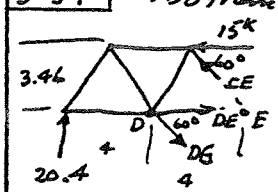

FBD frame $\Sigma M_H = 0$ $A = 20.4\,kN\uparrow$

$\Sigma M_D = 0$

$15(3.46) + CE\sin 60(4) = 20.4(4)$

$CE = 8.57\ kN\ C$

$\Sigma M_E = 0$

$15(3.46) + DG\sin 60(4) = 20.4(8)$

$DG = 32.1\ kN\ T$

$\Sigma F_x = 0$

$DE + 32.1\cos 60 = 8.57\cos 60 + 15$

$DE = 3.22\ kN\ T$

5-35

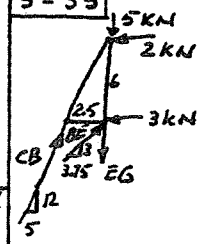

$\Sigma M_E = 0$

$\frac{12}{13}CB(2.5) = 2(6)$

$CB = 5.2\ kN\ C$

$\Sigma F_x = 0$

$\frac{5}{13}(5.2) + \frac{3.75}{4.8}(BE) = 2 + 3$

$BE = 3.84\ kN\ C$

FBD of G $BG = 0$

5-36

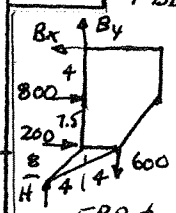

FBD of frame

$\Sigma F_x = 0$ $B_x = 1000\ lb$

$\Sigma M_H = 0$

$1000(19.5) + 4B_y = 600(8) + 800(15.5) + 200(8)$

$B_y = -175\ lb\uparrow = +175\ lb\downarrow$

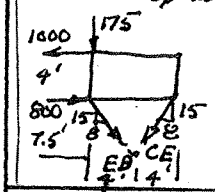

FBD top half $\Sigma M_D = 0$

$\frac{15}{17}CE(8) = 1000(4)$ $CE = 567\ lb\ T$

$\Sigma F_x = 0$

$\frac{8}{17}ED + 800 = 1000 + \frac{8}{17}(567)$

$ED = 992\ lb\ T$

$\Sigma F_y = 0$

$DG = 175 + \frac{15}{17}(992) + \frac{15}{17}(567)$

$DG = 1550\ lb\ C$

5-37 $\Sigma M_A = 0$

FBD of frame $H = 7.875\,kN\uparrow$

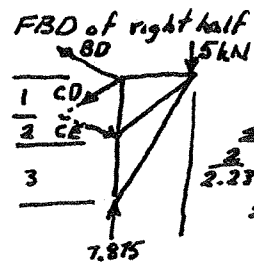

FBD of right half $\Sigma M_C = 0$

$\frac{4}{5}BD \times 4 + 7.875 \times 4 = 5 \times 7$

$BD = 1.09\ kN\ T$

$\Sigma M_D = 0$

$\frac{2}{2.236}CE \times 3 = 5 \times 3$ $CE = 5.59\ kN\ C$

$\Sigma F_x = 0$

$CD = 4.25\ kN\ T$

5-38

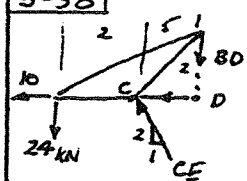

$\Sigma M_C = 0$

$5BD = 24(2)$ $BD = 9.6\,kN\ T$

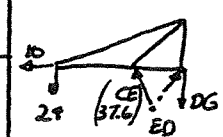

$\Sigma M_D = 0$

$\frac{2}{2.24}CE(5) = 24(7)$

$CE = 37.6\ kN\ C$

$\Sigma F_x = 0$

$\frac{3}{5}ED = \frac{1}{2.24}(37.6) + 10$

$ED = 44.7\ kN\ C$

5-39

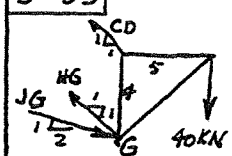

$\Sigma M_G = 0$

$.707\,CD(4) = 40(5)$

$CD = 70.7\ kN\ T$

$\Sigma F_x = 0$

$\frac{2}{2.24}JG = .707HG + .707(70.7)$

$JG = .792HG + 56 \cdots (1)$

$\Sigma F_y = 0$

$\frac{1}{2.24}JG + 40 = .707HG + .707(70.7)$

Subst. (1)

$HG = 40.6\ kN\ T$

$JG = 88.2\ kN\ C$

5-40

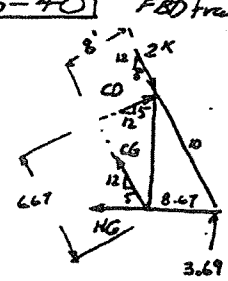

FBD frame $\Sigma M_A = 0$ $E = 3.69$ Kips ↑

$\Sigma M_G = 0$

$CD(6.67) + 2(8) = 3.69(8.67)$

$CD = 2.4$ Kips C

$\Sigma F_y = 0$

$3.69 + \frac{12}{13}CG + \frac{5}{13}(2.4) = \frac{12}{13}(2)$

$CG = -3 = 3$ Kips C

5-41

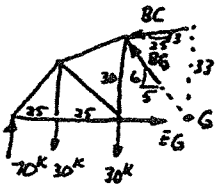

FBD frame $\Sigma M_D = 0$ $A = 70$ Kips ↑

$\Sigma M_G = 0$

$\frac{25}{25.18}BC(33) + 30(25) + 30(50)$

$= 70(75)$

$BC = 91.6$ Kips C

$\Sigma F_y = 0$

$70 + \frac{6}{7.81}BG + \frac{3}{25.18}(91.6) + 30 + 30$

$BG = 1.19$ Kips C

5-42

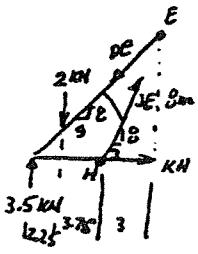

FBD frame $\Sigma M_p = 0$ $A = 3.5$ kN ↑

$\Sigma M_E = 0$

$8KH + 2(6.75) = 3.5(9)$

$KH = 2.25$ kN T

$\Sigma M_H = 0$

$\frac{9}{12.04}DE(8) + 2(3.75) = 3.5(6) + \frac{8}{12.04}DE(3)$

$DE = 3.39$ kN C

$\Sigma F_x = 0$

$\frac{9}{12.04}(3.39) = \frac{3}{8.54}JE + 2.25$

$JE = 0.81$ kN T

$\Sigma M = MN = 0$

5-43

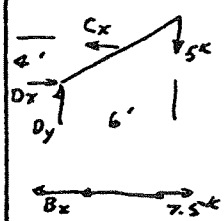

$\Sigma M_D = 0$

$C_x(4) = 5(6)$

$C_x = 7.5$ Kips

$\Sigma F_y = 0$

$D_y = 5$ Kips ↑ on DC

$\Sigma F_x = 0$

$D_x = 7.5$ Kips → on DC

$B_x = 7.5$ Kips ← on BC

5-44

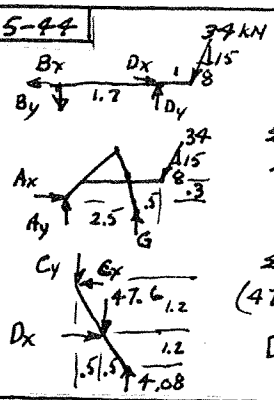

$\Sigma M_B = 0$

$D_y(1.7) = \frac{15}{17}(34)(2.7)$

$D_y = 47.6$ kN

$\Sigma M_A = 0$

$2.5G + \frac{8}{17}(34)(.3) = \frac{15}{17}(34)(.5)$

$G = 4.08$ kN

$\Sigma M_C = 0$

$(47.6)(.5) = (4.08)(1) + 1.2D_x$

$D_x = 16.5$ kN

5-45

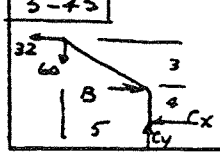

$\Sigma M_C = 0$

$4B = 60(5) + 32(7)$

$B = 131$ lb

$\Sigma F_y = 0$ $C_y = 60$ lb ↑

$\Sigma F_x = 0$

$C_x + 32 = 131$ $C_x = 99$ lb ←

5-46

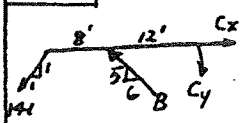

$\Sigma M_C = 0$

$B_y(12) = 100(20)$

$B_y = 167$ lb ↑

$B_x = \frac{6}{5}(167) = 200$ lb ←

$\Sigma F_x = 0$

$C_x = 200 + 100 = 300$ lb →

$\Sigma F_y = 0$

$C_y = 167 - 100 = 67$ lb ↓

5-47

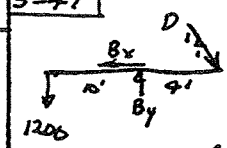

$\Sigma M_B = 0$

$4D_y = 1200(10)$

$D_y = 3000$ lb

$\therefore D_x = 3000$ lb

$C_x = C_y = 3000$ lb

$\Sigma F_x = 0$ $B_x = 3000$ lb

$\Sigma F_y = 0$ $B_y = 4200$ lb

5-48

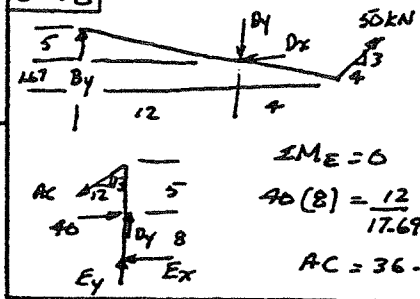

$\Sigma F_x = 0$

$D_x = 40$ kN

$\Sigma M_E = 0$

$40(8) = \frac{12}{17.69}AC(13)$

$AC = 36.3$ kN T

5-49

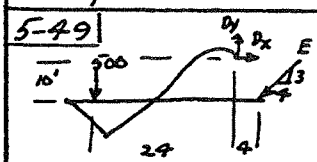

$\Sigma M_D = 0$

$\frac{4}{5}E(10) + \frac{3}{5}E(4) = 500(24)$

$E = 1154$ lb

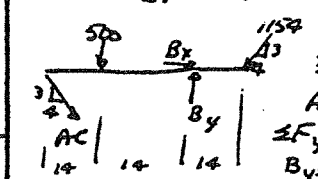

$\Sigma M_B = 0$

$\frac{3}{5}AC(28) + 500(14) = \frac{3}{5}(1154)(14)$

$AC = 160$ lb T

$\Sigma F_y = 0$

$B_y = \frac{3}{5}(1154) + 500 + \frac{3}{5}(160)$

$B_y = 1290$ lb

$\Sigma F_x = 0$

$B_x + \frac{4}{5}(160) = \frac{4}{5}(1154)$

$B_x = 795$ lb

5-50

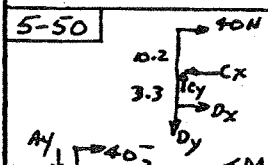

$\Sigma M_C = 0$

$3.3D_x = 10.2(40)$

$D_x = 124$ N

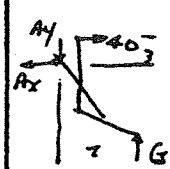

$\Sigma M_A = 0$

$2G = 40(3)$

$G = 17.1$ N

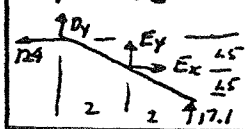

$\Sigma M_E = 0$

$124(1.5) + 17.1(2) = D_y(2)$

$D_y = 110$ N

5-51

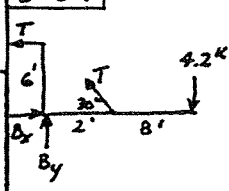

$\Sigma M_B = 0$

$6T + T\sin 30(2) = 4.2(10)$

$T = 6$ Kips

$\Sigma F_y = 0$

$B_y + 6\sin 30 = 4.2$

$B_y = 1.2$ Kips ↑

$\Sigma F_x = 0$

$B_x = 6 + 6\cos 30 = 11.2$ Kips

$\therefore B = 11.3$ Kips $\angle 6.1°$

5-52

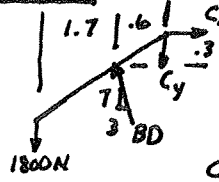

$\Sigma M_C = 0$

$\frac{7}{7.616} BD \times .6 + \frac{3}{7.616} BD \times .3 = 1800 \times 2.3$

$BD = 6180\,N\ C$

$\Sigma F_y = 0$

$C_y + 1800 = \frac{7}{7.616} \times 6180$

$C_y = 3880\,N$

$\Sigma F_x = 0$

$C_x = 2440\,N$

5-53

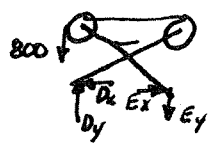

$\Sigma M_D = 0$

$2E_y = 800 \times .2$

$E_y = 80\,N$

$\Sigma F_y = 0 \quad C_y = 880\,N$

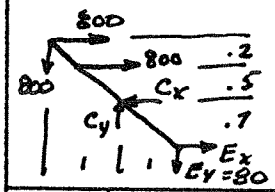

$\Sigma M_E = 0$

$C_x \cdot .7 + 800 \times 2 = 880 \times 1 + 800 \times 1.2 + 800 \times 1.4$

$C_x = 1940\,N$

5-54

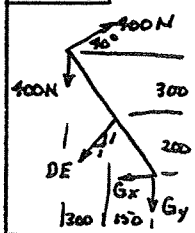

$\Sigma M_G = 0$

$400(450) + .707\,DE(200) + .707\,DE(150) = 400\sin 40(450) + 400\cos 40(500)$

$DE = 359\,N\ T$

5-55

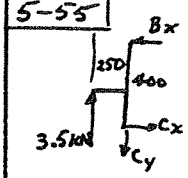

$\Sigma F_y = 0 \quad C_y = 3.5\,kN$

$\Sigma M_C = 0$

$400\,B_x = 3.5(250)$

$B_x = 2.19\,kN \therefore A_x = 2.19\,kN$

$\Sigma F_x = 0 \quad C_x = 2.19\,kN$

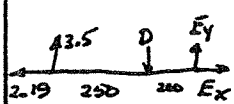

$\Sigma F_x = 0 \quad E_x = 2.19\,kN$

$\Sigma M_D = 0$

$200\,E_y = 250(3.5)$

$E_y = 4.37\,kN$

$\Sigma F_y = 0 \quad D = 4.37 + 3.5 = 7.87\,kN$

5-56

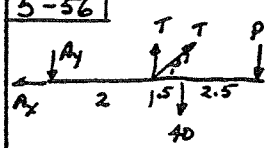

$\Sigma M_A = 0$

$2T + 2(.707T) = 5P + 40(2.5)$ eqn ①

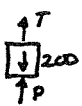

$\Sigma F_y = 0 \quad P = 200 - T$

Subst. into ①

$T = 131\,lb$

5-57

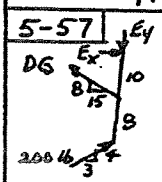

$\Sigma M_E = 0$

$\frac{15}{17} DG(10) = \frac{3}{5}(200)(18)$

$DG = 245\,lb$

$\Sigma F_y = 0$

$\frac{4}{5}(200) + \frac{8}{17}(245) = E_y$

$E_y = 275\,lb$

$\Sigma F_x = 0$

$E_x + \frac{3}{5}(200) = \frac{15}{17}(245)$

$E_x = 96.2\,lb$

5-57 cont.

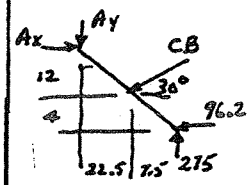

$\Sigma M_A = 0$

$CB\sin 30(22.5) + CB\cos 30(12) + 96.2(16) = 275(30)$

$CB = 310\,lb\ C$

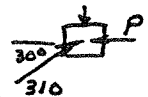

$\Sigma F_x = 0$

$P = 310\cos 30 = 268\,lb \leftarrow$

5-58

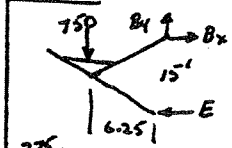

FBD of AC $\quad A_y = C_y = 375\,lb$

$\Sigma M_B = 0$

$15E = 750(6.25)$

$E = 312.5\,lb$

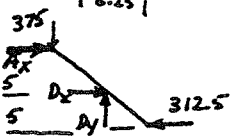

$\Sigma F_y = 0 \quad D_y = 375\,lb$

$\Sigma M_A = 0$

$5D_x + 5(375) = 312.5(10)$

$D_x = 250\,lb$

$\Sigma F_x = 0$

$A_x + 250 = 312.5$

$A_x = 62.5\,lb$

5-59

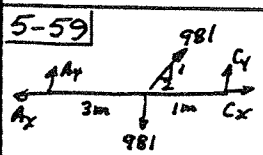

$\Sigma M_A = 0$

$4C_y + \frac{1}{2.24}(981)(3) = 981(3)$

$C_y = 407\,N$

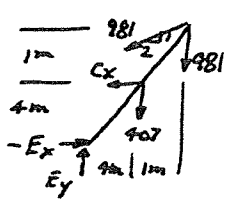

$\Sigma M_E = 0$

$4C_x + \frac{2}{2.24}(981)(5) = \frac{1}{2.24}(981)(5) + 407(4) + 981(5)$

$C_x = 1090\,N$

5-60

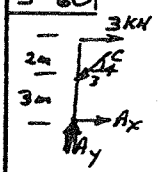

$\Sigma M_A = 0$

$\frac{3}{5}C(3) = 3(5) \quad C = 8.33\,kN$

$\Sigma F_y = 0$

$A_y = \frac{4}{5}(8.33) = \underline{6.67\,kN} \uparrow$

$\Sigma F_x = 0$

$A_x + 3 = \frac{3}{5}(8.33) \quad \underline{A_x = 2\,kN} \rightarrow$

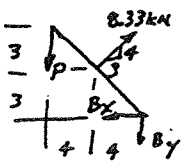

$\Sigma M_B = 0$

$BP = 8.33(5) \quad \underline{P = 5.21\,kN} \downarrow$

$\Sigma F_y = 0$

$B_y + 5.21 = \frac{4}{5}(8.33), \quad \underline{B_y = 1.46\,kN} \downarrow$

$\Sigma F_x = 0$

$\therefore B_x = \frac{3}{5}(8.33) = \underline{5\,kN} \leftarrow$

5-61

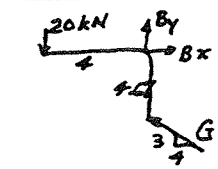

$\Sigma M_B = 0$

$\frac{4}{5}G(4.67) = 20(4)$

$G = 21.41\,kN$

$\Sigma F_x = 0$

$B_x = \frac{4}{5}(21.41) = 17.1\,kN$

$\Sigma F_y = 0$

$B_y + \frac{3}{5}(21.41) = 20$

$B_y = 7.15\,kN$

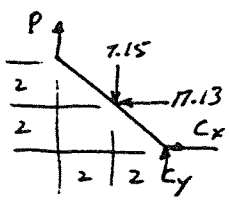

$\Sigma M_C = 0$

$4P = 17.13(2) + 7.15(2)$

$P = 12.1\,kN \uparrow$

5-62

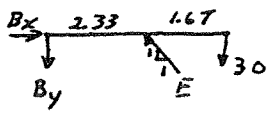

$\Sigma M_B = 0$

$2.33(.707E) = 30(4)$

$E = 72.84$ kN

$\Sigma F_y = 0$

$.707(72.84) = 30 + B_y$

$B_y = 21.5$ kN

$\Sigma F_x = 0$

$B_x = .707(72.84) = 51.5$ kN

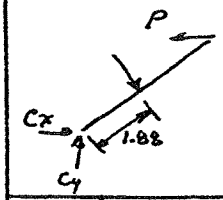

$\Sigma M_C = 0$

$3P = 72.84(1.88)$

$P = 45.6$ kN

5-63

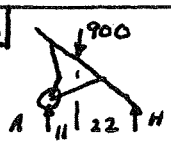

$\Sigma M_A = 0$

$33H = 900 \times 11$

$H = 300$ lb

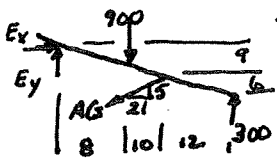

$\Sigma M_E = 0$

$900 \times 8 + \frac{21}{21.59} AG \times 9 + \frac{5}{21.59} AG \times 18 = 300 \times 30$

$AG = 139$ lb

$\Sigma F_x = 0 \quad E_x = 135$ lb

$\Sigma F_y = 0 \quad E_y = 632$ lb

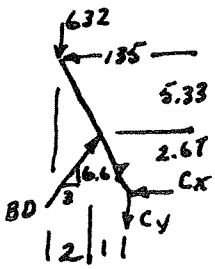

$\Sigma M_C = 0$

$\frac{3}{7.31} BD \times 2.67 + \frac{6.67}{7.31} BD \times 1 = 632 \times 3 + 135 \times 8$

$BD = 1490$ lb C

5-64

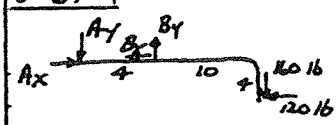

$\Sigma M_A = 0$

$4B_y = 160(14) + 120(4)$

$B_y = 680$ lb

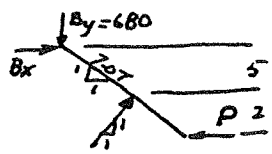

$\Sigma F_x = 0$

$.707 D = 680$

$D = 962$ lb

$\Sigma M_B = 0$

$7.07(962) = 7P$

$P = 971$ lb ←

5-65

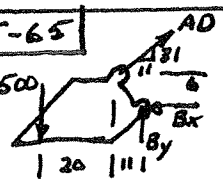

$\Sigma M_B = 0$

$\frac{11}{32.9} AD \times 6 + \frac{31}{32.9} AD \times 11 = 500 \times 31$

$AD = 1253$ lb

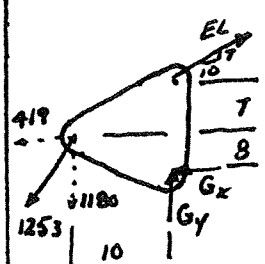

$\Sigma M_G = 0$

$\frac{10}{12.2} EL \times 15 = (1180 \times 10) + 419 \times 8$

$EL = 1230$ lb

$\Sigma F_y = 0$

$G_y + \frac{7}{12.2} \times 1230 = 1180$

$G_y = 473$ lb

$\Sigma F_x = 0$

$G_x + 419 = \frac{10}{12.2} \times 1230$

$G_x = 591$ lb

5-66

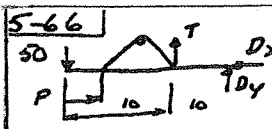

$\Sigma M_D = 0$

$10T = 50(20) + 5P \cdots$ ①

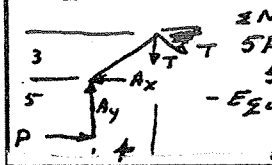

$\Sigma M_A = 0$

$5P = \left(T + \frac{3}{5}T\right)4 + \frac{4}{5}T(3)$

$5P = 8.8T \cdots$ ②

- Equating

$T = 833$ lb

$P = 1467$ lb

5-67

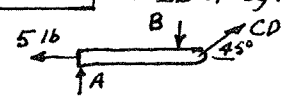

FBD of cylinder

$\Sigma F_x = 0$

$.707 CD = 5$

$CD = 7.07$ lb

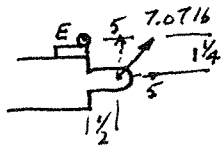

ΣM_E

torque $= (5)(\frac{1}{2}) + 5(1\frac{1}{4})$

$= 8.75$ lb-in

5-68

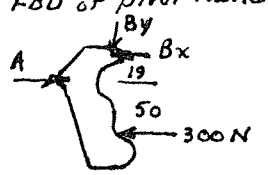

FBD of pivot handle

$\Sigma M_B = 0$

$19A = 300(69)$

$A = 1089$ N

$\Sigma F_x = 0$

$B_x = 1089$ N

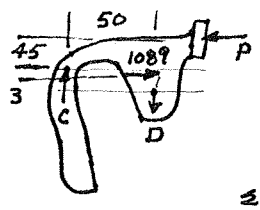

$\Sigma F_x = 0$

$P = 1089$ N

$\Sigma M_C = 0$

$50D = 1089(3) + 1089(45)$

$D = 1045$ N

$\Sigma F_y = 0$

$C = 1045$ N

5-69

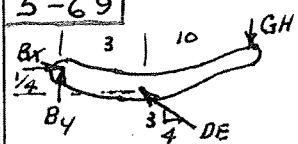

$\Sigma M_B = 0$

$13 GH + \frac{4}{5} DE\left(\frac{1}{4}\right) = \frac{3}{5} DE(3)$

$GH = 0.123 DE$ ---- ①

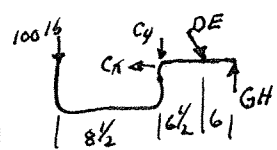

$\Sigma M_C = 0$

$GH(12.5) + 100(8.5) = \frac{3}{5} DE(6.5)$

Subst. ①

$GH = 44.3$ lb

5-70

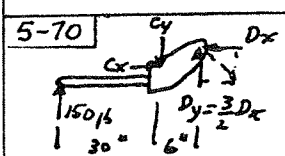

$\Sigma M_C = 0$

$D_x(3) + \frac{3}{2} D_x(6) = 150(30)$

$D_x = 375$ lb

$\therefore D_y = 562$ lb

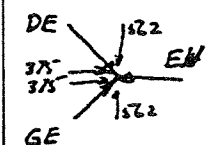

$\Sigma F_x = 0$

$EH = 750$ lb

5-71

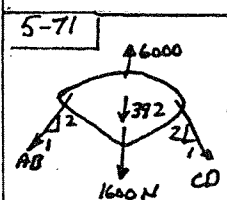

$AB = CD$

$\Sigma F_y = 0$

$2\left(\frac{2}{2.24} AB\right) + 390 + 1600 = 6000$

$AB = CD = 2.25$ kN T

5-72

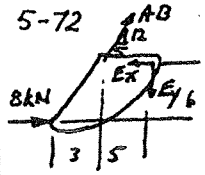

$\Sigma M_E = 0$

$8(6) = \frac{12}{13} AB(5)$

$AB = 10.4 \text{ kN } T$

$\Sigma F_x = 0$

$\frac{5}{13}(10.4) + 8 = E_x$

$E_x = 12 \text{ kN}$

$\Sigma F_y = 0$

$E_y = \frac{12}{13}(10.4) = 9.6 \text{ kN}$

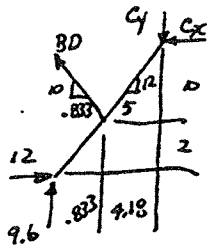

$\Sigma M_C = 0$

$\frac{10}{10.03} BD(4.18) + \frac{.833}{10.03} BD(10)$

$+ 9.6(5) = 12(12)$

$BD = 19.2 \text{ kN } T$

5-73

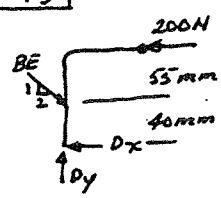

$\Sigma M_D = 0$

$\frac{2}{2.24} BE(40) = 200(95)$

$BE = 532 \text{ N } C$

$\Sigma F_y = 0$

$D_y = \frac{1}{2.24}(532) = 238 \text{ N} \uparrow$

$\Sigma F_x = 0$

$D_x + 200 = \frac{2}{2.24}(532)$

$D_x = 275 \text{ N} \leftarrow$

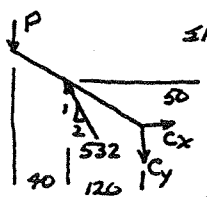

$\Sigma M_C = 0$

$P(160) + \frac{2}{2.24}(532)(50)$

$= \frac{1}{2.24}(532)(120)$

$P = 29.7 \text{ N} \downarrow$

$\Sigma F_x = 0$

$C_x = \frac{2}{2.24}(532) = 475 \text{ N} \rightarrow$

$\Sigma F_y = 0$

$C_y + 29.7 = \frac{1}{2.24}(532)$

$C_y = 208 \text{ N} \downarrow$

5-74

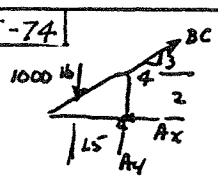

$\Sigma M_A = 0$

$\frac{4}{5} BC(2) = 1000(1.5)$

$BC = 937 \text{ lb } T$

$\Sigma F_y = 0$

$A_y = 1000 - \frac{3}{5}(937) = 438 \text{ lb} \uparrow$

$\Sigma F_x = 0$

$A_x = \frac{4}{5}(937) = 750 \text{ lb} \leftarrow$

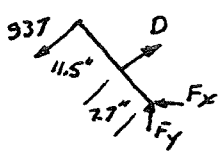

$\Sigma M_F = 0$

$7.7 D = 937(19.2)$

$D = 2340 \text{ lb } T$

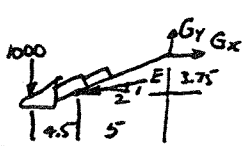

$\Sigma M_G = 0$

$\frac{1}{2.24} E(5) + 1000(3.5) = \frac{2}{2.24} E(3.75)$

$E = 8510 \text{ lb } C.$

5-75

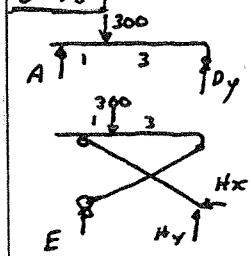

$\Sigma M_D = 0$

$4A = 300(3)$

$A = 225 \text{ lb}$

$\Sigma F_x = 0 \quad H_x = 0$

$\Sigma M_E = 0$

$4H_y = 300(1)$

$H_y = 75 \text{ lb}$

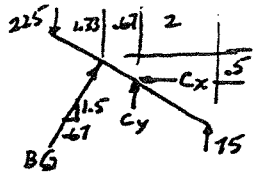

$\Sigma M_C = 0$

$\frac{1.5}{1.64} BG(.67) + \frac{.67}{1.64} BG(.5)$

$= 225(2) + 75(2)$

$BG = 734 \text{ lb } C$

5-76

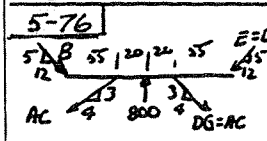

$\Sigma M_D = 0$

$\frac{5}{13} B(95) + \frac{3}{5} AC(40) = 800(20)$

$+ \frac{5}{13} B(55)$

$AC = 667 - .642B \cdots\cdots (1)$

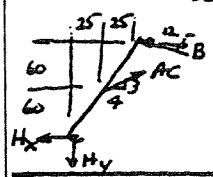

$\Sigma M_H = 0$

$\frac{12}{13} B(120) + \frac{5}{13} B(50) + \frac{3}{5} AC(25) = \frac{4}{5} AC(60)$

$AC = 3.94 B \cdots\cdots (2)$

Equating

$B = 146 \text{ N}$

$AC = 573 \text{ N } T$

5-77

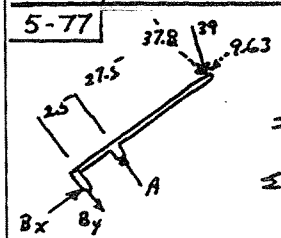

$\Sigma M_B = 0$

$2.5A + 9.63(6) = 37.8(30)$

$A = 430 \text{ lb}$

$\Sigma F_x = 0$

$B_x = 9.63 \text{ lb}$

$\Sigma F_y = 0$

$B_y + 37.8 = 430$

$B_y = 392 \text{ lb}$

5-78
& 5-79

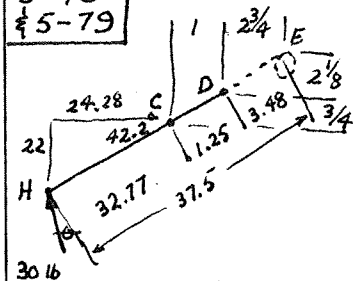

Slope of AC

$\sin\theta = \frac{1.125}{1.5}$

$\theta = 48.6°$

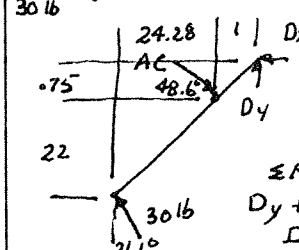

$\Sigma M_D = 0$

$AC \sin 48.6(1) + AC \cos 48.6(.75)$

$= 30 \sin 21.1(22.75) + 30 \cos 21.1(25.28)$

$AC = 765 \text{ lb } C$

$\Sigma F_y = 0$

$D_y + 30 \cos 21.1 = 765 \sin 48.6$

$D_y = 546 \text{ lb}$

$\Sigma F_x = 0$

$D_x = 765 \cos 48.6 - 30 \sin 21.1 = 495 \text{ lb}$

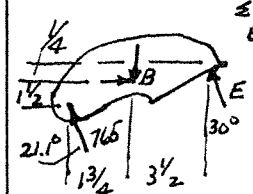

$\Sigma M_B = 0$

$E \sin 30(.25) + E \cos 30(3.5)$

$= 765 \sin 21.1(1\tfrac{1}{2}) + 765 \cos 21.1(1\tfrac{3}{4})$

$E = 527 \text{ lb}$

$\Sigma F_y = 0$

$B_y = 527 \cos 30 + 765 \cos 21.1$

$B_y = 1170 \text{ lb}$

$\Sigma F_x = 0$

$B_x = 527 \sin 30 + 765 \sin 21.1$

$B_x = 539 \text{ lb}$

Visit TestBankDeal.com to get complete for all chapters