Feedback Control of Dynamic Systems 7th Edition Franklin Solutions Manual

2000

# Solutions Manual: Chapter 2

**7th Edition**

# Feedback Control of Dynamic Systems

Gene F. Franklin

J. David Powell

Abbas Emami-Naeini

Assisted by:
H. K. Aghajan
H. Al-Rahmani
P. Coulot
P. Dankoski
S. Everett
R. Fuller
T. Iwata
V. Jones
F. Safai
L. Kobayashi
H-T. Lee
E. Thuriyasena
M. Matsuoka

© 2015 Pearson Education, Inc., Upper Saddle River, NJ. All rights reserved. This publication is protected by Copyright and written permission should be obtained from the publisher prior to any prohibited reproduction, storage in a retrieval system, or transmission in any form or by any means, electronic, mechanical, photocopying, recording, or likewise. For information regarding permission(s), write to: Rights and Permissions Department, Pearson Education, Inc., Upper Saddle River, NJ 07458.

Visit TestBankDeal.com to get complete for all chapters

# Chapter 2

# Dynamic Models

## Problems and Solutions for Section 2.1

1.

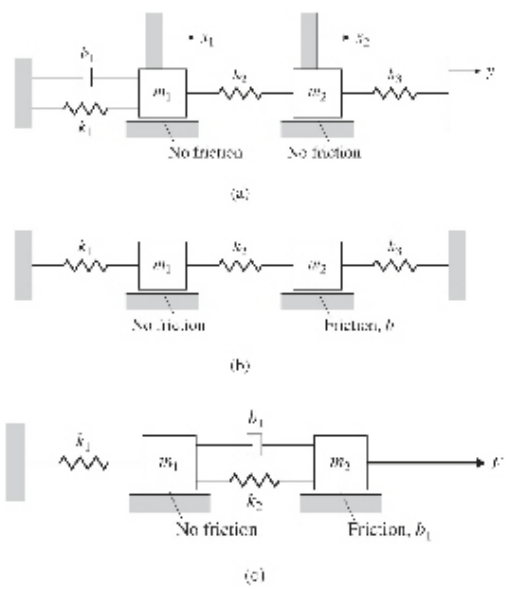

Fig. 2.41 Mechanical systems

**Solution:**

Write the differential equations for the mechanical systems shown in Fig. 2.41. For (a) and (b), state whether you think the system will eventually decay so that it has no motion at all, given that there are non-zero initial conditions for both masses, and give a reason for your answer.

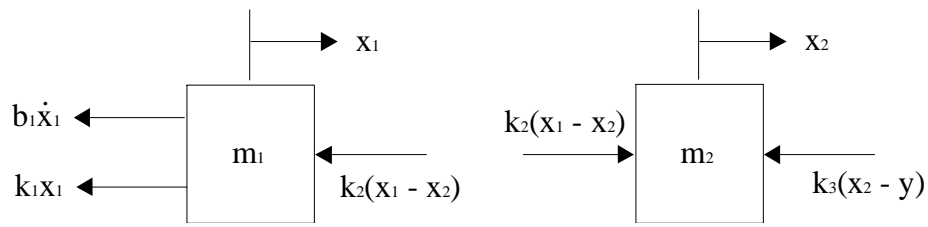

The key is to draw the Free Body Diagram (FBD) in order to keep the signs right. For (a), to identify the direction of the spring forces on the



© 2015 Pearson Education, Inc., Upper Saddle River, NJ. All rights reserved. This publication is protected by Copyright and written permission should be obtained from the publisher prior to any prohibited reproduction, storage in a retrieval system, or transmission in any form or by any means, electronic, mechanical, photocopying, recording, or likewise. For information regarding permission(s), write to: Rights and Permissions Department, Pearson Education, Inc., Upper Saddle River, NJ 07458.

object, let $x_2 = 0$ and fixed and increase $x_1$ from 0. Then the $k_1$ spring will be stretched producing its spring force to the left and the $k_2$ spring will be compressed producing its spring force to the left also. You can use the same technique on the damper forces and the other mass.

Free body diagram for Problem 2.1(a)

(a)

$$\begin{aligned} m_1\ddot{x}_1 &= -k_1x_1 - b_1\dot{x}_1 - k_2\left(x_1 - x_2\right) \\ m_2\ddot{x}_2 &= -k_2\left(x_2 - x_1\right) - k_3\left(x_2 - y\right) \end{aligned}$$

There is friction affecting the motion of mass 1 which will continue to take energy out of the system as long as there is any movement of $x_1$.Mass 2 is undamped; therefore it will tend to continue oscillating. However, its motion will drive mass 1 through the spring; therefore, the entire system will continue to lose energy and will eventually decay to zero motion for both masses.

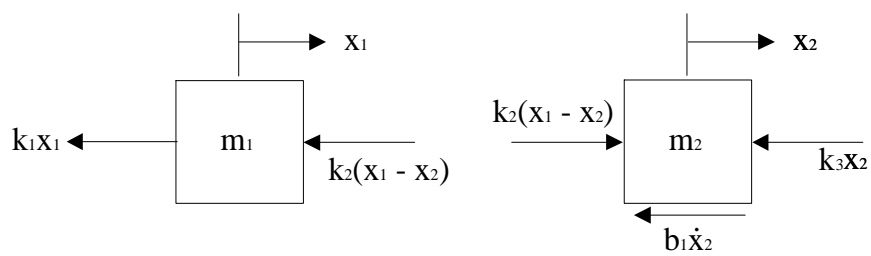


Free body diagram for Problem 2.1(b)

$$\begin{aligned} m_1\ddot{x}_1 &= -k_1x_1 - k_2(x_1 - x_2) \\ m_2\ddot{x}_2 &= -k_2(x_2 - x_1) - b_1\dot{x}_2 - k_3x_2 \end{aligned}$$

Again, there is friction on mass 2 so there will continue to be a loss of energy as long as there is any motion; hence the motion of both masses will eventually decay to zero.

© 2015 Pearson Education, Inc., Upper Saddle River, NJ. All rights reserved. This publication is protected by Copyright and written permission should be obtained from the publisher prior to any prohibited reproduction, storage in a retrieval system, or transmission in any form or by any means, electronic, mechanical, photocopying, recording, or likewise. For information regarding permission(s), write to: Rights and Permissions Department, Pearson Education, Inc., Upper Saddle River, NJ 07458.

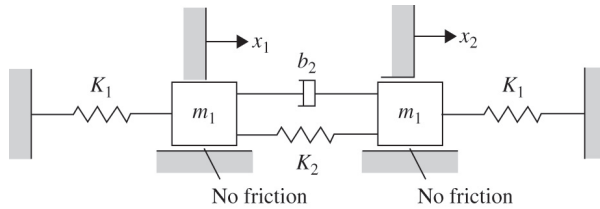


Figure 2.42: Mechanical system for Problem 2.2

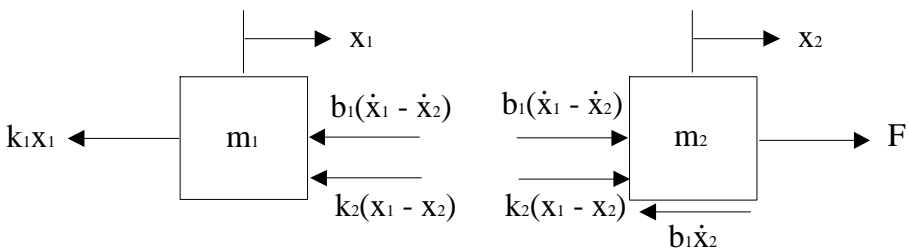


Free body diagram for Problem 2.1 (c)

$$
\begin{aligned}
m_1\ddot{x}_1 &= -k_1x_1 - k_2(x_1 - x_2) - b_1(\dot{x}_1 - \dot{x}_2) \\
m_2\ddot{x}_2 &= F - k_2(x_2 - x_1) - b_1(\dot{x}_2 - \dot{x}_1) - b_1\dot{x}_2
\end{aligned}
$$

2. Write the differential equations for the mechanical systems shown in Fig. 2.42. State whether you think the system will eventually decay so that it has no motion at all, given that there are non-zero initial conditions for both masses, and give a reason for your answer.

   **Solution:**

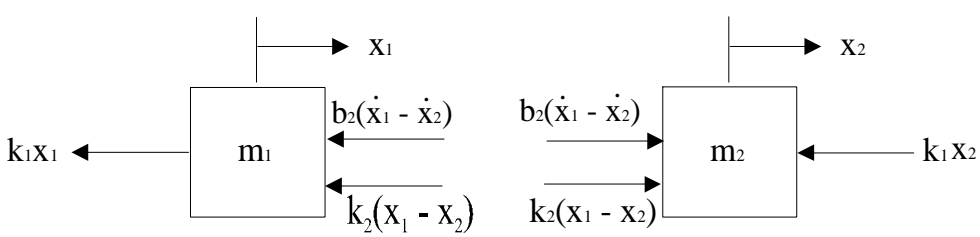

   The key is to draw the Free Body Diagram (FBD) in order to keep the signs right. To identify the direction of the spring forces on the left side object, let $x_2 = 0$ and increase $x_1$ from 0. Then the $k_1$ spring on the left will be stretched producing its spring force to the left and the $k_2$ spring will be compressed producing its spring force to the left also. You can use the same technique on the damper forces and the other mass.

Free body diagram for Problem 2.2

© 2015 Pearson Education, Inc., Upper Saddle River, NJ. All rights reserved. This publication is protected by Copyright and written permission should be obtained from the publisher prior to any prohibited reproduction, storage in a retrieval system, or transmission in any form or by any means, electronic, mechanical, photocopying, recording, or likewise. For information regarding permission(s), write to: Rights and Permissions Department, Pearson Education, Inc., Upper Saddle River, NJ 07458.

Then the forces are summed on each mass, resulting in

$$
\begin{aligned}
m_1\ddot{x}_1 &= -k_1x_1 - k_2(x_1 - x_2) - b_1(\dot{x}_1 - \dot{x}_2) \\
m_2\ddot{x}_2 &= k_2(x_1 - x_2) - b_1(\dot{x}_1 - \dot{x}_2) - k_1x_2
\end{aligned}
$$

The *relative* motion between $x_1$ and $x_2$ will decay to zero due to the damper. However, the two masses will continue oscillating together without decay since there is no friction opposing that motion and flexure of the end springs is all that is required to maintain the oscillation of the two masses. However, note that the two end springs have the same spring constant and the two masses are equal If this had not been true, the two masses would oscillate with different frequencies and the damper would be excited thus taking energy out of the system.

3.

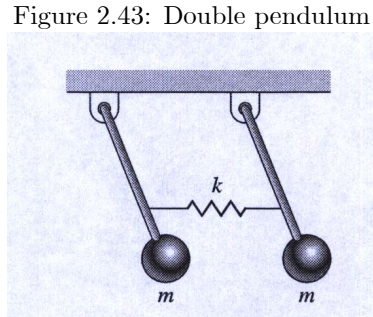

Figure 2.43: Double pendulum

Write the equations of motion for the double-pendulum system shown in Fig. 2.43. Assume the displacement angles of the pendulums are small enough to ensure that the spring is always horizontal. The pendulum rods are taken to be massless, of length $l$, and the springs are attached 3/4 of the way down.

**Solution:**

© 2015 Pearson Education, Inc., Upper Saddle River, NJ. All rights reserved. This publication is protected by Copyright and written permission should be obtained from the publisher prior to any prohibited reproduction, storage in a retrieval system, or transmission in any form or by any means, electronic, mechanical, photocopying, recording, or likewise. For information regarding permission(s), write to: Rights and Permissions Department, Pearson Education, Inc., Upper Saddle River, NJ 07458.

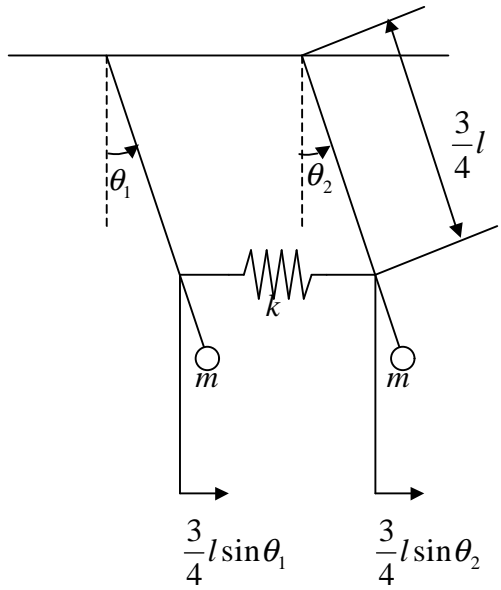


Define coordinates

If we write the moment equilibrium about the pivot point of the left pendulem from the free body diagram,

$$M = -mgl\sin\theta_1 - k\frac{3}{4}l\left(\sin\theta_1 - \sin\theta_2\right)\cos\theta_1\frac{3}{4}l = ml^2\ddot{\theta}_1$$

$$ml^2\ddot{\theta}_1 + mgl\sin\theta_1 + \frac{9}{16}kl^2\cos\theta_1\left(\sin\theta_1 - \sin\theta_2\right) = 0$$

Similary we can write the equation of motion for the right pendulem

$$-mgl\sin\theta_2 + k\frac{3}{4}l\left(\sin\theta_1 - \sin\theta_2\right)\cos\theta_2\frac{3}{4}l = ml^2\ddot{\theta}_2$$

As we assumed the angles are small, we can approximate using $\sin\theta_1 \approx \theta_1, \sin\theta_2 \approx \theta_2$, $\cos\theta_1 \approx 1$, and $\cos\theta_2 \approx 1$. Finally the linearized equations of motion becomes,

$$\begin{aligned} ml\ddot{\theta}_1 + mg\theta_1 + \frac{9}{16}kl\left(\theta_1 - \theta_2\right) &= 0 \\ ml\ddot{\theta}_2 + mg\theta_2 + \frac{9}{16}kl\left(\theta_2 - \theta_1\right) &= 0 \end{aligned}$$

Or

© 2015 Pearson Education, Inc., Upper Saddle River, NJ. All rights reserved. This publication is protected by Copyright and written permission should be obtained from the publisher prior to any prohibited reproduction, storage in a retrieval system, or transmission in any form or by any means, electronic, mechanical, photocopying, recording, or likewise. For information regarding permission(s), write to: Rights and Permissions Department, Pearson Education, Inc., Upper Saddle River, NJ 07458.

$$\begin{aligned}\ddot{\theta}_1 + \frac{g}{l}\theta_1 + \frac{9}{16}\frac{k}{m}(\theta_1 - \theta_2) &= 0 \\ \ddot{\theta}_2 + \frac{g}{l}\theta_2 + \frac{9}{16}\frac{k}{m}(\theta_2 - \theta_1) &= 0\end{aligned}$$

4. Write the equations of motion of a pendulum consisting of a thin, 2-kg stick of length $l$ suspended from a pivot. How long should the rod be in order for the period to be exactly 1 sec? (The inertia $I$ of a thin stick about an endpoint is $\frac{1}{3}ml^2$. Assume $\theta$ is small enough that $\sin\theta \cong \theta$.)

   **Solution:**

   Let's use Eq. (2.14)

$$M = I\alpha,$$

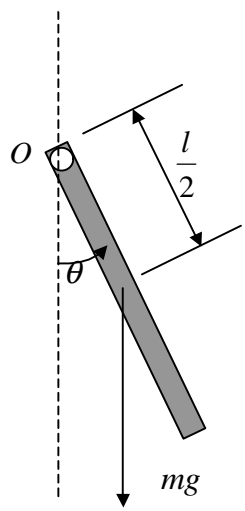


Define coordinates and forces

Moment about point $O$.

$$\begin{aligned}M_O &= -mg \times \frac{l}{2}\sin\theta = I_O\ddot{\theta} \\ &= \frac{1}{3}ml^2\ddot{\theta}\end{aligned}$$

$$\ddot{\theta} + \frac{3g}{2l}\sin\theta = 0$$

© 2015 Pearson Education, Inc., Upper Saddle River, NJ. All rights reserved. This publication is protected by Copyright and written permission should be obtained from the publisher prior to any prohibited reproduction, storage in a retrieval system, or transmission in any form or by any means, electronic, mechanical, photocopying, recording, or likewise. For information regarding permission(s), write to: Rights and Permissions Department, Pearson Education, Inc., Upper Saddle River, NJ 07458.

As we assumed $\theta$ is small,

$$\ddot{\theta} + \frac{3g}{2l}\theta = 0$$

The frequency only depends on the length of the rod

$$\omega^2 = \frac{3g}{2l}$$

$$\begin{aligned} T &= \frac{2\pi}{\omega} = 2\pi\sqrt{\frac{2l}{3g}} = 2 \\ l &= \frac{3g}{8\pi^2} = 0.3725\,\mathrm{m} \end{aligned}$$

Grandfather clocks have a period of 2 sec, i.e., 1 sec for a swing from one side to the other. This pendulum is shorter because the period is faster. But if the period had been 2 sec, the pendulum length would have been 1.5 meters, and the clock itself would have been about 2 meters to house the pendulum and the clock face.

<Side notes>

(a) Compare the formula for the period, $T = 2\pi\sqrt{\frac{2l}{3g}}$ with the well known formula for the period of a point mass hanging with a string with length $l$. $T = 2\pi\sqrt{\frac{l}{g}}$.

(b) Important!

In general, Eq. (2.14) is valid only when the reference point for the moment and the moment of inertia is the mass center of the body. However, we also can use the formular with a reference point other than mass center when the point of reference is fixed or not accelerating, as was the case here for point O.

5. For the car suspension discussed in Example 2.2, plot the position of the car and the wheel after the car hits a "unit bump" (i.e., $r$ is a unit step) using Matlab. Assume that $m_1 = 10$ kg, $m_2 = 250$ kg, $k_w = 500,000$ N/m, $k_s = 10,000$ N/m. Find the value of $b$ that you would prefer if you were a passenger in the car.

**Solution:**

The transfer function of the suspension was given in the example in Eq. (2.12) to be:

© 2015 Pearson Education, Inc., Upper Saddle River, NJ. All rights reserved. This publication is protected by Copyright and written permission should be obtained from the publisher prior to any prohibited reproduction, storage in a retrieval system, or transmission in any form or by any means, electronic, mechanical, photocopying, recording, or likewise. For information regarding permission(s), write to: Rights and Permissions Department, Pearson Education, Inc., Upper Saddle River, NJ 07458.

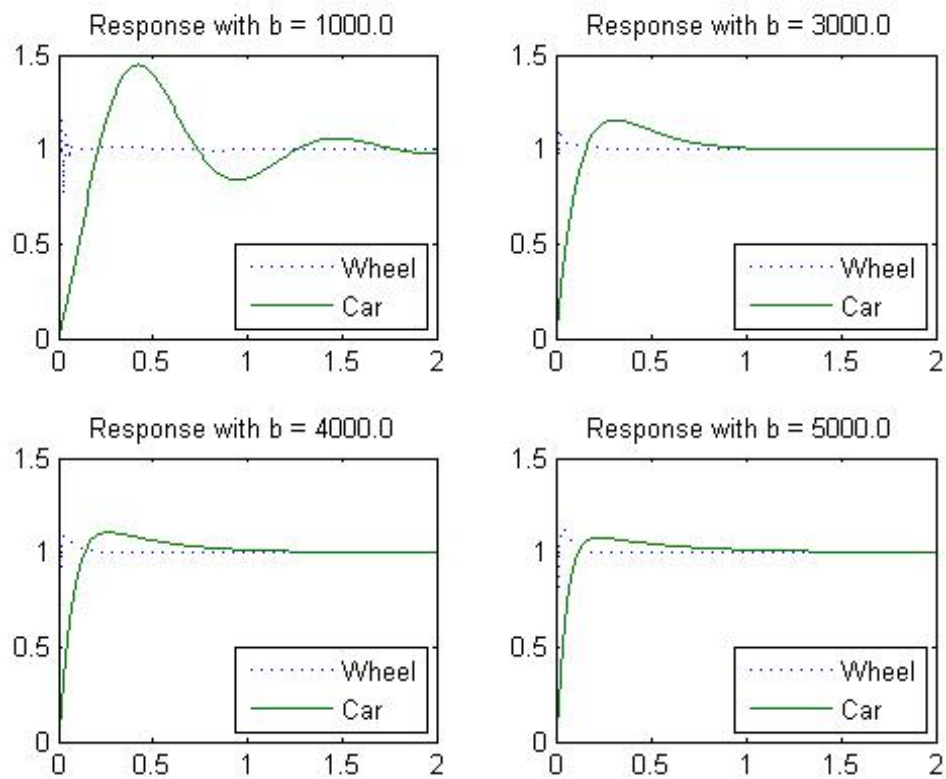


(a)

$$\frac{Y(s)}{R(s)} = \frac{\frac{k_w b}{m_1 m_2}(s + \frac{k_s}{b})}{s^4 + (\frac{b}{m_1} + \frac{b}{m_2})s^3 + (\frac{k_s}{m_1} + \frac{k_s}{m_2} + \frac{k_w}{m_1})s^2 + (\frac{k_w b}{m_1 m_2})s + \frac{k_w k_s}{m_1 m_2}}.$$

This transfer function can be put directly into Matlab along with the numerical values as shown below. Note that $b$ is not the damping ratio, but damping. We need to find the proper order of magnitude for $b$, which can be done by trial and error. What passengers feel is the position of the car. Some general requirements for the smooth ride will be, slow response with small overshoot and oscillation. While the smallest overshoot is with b=5000, the jump in car position happens the fastest with this damping value.

From the figures, $b \approx 3000$ appears to be the best compromise. There is too much overshoot for lower values, and the system gets too fast (and harsh) for larger values.

© 2015 Pearson Education, Inc., Upper Saddle River, NJ. All rights reserved. This publication is protected by Copyright and written permission should be obtained from the publisher prior to any prohibited reproduction, storage in a retrieval system, or transmission in any form or by any means, electronic, mechanical, photocopying, recording, or likewise. For information regarding permission(s), write to: Rights and Permissions Department, Pearson Education, Inc., Upper Saddle River, NJ 07458.

```
% Problem 2.5
clear all, close all

m1 = 10;
m2 = 250;
kw = 500000;
ks = 10000;
Bd = [ 1000 3000 4000 5000];
t = 0:0.01:2;

for i = 1:4
    b = Bd(i);
    A=[0 1 0 0;-( ks/m1 + kw/m1 ) -b/m1 ks/m1 b/m1;
 0 0 0 1; ks/m2 b/m2 -ks/m2 -b/m2 ];
    B=[0; kw/m1; 0; 0 ];
    C=[ 1 0 0 0; 0 0 1 0 ];
    D=0;
    y=step(A,B,C,D,1,t);
    subplot(2,2,i);
    plot( t, y(:,1), ':', t, y(:,2), '-' );
    legend('Wheel','Car');
    ttl = sprintf('Response with b = %4.1f ',b );
    title(ttl);
end
```

6. Write the equations of motion for a body of mass $M$ suspended from a fixed point by a spring with a constant $k$. Carefully define where the body's displacement is zero.

**Solution:**

Some care needs to be taken when the spring is suspended vertically in the presence of the gravity. We define $x = 0$ to be when the spring is unstretched with no mass attached as in (a). The static situation in (b) results from a balance between the gravity force and the spring.

© 2015 Pearson Education, Inc., Upper Saddle River, NJ. All rights reserved. This publication is protected by Copyright and written permission should be obtained from the publisher prior to any prohibited reproduction, storage in a retrieval system, or transmission in any form or by any means, electronic, mechanical, photocopying, recording, or likewise. For information regarding permission(s), write to: Rights and Permissions Department, Pearson Education, Inc., Upper Saddle River, NJ 07458.

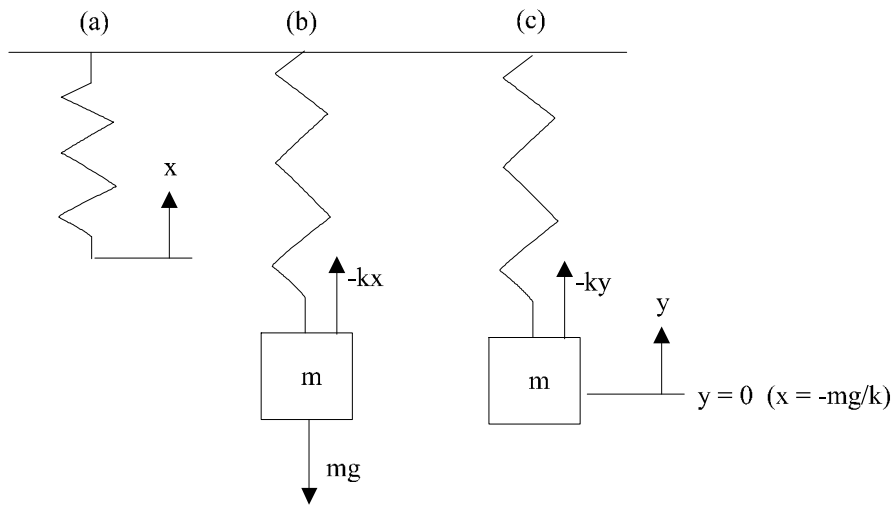


From the free body diagram in (b), the dynamic equation results

$$m\ddot{x} = -kx - mg.$$

We can manipulate the equation

$$m\ddot{x} = -k\left(x + \frac{m}{k}g\right),$$

so if we replace $x$ using $y = x + \frac{m}{k}g$,

$$\begin{aligned} m\ddot{y} &= -ky \\ m\ddot{y} + ky &= 0 \end{aligned}$$

The equilibrium value of $x$ including the effect of gravity is at $x = -\frac{m}{k}g$ and $y$ represents the motion of the mass about that equilibrium point.

An alternate solution method, which is applicable for any problem involving vertical spring motion, is to define the motion to be with respect to the static equilibrium point of the springs including the effect of gravity, and then to proceed as if no gravity was present. In this problem, we would define $y$ to be the motion with respect to the equilibrium point, then the FBD in (c) would result directly in

$$m\ddot{y} = -ky.$$

7. Automobile manufacturers are contemplating building active suspension systems. The simplest change is to make shock absorbers with a changeable damping, $b(u_1)$. It is also possible to make a device to be placed in parallel with the springs that has the ability to supply an equal force, $u_2$, in opposite directions on the wheel axle and the car body.

© 2015 Pearson Education, Inc., Upper Saddle River, NJ. All rights reserved. This publication is protected by Copyright and written permission should be obtained from the publisher prior to any prohibited reproduction, storage in a retrieval system, or transmission in any form or by any means, electronic, mechanical, photocopying, recording, or likewise. For information regarding permission(s), write to: Rights and Permissions Department, Pearson Education, Inc., Upper Saddle River, NJ 07458.

(a) Modify the equations of motion in Example 2.2 to include such control inputs.

(b) Is the resulting system linear?

(c) Is it possible to use the forcer, $u_2$, to completely replace the springs and shock absorber? Is this a good idea?

**Solution:**

(a)

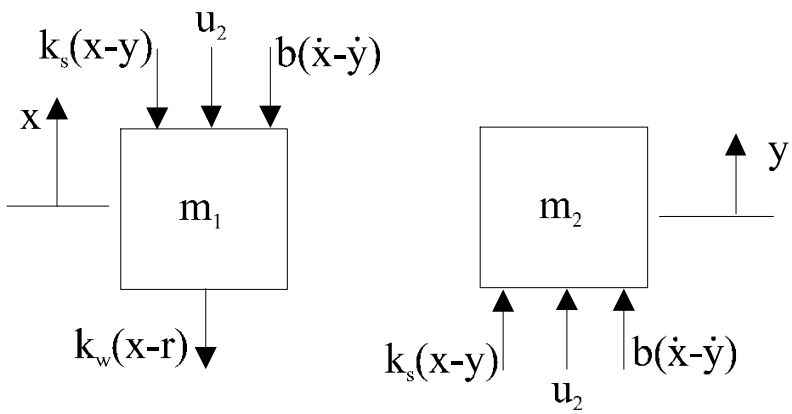

The FBD shows the addition of the variable force, $u_2$, and shows $b$ as in the FBD of Fig. 2.5, however, here $b$ is a function of the control variable, $u_1$. The forces below are drawn in the direction that would result from a positive displacement of $x$.

Free body diagram

$$
\begin{aligned}
m_1\ddot{x} &= b(u_1)(\dot{y}-\dot{x}) + k_s(y-x) - k_w(x-r) - u_2 \\
m_2\ddot{y} &= -k_s(y-x) - b(u_1)(\dot{y}-\dot{x}) + u_2
\end{aligned}
$$

(b) The system is linear with respect to $u_2$ because it is additive. But $b$ is not constant so the system is non-linear with respect to $u_1$ because the control essentially multiplies a state element. So if we add controllable damping, the system becomes non-linear.

(c) It is technically possible. However, it would take very high forces and thus a lot of power and is therefore not done. It is a much better solution to modulate the damping coefficient by changing orifice sizes in the shock absorber and/or by changing the spring forces by increasing or decreasing the pressure in air springs. These features are now available on some cars... where the driver chooses between a soft or stiff ride.

8.

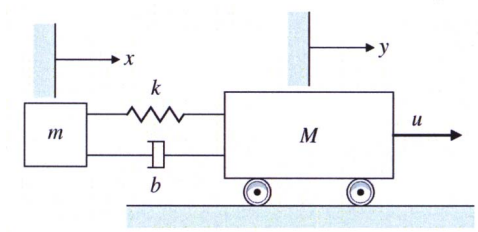

Figure 2.44: Schematic of a system with flexibility

In many mechanical positioning systems there is flexibility between one part of the system and another. An example is shown in Figure 2.6

© 2015 Pearson Education, Inc., Upper Saddle River, NJ. All rights reserved. This publication is protected by Copyright and written permission should be obtained from the publisher prior to any prohibited reproduction, storage in a retrieval system, or transmission in any form or by any means, electronic, mechanical, photocopying, recording, or likewise. For information regarding permission(s), write to: Rights and Permissions Department, Pearson Education, Inc., Upper Saddle River, NJ 07458.

where there is flexibility of the solar panels. Figure 2.44 depicts such a situation, where a force $u$ is applied to the mass $M$ and another mass $m$ is connected to it. The coupling between the objects is often modeled by a spring constant $k$ with a damping coefficient $b$, although the actual situation is usually much more complicated than this.

(a) Write the equations of motion governing this system.

(b) Find the transfer function between the control input, $u$, and the output, $y$.

**Solution:**

(a)

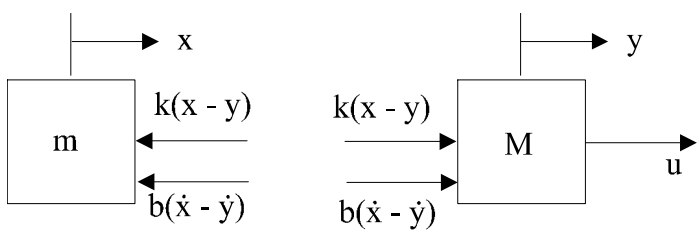

The FBD for the system is

Free body diagrams

which results in the equations

$$\begin{aligned} m\ddot{x} &= -k(x-y) - b(\dot{x}-\dot{y}) \\ M\ddot{y} &= u + k(x-y) + b(\dot{x}-\dot{y}) \end{aligned}$$

or

$$\begin{aligned} \ddot{x} + \frac{k}{m}x + \frac{b}{m}\dot{x} - \frac{k}{m}y - \frac{b}{m}\dot{y} &= 0 \\ -\frac{k}{M}x - \frac{b}{M}\dot{x} + \ddot{y} + \frac{k}{M}y + \frac{b}{M}\dot{y} &= \frac{1}{M}u \end{aligned}$$

© 2015 Pearson Education, Inc., Upper Saddle River, NJ. All rights reserved. This publication is protected by Copyright and written permission should be obtained from the publisher prior to any prohibited reproduction, storage in a retrieval system, or transmission in any form or by any means, electronic, mechanical, photocopying, recording, or likewise. For information regarding permission(s), write to: Rights and Permissions Department, Pearson Education, Inc., Upper Saddle River, NJ 07458.

(b) If we make Laplace Transform of the equations of motion

$$\begin{aligned} s^2X + \frac{k}{m}X + \frac{b}{m}sX - \frac{k}{m}Y - \frac{b}{m}sY &= 0 \\ -\frac{k}{M}X - \frac{b}{M}sX + s^2Y + \frac{k}{M}Y + \frac{b}{M}sY &= \frac{1}{M}U \end{aligned}$$

In matrix form,

$$\begin{bmatrix} ms^2 + bs + k & -(bs+k) \\ -(bs+k) & Ms^2 + bs + k \end{bmatrix} \begin{bmatrix} X \\ Y \end{bmatrix} = \begin{bmatrix} 0 \\ U \end{bmatrix}$$

From Cramer's Rule,

$$\begin{aligned} Y &= \frac{\det \begin{bmatrix} ms^2 + bs + k & 0 \\ -(bs+k) & U \end{bmatrix}}{\det \begin{bmatrix} ms^2 + bs + k & -(bs+k) \\ -(bs+k) & Ms^2 + bs + k \end{bmatrix}} \\ &= \frac{ms^2 + bs + k}{(ms^2 + bs + k)(Ms^2 + bs + k) - (bs+k)^2} U \end{aligned}$$

Finally,

$$\begin{aligned} \frac{Y}{U} &= \frac{ms^2 + bs + k}{(ms^2 + bs + k)(Ms^2 + bs + k) - (bs+k)^2} \\ &= \frac{ms^2 + bs + k}{mMs^4 + (m+M)bs^3 + (M+m)ks^2} \end{aligned}$$

9. Modify the equation of motion for the cruise control in Example 2.1, Eq(2.4), so that it has a control law; that is, let

$$u = K(v_r - v),$$

where

$$\begin{aligned} v_r &= \text{reference speed} \\ K &= \text{constant.} \end{aligned}$$

This is a 'proportional' control law where the difference between $v_r$ and the actual speed is used as a signal to speed the engine up or slow it down. Put the equations in the standard state-variable form with $v_r$ as the input and $v$ as the state. Assume that $m = 1500$ kg and $b = 70$ N $\cdot$ s/m, and

© 2015 Pearson Education, Inc., Upper Saddle River, NJ. All rights reserved. This publication is protected by Copyright and written permission should be obtained from the publisher prior to any prohibited reproduction, storage in a retrieval system, or transmission in any form or by any means, electronic, mechanical, photocopying, recording, or likewise. For information regarding permission(s), write to: Rights and Permissions Department, Pearson Education, Inc., Upper Saddle River, NJ 07458.

find the response for a unit step in $v_r$ using MATLAB. Using trial and error, find a value of K that you think would result in a control system in which the actual speed converges as quickly as possible to the reference speed with no objectional behavior.

**Solution:**

$$\dot{v} + \frac{b}{m}v = \frac{1}{m}u$$

substitute in $u = K(v_r - v)$

$$\dot{v} + \frac{b}{m}v = \frac{1}{m}u = \frac{K}{m}(v_r - v)$$

Rearranging, yields the closed-loop system equations,

$$\dot{v} + \frac{b}{m}v + \frac{K}{m}v = \frac{K}{m}v_r$$

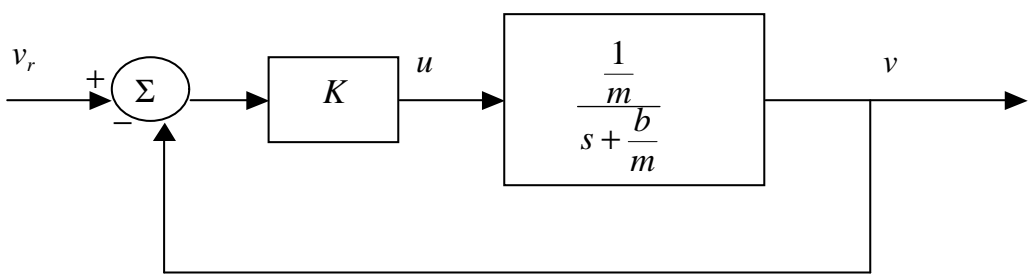

A block diagram of the scheme is shown below where the car dynamics are depicted by its transfer function from Eq. 2.7.

Block diagram

The transfer function of the closed-loop system is,

$$\frac{V(s)}{V_r(s)} = \frac{\frac{K}{m}}{s + \frac{b}{m} + \frac{K}{m}}$$

so that the inputs for Matlab are

$$\begin{aligned} num &= \frac{K}{m} \\ den &= [1 \quad \frac{b}{m} + \frac{K}{m}] \end{aligned}$$

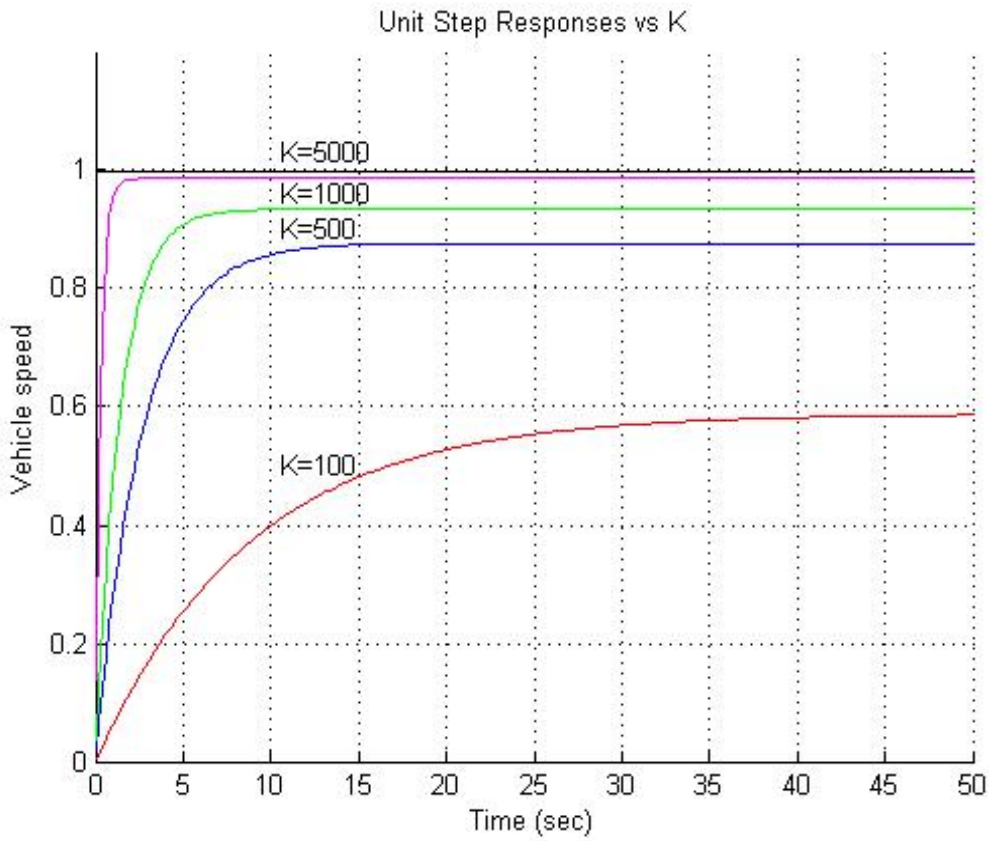

For $K = 100, 500, 1000, 5000$ We have,

© 2015 Pearson Education, Inc., Upper Saddle River, NJ. All rights reserved. This publication is protected by Copyright and written permission should be obtained from the publisher prior to any prohibited reproduction, storage in a retrieval system, or transmission in any form or by any means, electronic, mechanical, photocopying, recording, or likewise. For information regarding permission(s), write to: Rights and Permissions Department, Pearson Education, Inc., Upper Saddle River, NJ 07458.

We can see that the larger the $K$ is, the better the performance, with no objectionable behaviour for any of the cases. The fact that increasing $K$ also results in the need for higher acceleration is less obvious from the plot but it will limit how fast $K$ can be in the real situation because the engine has only so much poop. Note also that the error with this scheme gets quite large with the lower values of $K$. You will find out how to eliminate this error in chapter 4 using integral control, which is contained in all cruise control systems in use today. For this problem, a reasonable compromise between speed of response and steady state errors would be $K = 1000$, where it responds in 5 seconds and the steady state error is 5%.

© 2015 Pearson Education, Inc., Upper Saddle River, NJ. All rights reserved. This publication is protected by Copyright and written permission should be obtained from the publisher prior to any prohibited reproduction, storage in a retrieval system, or transmission in any form or by any means, electronic, mechanical, photocopying, recording, or likewise. For information regarding permission(s), write to: Rights and Permissions Department, Pearson Education, Inc., Upper Saddle River, NJ 07458.

```
% Problem 2.9
clear all, close all

% data
m = 1500;
b = 70;
k = [ 100 500 1000 5000 ];

% Overlay the step response
hold on
t=0:0.2:50;
for i=1:length(k)
    K=k(i);
    num =K/m;
    den = [1  b/m+K/m];
    sys=tf(num,den);
    y = step(sys,t);
    plot(t,y)
end
    hold off
```

© 2015 Pearson Education, Inc., Upper Saddle River, NJ. All rights reserved. This publication is protected by Copyright and written permission should be obtained from the publisher prior to any prohibited reproduction, storage in a retrieval system, or transmission in any form or by any means, electronic, mechanical, photocopying, recording, or likewise. For information regarding permission(s), write to: Rights and Permissions Department, Pearson Education, Inc., Upper Saddle River, NJ 07458.

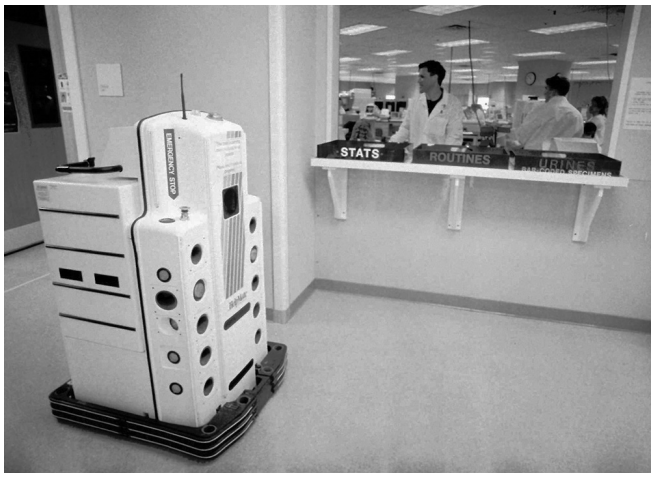


Figure 2.45: Robot for delivery of hospital supplies *Source: AP Images*

10. Determine the dynamic equations for lateral motion of the robot in Fig. 2.45. Assume it has 3 wheels with the front a single, steerable wheel where you have direct control of the rate of change of the steering angle, $U_{steer}$, with geometry as shown in Fig. 2.46. Assume the robot is going in approximately a straight line and its angular deviation from that straight line is very small Also assume that the robot is traveling at a constant speed, $V_o$. The dynamic equations relating the lateral velocity of the center of the robot as a result of commands in $U_{steer}$ is desired. .

**Solution:**

This is primarily a problem in kinematics. First, we know that the control input, $U_{steer}$, is the time rate of change of the steering wheel angle, so

$$\dot{\theta}_s = U_{steer}$$

When $\theta_s$ is nonzero, the cart will be turning, so that its orientation wrt the x axis will change at the rate

$$\dot{\Psi} = \frac{V_o \theta_s}{L}.$$

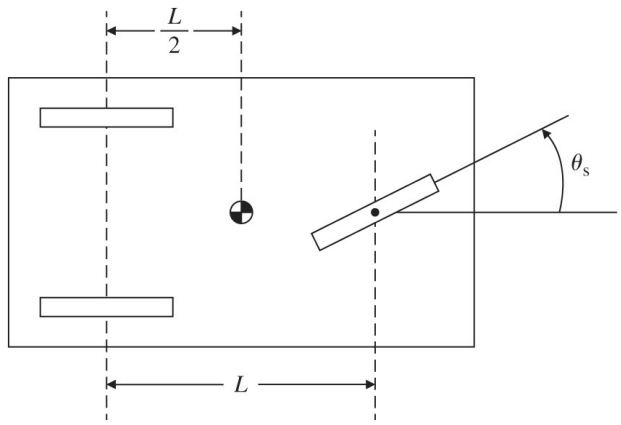

Figure 2.46: Model for robot motion

as shown by the diagram below.

© 2015 Pearson Education, Inc., Upper Saddle River, NJ. All rights reserved. This publication is protected by Copyright and written permission should be obtained from the publisher prior to any prohibited reproduction, storage in a retrieval system, or transmission in any form or by any means, electronic, mechanical, photocopying, recording, or likewise. For information regarding permission(s), write to: Rights and Permissions Department, Pearson Education, Inc., Upper Saddle River, NJ 07458.

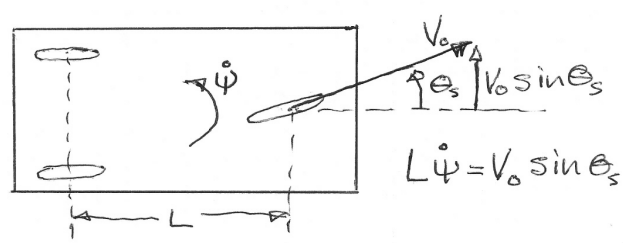


Diagram showing turning rate due to $\theta_s$

The actual change in the carts lateral position will then be proportional to $\Psi$ according to

$$\dot{y} = V_o \Psi$$

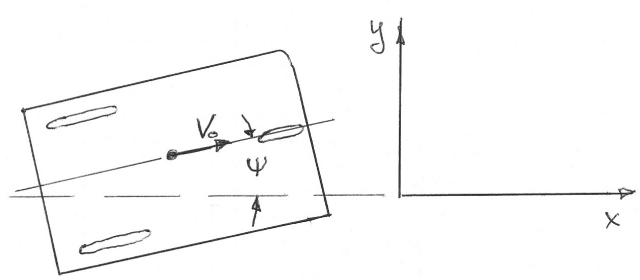

as shown below.

© 2015 Pearson Education, Inc., Upper Saddle River, NJ. All rights reserved. This publication is protected by Copyright and written permission should be obtained from the publisher prior to any prohibited reproduction, storage in a retrieval system, or transmission in any form or by any means, electronic, mechanical, photocopying, recording, or likewise. For information regarding permission(s), write to: Rights and Permissions Department, Pearson Education, Inc., Upper Saddle River, NJ 07458.

Lateral motion as a function of $\Psi$

These linear equations will hold providing $\Psi$ and $\theta_s$ stay small enough that $\sin\Psi \simeq \Psi$, and $\sin\theta_s \simeq \theta_s$.Combining them all, we obtain,

$$\dddot{y} = \frac{V_o^2}{L} U_{steer}$$

Note that no dynamics come into play here. It was assumed that the velocity is constant and the front wheel angle time rate of change is directly commanded. Therefore, there was no need to invoke Eqs (2.1) or (2.14). As you will see in future chapters, feedback control of such a system with a triple integration is tricky and needs significant damping in the feedback path to achieve stability.

# Problems and Solutions for Section 2.2

11.

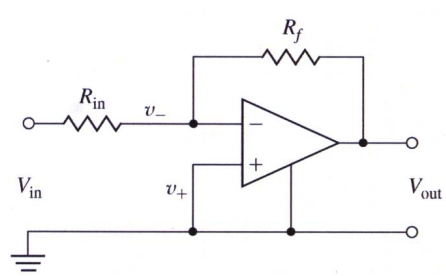

Figure 2.47: Circuit for Problem 11.

A first step toward a realistic model of an op amp is given by the equations below and shown in Fig. 2.47.

$$\begin{aligned} V_{out} &= \frac{10^7}{s+1}[V_+ - V_-] \\ i_+ &= i_- = 0 \end{aligned}$$

Find the transfer function of the simple amplification circuit shown using this model.

**Solution:**

As $i_- = 0$,

© 2015 Pearson Education, Inc., Upper Saddle River, NJ. All rights reserved. This publication is protected by Copyright and written permission should be obtained from the publisher prior to any prohibited reproduction, storage in a retrieval system, or transmission in any form or by any means, electronic, mechanical, photocopying, recording, or likewise. For information regarding permission(s), write to: Rights and Permissions Department, Pearson Education, Inc., Upper Saddle River, NJ 07458.

Figure 2.48: Circuit for Problem 12.

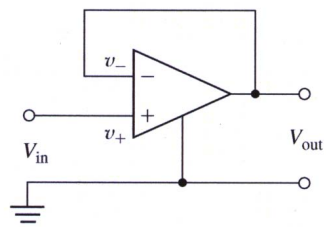


(a)

$$\frac{V_{in} - V_-}{R_{in}} = \frac{V_- - V_{out}}{R_f}$$

$$V_- = \frac{R_f}{R_{in} + R_f} V_{in} + \frac{R_{in}}{R_{in} + R_f} V_{out}$$

$$\begin{aligned} V_{out} &= \frac{10^7}{s+1}[V_+ - V_-] \\ &= \frac{10^7}{s+1}\left(V_+ - \frac{R_f}{R_{in} + R_f} V_{in} - \frac{R_{in}}{R_{in} + R_f} V_{out}\right) \\ &= -\frac{10^7}{s+1}\left(\frac{R_f}{R_{in} + R_f} V_{in} + \frac{R_{in}}{R_{in} + R_f} V_{out}\right) \end{aligned}$$

$$\frac{V_{out}}{V_{in}} = \frac{-10^7 \frac{R_f}{R_{in}+R_f}}{s + 1 + 10^7 \frac{R_{in}}{R_{in}+R_f}}$$

12. Show that the op amp connection shown in Fig. 2.48 results in $V_o = V_{in}$ if the op amp is ideal. Give the transfer function if the op amp has the non-ideal transfer function of Problem 2.11.

**Solution:**

Ideal case:

$$\begin{aligned} V_{in} &= V_+ \\ V_+ &= V_- \\ V_- &= V_{out} \end{aligned}$$

Non-ideal case:

© 2015 Pearson Education, Inc., Upper Saddle River, NJ. All rights reserved. This publication is protected by Copyright and written permission should be obtained from the publisher prior to any prohibited reproduction, storage in a retrieval system, or transmission in any form or by any means, electronic, mechanical, photocopying, recording, or likewise. For information regarding permission(s), write to: Rights and Permissions Department, Pearson Education, Inc., Upper Saddle River, NJ 07458.

$$V_{in} = V_+, V_- = V_{out}$$

but,

$$V_+ \neq V_-$$

instead,

$$\begin{aligned} V_{out} &= \frac{10^7}{s+1}[V_+ - V_-] \\ &= \frac{10^7}{s+1}[V_{in} - V_{out}] \end{aligned}$$

so,

$$\frac{V_{out}}{V_{in}} = \frac{\frac{10^7}{s+1}}{1+\frac{10^7}{s+1}} = \frac{10^7}{s+1+10^7} \cong \frac{10^7}{s+10^7}$$

13.

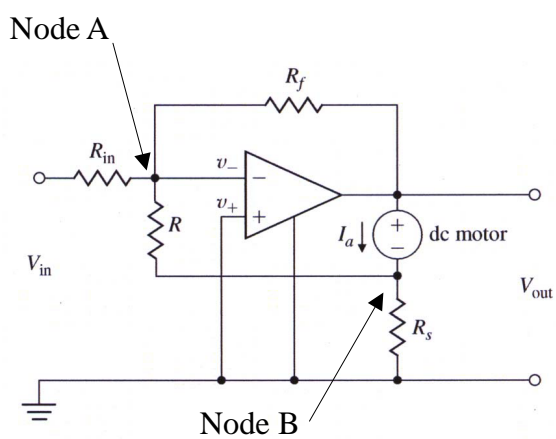

Figure 2.49: Op Amp circuit for Problem 13 with nodes marked.

**Solution:**

A common connection for a motor power amplifier is shown in Fig. 2.49. The idea is to have the motor current follow the input voltage and the connection is called a current amplifier. Assume that the sense resistor, $R_s$ is very small compared with the feedback resistor, $R$ and find the transfer function from $V_{in}$ to $I_a$. Also show the transfer function when $R_f = \infty$.

© 2015 Pearson Education, Inc., Upper Saddle River, NJ. All rights reserved. This publication is protected by Copyright and written permission should be obtained from the publisher prior to any prohibited reproduction, storage in a retrieval system, or transmission in any form or by any means, electronic, mechanical, photocopying, recording, or likewise. For information regarding permission(s), write to: Rights and Permissions Department, Pearson Education, Inc., Upper Saddle River, NJ 07458.

At node A,

$$\frac{V_{in}-0}{R_{in}}+\frac{V_{out}-0}{R_f}+\frac{V_B-0}{R}=0 \tag{93}$$

At node B, with $R_s \ll R$

$$\begin{aligned} I_a+\frac{0-V_B}{R}+\frac{0-V_B}{R_s} &= 0 \qquad (94)\\ V_B &= \frac{RR_s}{R+R_s}I_a \\ V_B &\approx R_sI_a \end{aligned}$$

The dynamics of the motor is modeled with negligible inductance as

$$\begin{aligned} J_m\ddot{\theta}_m+b\dot{\theta}_m &= K_tI_a \qquad (95)\\ J_ms\Omega+b\Omega &= K_tI_a \end{aligned}$$

At the output, from Eq. 94. Eq. 95 and the motor equation $V_a = I_aR_a + K_es\Omega$

$$\begin{aligned} V_o &= I_aR_s+V_a \\ &= I_aR_s+I_aR_a+K_e\frac{K_tI_a}{J_ms+b} \end{aligned}$$

Substituting this into Eq.93

$$\frac{V_{in}}{R_{in}}+\frac{1}{R_f}\left[I_aR_s+I_aR_a+K_e\frac{K_tI_a}{J_ms+b}\right]+\frac{I_aR_s}{R}=0$$

This expression shows that, in the steady state when $s \to 0$, the current is proportional to the input voltage.

If fact, the current amplifier normally has no feedback from the output voltage, in which case $R_f \to \infty$ and we have simply

$$\frac{I_a}{V_{in}}=-\frac{R}{R_{in}R_s}$$

14.

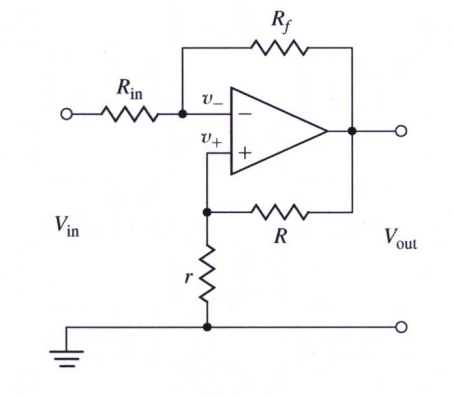

Figure 2.50: Op Amp circuit for Problem 14.

An op amp connection with feedback to both the negative and the positive terminals is shown in Fig 2.50. If the op amp has the non-ideal transfer function given in Problem 11, give the maximum value possible for the positive feedback ratio, $P=\dfrac{r}{r+R}$ in terms of the negative feedback ratio,$N=\dfrac{R_{in}}{R_{in}+R_f}$ for the circuit to remain stable.

**Solution:**

$$\begin{aligned} \frac{V_{in}-V_-}{R_{in}}+\frac{V_{out}-V_-}{R_f} &= 0 \\ \frac{V_{out}-V_+}{R}+\frac{0-V_+}{r} &= 0 \end{aligned}$$

© 2015 Pearson Education, Inc., Upper Saddle River, NJ. All rights reserved. This publication is protected by Copyright and written permission should be obtained from the publisher prior to any prohibited reproduction, storage in a retrieval system, or transmission in any form or by any means, electronic, mechanical, photocopying, recording, or likewise. For information regarding permission(s), write to: Rights and Permissions Department, Pearson Education, Inc., Upper Saddle River, NJ 07458.

$$
\begin{aligned}
V_- &= \frac{R_f}{R_{in}+R_f}V_{in} + \frac{R_{in}}{R_{in}+R_f}V_{out} \\
&= (1-N)\,V_{in} + NV_{out} \\
V_+ &= \frac{r}{r+R}V_{out} = PV_{out}
\end{aligned}
$$

$$
\begin{aligned}
V_{out} &= \frac{10^7}{s+1}[V_+ - V_-] \\
&= \frac{10^7}{s+1}\left[PV_{out} - (1-N)\,V_{in} - NV_{out}\right]
\end{aligned}
$$

$$
\begin{aligned}
\frac{V_{out}}{V_{in}} &= \frac{\dfrac{10^7}{s+1}(1-N)}{\dfrac{10^7}{s+1}P - \dfrac{10^7}{s+1}N - 1} \\
&= \frac{10^7\,(1-N)}{10^7P - 10^7N - (s+1)} \\
&= \frac{-10^7\,(1-N)}{s+1-10^7P+10^7N}
\end{aligned}
$$

$$
\begin{aligned}
0 &< 1 - 10^7P + 10^7N \\
P &< N + 10^{-7}
\end{aligned}
$$

© 2015 Pearson Education, Inc., Upper Saddle River, NJ. All rights reserved. This publication is protected by Copyright and written permission should be obtained from the publisher prior to any prohibited reproduction, storage in a retrieval system, or transmission in any form or by any means, electronic, mechanical, photocopying, recording, or likewise. For information regarding permission(s), write to: Rights and Permissions Department, Pearson Education, Inc., Upper Saddle River, NJ 07458.

15. Write the dynamic equations and find the transfer functions for the circuits shown in Fig. 2.51.

    (a) passive lead circuit
    (b) active lead circuit
    (c) active lag circuit.
    (d) passive notch circuit

**Solution:**

(a) Passive lead circuit
With the node at y+, summing currents into that node, we get

$$\frac{V_u - V_y}{R_1} + C\frac{d}{dt}(V_u - V_y) - \frac{V_y}{R_2} = 0 \tag{96}$$

rearranging a bit,

$$C\dot{V}_y + \left(\frac{1}{R_1} + \frac{1}{R_2}\right)V_y = C\dot{V}_u + \frac{1}{R_1}V_u$$

and, taking the Laplace Transform, we get

$$\frac{V_y(s)}{V_u(s)} = \frac{Cs + \frac{1}{R_1}}{Cs + \left(\frac{1}{R_1} + \frac{1}{R_2}\right)}$$

(b)

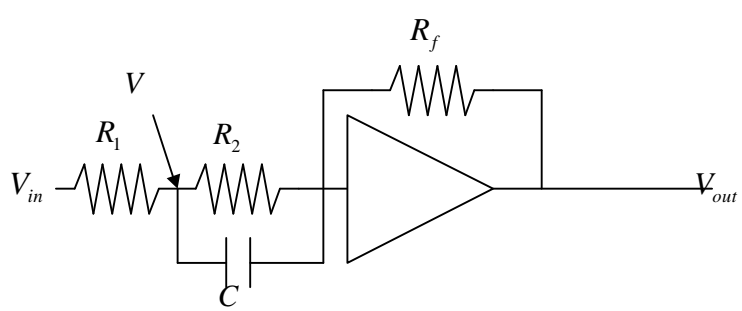

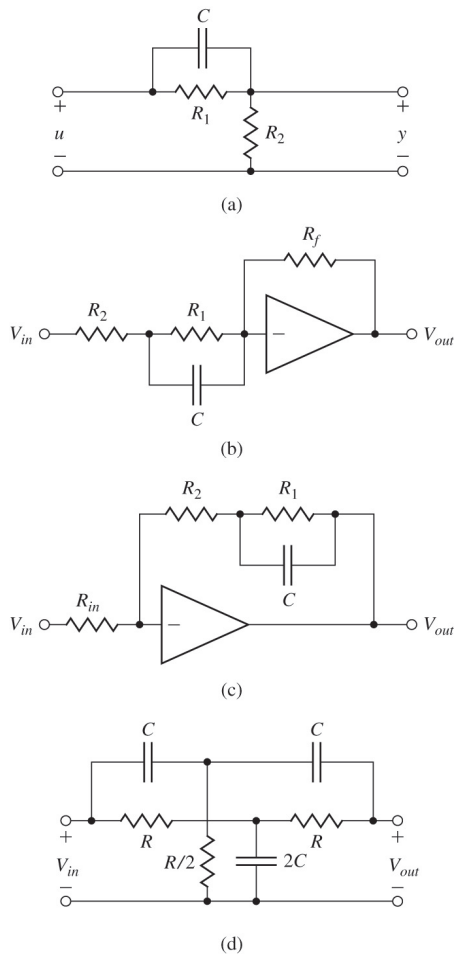

Figure 2.51: (a) Passive lead, (b) active lead, (c) active lag, (d) passive notch circuits

Active lead circuit

Active lead circuit with node marked

$$\frac{V_{in} - V}{R_2} + \frac{0 - V}{R_1} + C\frac{d}{dt}(0 - V) = 0 \tag{97}$$

$$\frac{V_{in} - V}{R_2} = \frac{0 - V_{out}}{R_f} \tag{98}$$

© 2015 Pearson Education, Inc., Upper Saddle River, NJ. All rights reserved. This publication is protected by Copyright and written permission should be obtained from the publisher prior to any prohibited reproduction, storage in a retrieval system, or transmission in any form or by any means, electronic, mechanical, photocopying, recording, or likewise. For information regarding permission(s), write to: Rights and Permissions Department, Pearson Education, Inc., Upper Saddle River, NJ 07458.

© 2015 Pearson Education, Inc., Upper Saddle River, NJ. All rights reserved. This publication is protected by Copyright and written permission should be obtained from the publisher prior to any prohibited reproduction, storage in a retrieval system, or transmission in any form or by any means, electronic, mechanical, photocopying, recording, or likewise. For information regarding permission(s), write to: Rights and Permissions Department, Pearson Education, Inc., Upper Saddle River, NJ 07458.

We need to eliminate $V$. From Eq. 98,

$$V = V_{in} + \frac{R_2}{R_f} V_{out}$$

Substitute $V$'s in Eq. 97.

$$\frac{1}{R_2}\left(V_{in} - V_{in} - \frac{R_2}{R_f}V_{out}\right) - \frac{1}{R_1}\left(V_{in} + \frac{R_2}{R_f}V_{out}\right) - C\left(\dot{V}_{in} + \frac{R_2}{R_f}\dot{V}_{out}\right) = 0$$

$$\frac{1}{R_1}V_{in} + C\dot{V}_{in} = -\frac{1}{R_f}\left[\left(1 + \frac{R_2}{R_1}\right)V_{out} + R_2 C\dot{V}_{out}\right]$$

Laplace Transform

$$\begin{aligned}\frac{V_{out}}{V_{in}} &= \frac{Cs + \frac{1}{R_1}}{-\frac{1}{R_f}\left(R_2 Cs + 1 + \frac{R_2}{R_1}\right)} \\ &= -\frac{R_f}{R_2}\frac{s + \frac{1}{R_1 C}}{s + \frac{1}{R_1 C} + \frac{1}{R_2 C}}\end{aligned}$$

We can see that the pole is at the left side of the zero, which means a lead compensator.

(c)

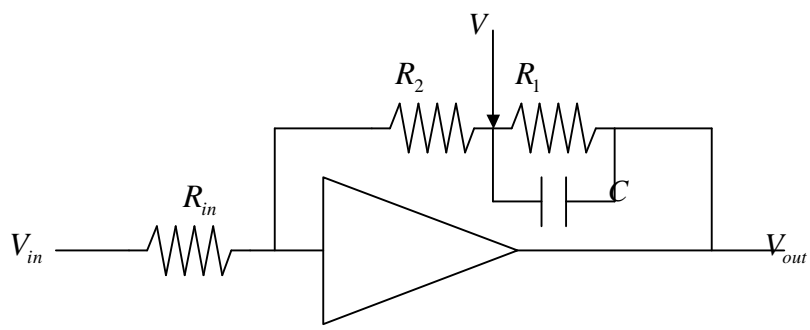

active lag circuit

Active lag circuit with node marked

$$\frac{V_{in} - 0}{R_{in}} = \frac{0 - V}{R_2} = \frac{V - V_{out}}{R_1} + C\frac{d}{dt}(V - V_{out})$$

$$V = -\frac{R_2}{R_{in}}V_{in}$$

© 2015 Pearson Education, Inc., Upper Saddle River, NJ. All rights reserved. This publication is protected by Copyright and written permission should be obtained from the publisher prior to any prohibited reproduction, storage in a retrieval system, or transmission in any form or by any means, electronic, mechanical, photocopying, recording, or likewise. For information regarding permission(s), write to: Rights and Permissions Department, Pearson Education, Inc., Upper Saddle River, NJ 07458.

$$\begin{aligned}\frac{V_{in}}{R_{in}} &= \frac{-\frac{R_2}{R_{in}}V_{in} - V_{out}}{R_1} + C\frac{d}{dt}\left(-\frac{R_2}{R_{in}}V_{in} - V_{out}\right) \\ &= \frac{1}{R_1}\left(-\frac{R_2}{R_{in}}V_{in} - V_{out}\right) + C\left(-\frac{R_2}{R_{in}}\dot{V}_{in} - \dot{V}_{out}\right)\end{aligned}$$

$$\frac{1}{R_{in}}\left(1 + \frac{R_2}{R_1}\right)V_{in} + \frac{1}{R_{in}}R_2C\dot{V}_{in} = -\frac{1}{R_1}V_{out} - C\dot{V}_{out}$$

$$\begin{aligned}\frac{V_{out}}{V_{in}} &= -\frac{R_1}{R_{in}}\frac{R_2Cs + 1 + \frac{R_2}{R_1}}{R_1Cs + 1} \\ &= -\frac{R_2}{R_{in}}\frac{s + \frac{1}{R_2C} + \frac{1}{R_1C}}{s + \frac{1}{R_1C}}\end{aligned}$$

We can see that the pole is at the right side of the zero, which means a lag compensator.

(d)

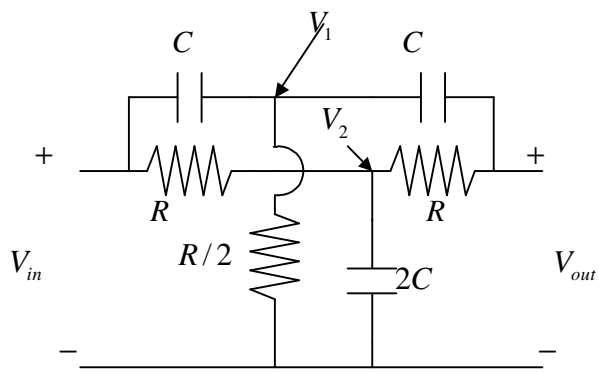

notch circuit

Passive notch filter with nodes marked

$$\begin{aligned}C\frac{d}{dt}(V_{in} - V_1) + \frac{0 - V_1}{R/2} + C\frac{d}{dt}(V_{out} - V_1) &= 0 \\ \frac{V_{in} - V_2}{R} + 2C\frac{d}{dt}(0 - V_2) + \frac{V_{out} - V_2}{R} &= 0 \\ C\frac{d}{dt}(V_1 - V_{out}) + \frac{V_2 - V_{out}}{R} &= 0\end{aligned}$$

We need to eliminat $V_1, V_2$ from three equations and find the relation between $V_{in}$ and $V_{out}$

$$\begin{aligned}V_1 &= \frac{Cs}{2\left(Cs + \frac{1}{R}\right)}(V_{in} + V_{out}) \\ V_2 &= \frac{\frac{1}{R}}{2\left(Cs + \frac{1}{R}\right)}(V_{in} + V_{out})\end{aligned}$$

© 2015 Pearson Education, Inc., Upper Saddle River, NJ. All rights reserved. This publication is protected by Copyright and written permission should be obtained from the publisher prior to any prohibited reproduction, storage in a retrieval system, or transmission in any form or by any means, electronic, mechanical, photocopying, recording, or likewise. For information regarding permission(s), write to: Rights and Permissions Department, Pearson Education, Inc., Upper Saddle River, NJ 07458.

$$
\begin{aligned}
& CsV_1 - CsV_{out} + \frac{1}{R}V_2 - \frac{1}{R}V_{out} \\
= \; & Cs\frac{Cs}{2\left(Cs+\frac{1}{R}\right)}\left(V_{in}+V_{out}\right) + \frac{1}{R}\frac{\frac{1}{R}}{2\left(Cs+\frac{1}{R}\right)}\left(V_{in}+V_{out}\right) - \left(Cs+\frac{1}{R}\right)V_{out} \\
= \; & 0
\end{aligned}
$$

$$
\begin{aligned}
\frac{C^2s^2+\frac{1}{R^2}}{2\left(Cs+\frac{1}{R}\right)}V_{in} &= \left[\left(Cs+\frac{1}{R}\right) - \frac{C^2s^2+\frac{1}{R^2}}{2\left(Cs+\frac{1}{R}\right)}\right]V_{out} \\
\frac{V_{out}}{V_{in}} &= \frac{\frac{C^2s^2+\frac{1}{R^2}}{2\left(Cs+\frac{1}{R}\right)}}{\left(Cs+\frac{1}{R}\right) - \frac{C^2s^2+\frac{1}{R^2}}{2\left(Cs+\frac{1}{R}\right)}} \\
&= \frac{\left(C^2s^2+\frac{1}{R^2}\right)}{2\left(Cs+\frac{1}{R}\right)^2 - \left(C^2s^2+\frac{1}{R^2}\right)} \\
&= \frac{C^2\left(s^2+\frac{1}{R^2C^2}\right)}{C^2s^2+4\frac{Cs}{R}+\frac{1}{R^2}} \\
&= \frac{s^2+\frac{1}{R^2C^2}}{s^2+\frac{4}{RC}s+\frac{1}{R^2C^2}}
\end{aligned}
$$

16. The very flexible circuit shown in Fig. 2.52 is called a biquad because its transfer function can be made to be the ratio of two second-order or quadratic polynomials. By selecting different values for $R_a$, $R_b$, $R_c$, and $R_d$ the circuit can realise a low-pass, band-pass, high-pass, or band-reject (notch) filter.

    (a)

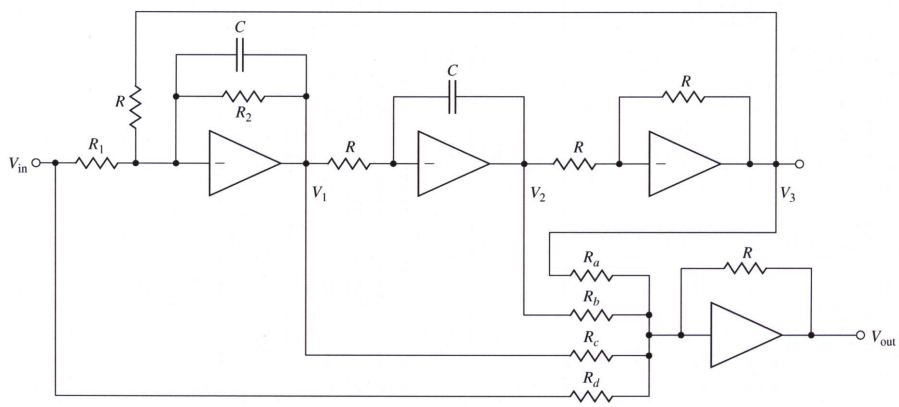

Figure 2.52: Op-amp biquad

Show that if $R_a = R,$ and $R_b = R_c = R_d = \infty$, the transfer function from $V_{in}$ to $V_{out}$ can be written as the low-pass filter

$$
\frac{V_{out}}{V_{in}} = \frac{A}{\frac{s^2}{\omega_n^2} + 2\zeta\frac{s}{\omega_n} + 1} \tag{99}
$$

where

$$
\begin{aligned}
A &= \frac{R}{R_1} \\
\omega_n &= \frac{1}{RC} \\
\zeta &= \frac{R}{2R_2}
\end{aligned}
$$

© 2015 Pearson Education, Inc., Upper Saddle River, NJ. All rights reserved. This publication is protected by Copyright and written permission should be obtained from the publisher prior to any prohibited reproduction, storage in a retrieval system, or transmission in any form or by any means, electronic, mechanical, photocopying, recording, or likewise. For information regarding permission(s), write to: Rights and Permissions Department, Pearson Education, Inc., Upper Saddle River, NJ 07458.

(b) Using the MATLAB comand `step` compute and plot on the same graph the step responses for the biquad of Fig. 2.52 for $A = 2$, $\omega_n = 2$, and $\zeta = 0.1, \quad 0.5$, and 1.0.

**Solution:**

Before going in to the specific problem, let's find the general form of the transfer function for the circuit.

$$\begin{aligned}
\frac{V_{in}}{R_1} + \frac{V_3}{R} &= -\left(\frac{V_1}{R_2} + C\dot{V}_1\right) \\
\frac{V_1}{R} &= -C\dot{V}_2 \\
V_3 &= -V_2 \\
\frac{V_3}{R_a} + \frac{V_2}{R_b} + \frac{V_1}{R_c} + \frac{V_{in}}{R_d} &= -\frac{V_{out}}{R}
\end{aligned}$$

There are a couple of methods to find the transfer function from $V_{in}$ to $V_{out}$ with set of equations but for this problem, we will directly solve for the values we want along with the Laplace Transform.

From the first three equations, slove for $V_{1,}V_2$.

$$\begin{aligned}
\frac{V_{in}}{R_1} + \frac{V_3}{R} &= -\left(\frac{1}{R_2} + Cs\right)V_1 \\
\frac{V_1}{R} &= -CsV_2 \\
V_3 &= -V_2
\end{aligned}$$

© 2015 Pearson Education, Inc., Upper Saddle River, NJ. All rights reserved. This publication is protected by Copyright and written permission should be obtained from the publisher prior to any prohibited reproduction, storage in a retrieval system, or transmission in any form or by any means, electronic, mechanical, photocopying, recording, or likewise. For information regarding permission(s), write to: Rights and Permissions Department, Pearson Education, Inc., Upper Saddle River, NJ 07458.

$$\begin{aligned}\left(\frac{1}{R_2}+Cs\right)V_1-\frac{1}{R}V_2 &= -\frac{1}{R_1}V_{in}\\ \frac{1}{R}V_1+CsV_2 &= 0\end{aligned}$$

$$\begin{bmatrix} \frac{1}{R_2}+Cs & -\frac{1}{R} \\ \frac{1}{R} & Cs \end{bmatrix}\begin{bmatrix} V_1 \\ V_2 \end{bmatrix}=\begin{bmatrix} -\frac{1}{R_1}V_{in} \\ 0 \end{bmatrix}$$

$$\begin{aligned}\begin{bmatrix} V_1 \\ V_2 \end{bmatrix} &= \frac{1}{\left(\frac{1}{R_2}+Cs\right)Cs+\frac{1}{R^2}}\begin{bmatrix} Cs & \frac{1}{R} \\ -\frac{1}{R} & \frac{1}{R_2}+Cs \end{bmatrix}\begin{bmatrix} -\frac{1}{R_1}V_{in} \\ 0 \end{bmatrix}\\ &= \frac{1}{C^2s^2+\frac{C}{R_2}s+\frac{1}{R^2}}\begin{bmatrix} -\frac{C}{R_1}sV_{in} \\ \frac{1}{RR_1}V_{in} \end{bmatrix}\end{aligned}$$

Plug in $V_1$, $V_2$ and $V_3$ to the fourth equation.

$$\begin{aligned}&\frac{V_3}{R_a}+\frac{V_2}{R_b}+\frac{V_1}{R_c}+\frac{V_{in}}{R_d}\\ =\ &\left(-\frac{1}{R_a}+\frac{1}{R_b}\right)V_2+\frac{1}{R_c}V_1+\frac{1}{R_d}V_{in}\\ =\ &\left(-\frac{1}{R_a}+\frac{1}{R_b}\right)\frac{\frac{1}{RR_1}}{C^2s^2+\frac{C}{R_2}s+\frac{1}{R^2}}V_{in}+\frac{1}{R_c}\frac{-\frac{C}{R_1}s}{C^2s^2+\frac{C}{R_2}s+\frac{1}{R^2}}V_{in}+\frac{1}{R_d}V_{in}\\ =\ &\left[\left(-\frac{1}{R_a}+\frac{1}{R_b}\right)\frac{\frac{1}{RR_1}}{C^2s^2+\frac{C}{R_2}s+\frac{1}{R^2}}+\frac{1}{R_c}\frac{-\frac{C}{R_1}s}{C^2s^2+\frac{C}{R_2}s+\frac{1}{R^2}}+\frac{1}{R_d}\right]V_{in}\\ =\ &-\frac{V_{out}}{R}\end{aligned}$$

Finally,

$$\begin{aligned}\frac{V_{out}}{V_{in}} &= -R\left[\left(-\frac{1}{R_a}+\frac{1}{R_b}\right)\frac{\frac{1}{RR_1}}{C^2s^2+\frac{C}{R_2}s+\frac{1}{R^2}}+\frac{1}{R_c}\frac{-\frac{C}{R_1}s}{C^2s^2+\frac{C}{R_2}s+\frac{1}{R^2}}+\frac{1}{R_d}\right]\\ &= -R\frac{\left(-\frac{1}{R_a}+\frac{1}{R_b}\right)\frac{1}{RR_1}-\frac{1}{R_c}\frac{C}{R_1}s+\frac{1}{R_d}\left(C^2s^2+\frac{C}{R_2}s+\frac{1}{R^2}\right)}{C^2s^2+\frac{C}{R_2}s+\frac{1}{R^2}}\\ &= -\frac{R}{C^2}\frac{\frac{C^2}{R_d}s^2+\left(\frac{1}{R_d}\frac{C}{R_2}-\frac{1}{R_c}\frac{C}{R_1}\right)s+\left(\frac{1}{R_b}-\frac{1}{R_a}\right)\frac{1}{RR_1}+\frac{1}{R_d}\frac{1}{R^2}}{s^2+\frac{1}{R_2C}s+\frac{1}{(RC)^2}}\end{aligned}$$

© 2015 Pearson Education, Inc., Upper Saddle River, NJ. All rights reserved. This publication is protected by Copyright and written permission should be obtained from the publisher prior to any prohibited reproduction, storage in a retrieval system, or transmission in any form or by any means, electronic, mechanical, photocopying, recording, or likewise. For information regarding permission(s), write to: Rights and Permissions Department, Pearson Education, Inc., Upper Saddle River, NJ 07458.

(a) If $R_a = R$, and $R_b = R_c = R_d = \infty$,

$$\begin{aligned}
\frac{V_{out}}{V_{in}} &= -\frac{R}{C^2}\frac{\frac{C^2}{R_d}s^2 + \left(\frac{1}{R_d}\frac{C}{R_2} - \frac{1}{R_c}\frac{C}{R_1}\right)s + \left(\frac{1}{R_b} - \frac{1}{R_a}\right)\frac{1}{RR_1} + \frac{1}{R_d}\frac{1}{R^2}}{s^2 + \frac{1}{R_2C}s + \frac{1}{(RC)^2}} \\
&= -\frac{R}{C^2}\frac{-\frac{1}{R}\frac{1}{RR_1}}{s^2 + \frac{1}{R_2C}s + \frac{1}{(RC)^2}} = \frac{\frac{1}{RR_1C^2}}{s^2 + \frac{1}{R_2C}s + \frac{1}{(RC)^2}} \\
&= \frac{\frac{R}{R_1}}{(RC)^2 s^2 + \frac{R^2C}{R_2}s + 1}
\end{aligned}$$

So,

$$\begin{aligned}
\frac{R}{R_1} &= A \\
(RC)^2 &= \frac{1}{\omega_n^2} \\
2\frac{\zeta}{\omega_n} &= \frac{R^2C}{R_2}
\end{aligned}$$

$$\begin{aligned}
\omega_n &= \frac{1}{RC} \\
\zeta &= \frac{\omega_n}{2}\frac{R^2C}{R_2} = \frac{1}{2RC}\frac{R^2C}{R_2} = \frac{R}{2R_2}
\end{aligned}$$

(b)

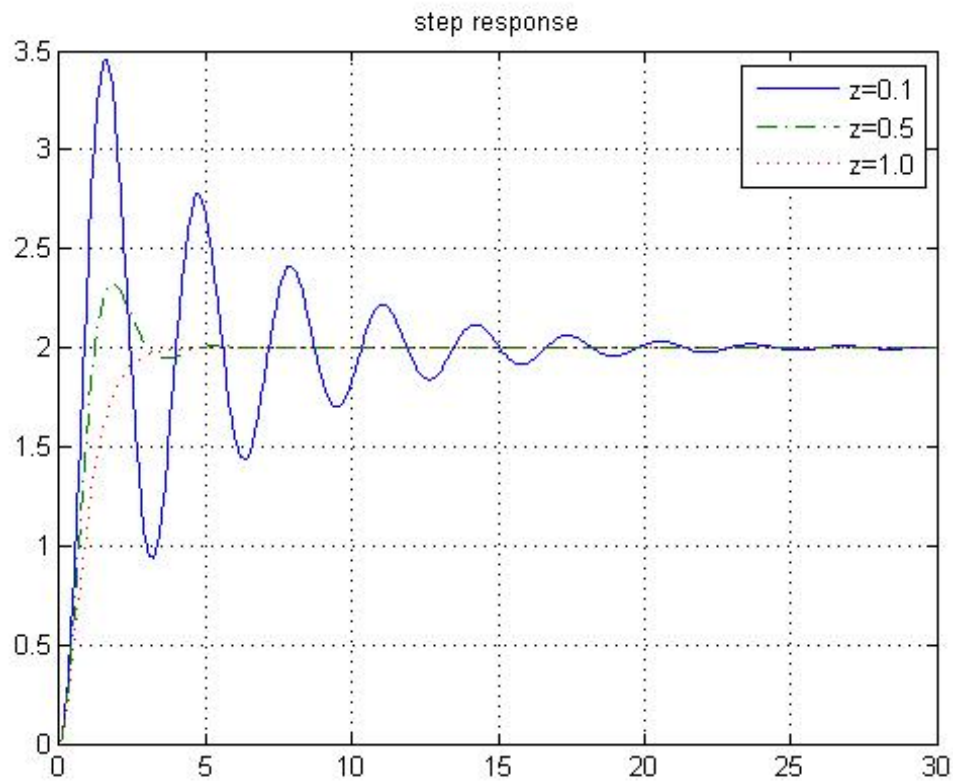

Step response using MatLab

© 2015 Pearson Education, Inc., Upper Saddle River, NJ. All rights reserved. This publication is protected by Copyright and written permission should be obtained from the publisher prior to any prohibited reproduction, storage in a retrieval system, or transmission in any form or by any means, electronic, mechanical, photocopying, recording, or likewise. For information regarding permission(s), write to: Rights and Permissions Department, Pearson Education, Inc., Upper Saddle River, NJ 07458.

Step responses

```
% Problem 2.16
A = 2;
wn = 2;
z = [ 0.1 0.5 1.0 ];

hold on
for i = 1:3
    num = [ A ];
    den = [ 1/wn^2 2*z(i)/wn 1 ]
    step( num, den )
end
hold off
```

17. Find the equations and transfer function for the biquad circuit of Fig. 2.52 if $R_a = R$, $R_d = R_1$ and $R_b = R_c = \infty$.

**Solution:**

© 2015 Pearson Education, Inc., Upper Saddle River, NJ. All rights reserved. This publication is protected by Copyright and written permission should be obtained from the publisher prior to any prohibited reproduction, storage in a retrieval system, or transmission in any form or by any means, electronic, mechanical, photocopying, recording, or likewise. For information regarding permission(s), write to: Rights and Permissions Department, Pearson Education, Inc., Upper Saddle River, NJ 07458.

$$
\begin{aligned}
\frac{V_{out}}{V_{in}} &= -\frac{R}{C^2}\frac{\frac{C^2}{R_d}s^2 + \left(\frac{1}{R_d}\frac{C}{R_2} - \frac{1}{R_c}\frac{C}{R_1}\right)s + \left(\frac{1}{R_b} - \frac{1}{R_a}\right)\frac{1}{RR_1} + \frac{1}{R_d}\frac{1}{R^2}}{s^2 + \frac{1}{R_2C}s + \frac{1}{(RC)^2}} \\
&= -\frac{R}{C^2}\frac{\frac{C^2}{R_1}s^2 + \left(\frac{1}{R_1}\frac{C}{R_2}\right)s + \left(-\frac{1}{R}\right)\frac{1}{RR_1} + \frac{1}{R_1}\frac{1}{R^2}}{s^2 + \frac{1}{R_2C}s + \frac{1}{(RC)^2}} \\
&= -\frac{R}{R_1}\frac{s^2 + \frac{1}{R_2C}s}{s^2 + \frac{1}{R_2C}s + \frac{1}{(RC)^2}}
\end{aligned}
$$

© 2015 Pearson Education, Inc., Upper Saddle River, NJ. All rights reserved. This publication is protected by Copyright and written permission should be obtained from the publisher prior to any prohibited reproduction, storage in a retrieval system, or transmission in any form or by any means, electronic, mechanical, photocopying, recording, or likewise. For information regarding permission(s), write to: Rights and Permissions Department, Pearson Education, Inc., Upper Saddle River, NJ 07458.

# Problems and Solutions for Section 2.3

18. The torque constant of a motor is the ratio of torque to current and is often given in ounce-inches per ampere. (ounce-inches have dimension force-distance where an ounce is 1/16 of a pound.) The electric constant of a motor is the ratio of back emf to speed and is often given in volts per 1000 rpm. In consistent units the two constants are the same for a given motor.

    (a) Show that the units ounce-inches per ampere are proportional to volts per 1000 rpm by reducing both to MKS (SI) units.

    (b) A certain motor has a back emf of 25 V at 1000 rpm. What is its torque constant in ounce-inches per ampere?

    (c) What is the torque constant of the motor of part (b) in newton-meters per ampere?

**Solution:**

Before going into the problem, let's review the units.

- Some remarks on non SI units.
  - Ounce

    $$1\text{oz} = 2.835 \times 10^{-2}\,\text{kg}$$

    Actuall, the ounce is a unit of mass, but like pounds, it is commonly used as a unit of force. If we translate it as force,

    $$1\text{oz(f)} = 2.835 \times 10^{-2}\ \text{kgf} = 2.835 \times 10^{-2} \times 9.81\,\text{N} = 0.2778\,\text{N}$$

  - Inch

    $$1\,\text{in} = 2.540 \times 10^{-2}\,\text{m}$$

  - RPM (Revolution per Minute)

    $$1\ \text{RPM} = \frac{2\pi\ \text{rad}}{60\ \text{s}} = \frac{\pi}{30}\ \text{rad/s}$$

- Relation between SI units
  - Voltage and Current

$$\begin{aligned} Volts \cdot Current(amps) &= Power = Energy(joules)/\sec \\ Volts &= \frac{Joules/\sec}{amps} = \frac{Newton - meters/\sec}{amps} \end{aligned}$$

© 2015 Pearson Education, Inc., Upper Saddle River, NJ. All rights reserved. This publication is protected by Copyright and written permission should be obtained from the publisher prior to any prohibited reproduction, storage in a retrieval system, or transmission in any form or by any means, electronic, mechanical, photocopying, recording, or likewise. For information regarding permission(s), write to: Rights and Permissions Department, Pearson Education, Inc., Upper Saddle River, NJ 07458.

(a) Relation between torque constant and electric constant.
Torque constant:

$$\frac{1 \text{ ounce} \times 1 \text{ inch}}{1 \text{ Ampere}} = \frac{0.2778\,\text{N} \times 2.540 \times 10^{-2}\,\text{m}}{1\,\text{A}} = 7.056\times10^{-3}\,\text{N m/ A}$$

Electric constant:

$$\frac{1\,\text{V}}{1000 \text{ RPM}} = \frac{1\,\text{J/(A sec)}}{1000 \times \frac{\pi}{30} \text{ rad/ s}} = 9.549 \times 10^{-3}\,\text{N m/ A}$$

So,

$$\begin{aligned} 1 \text{ oz in/ A} &= \frac{7.056 \times 10^{-3}}{9.549 \times 10^{-3}}\,\text{V/1000 RPM} \\ &= (0.739)\ \text{V/1000 RPM} \end{aligned}$$

and the constant of proportionality $= (0.739)$.

(b)

$$25\,\text{V/1000 RPM} = 25 \times \frac{1}{0.739} \text{ oz in/ A} = 33.8 \text{ oz in/ A}$$

(c)

$$25\,\text{V/1000 RPM} = 25 \times 9.549 \times 10^{-3}\,\text{N m/ A} = 0.239\,\text{N m/ A}$$

19.

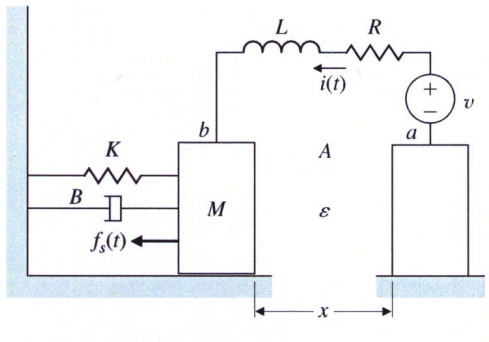

Figure 2.53: Simplified model for capacitor microphone

The electromechanical system shown in Fig. 2.53 represents a simplified model of a capacitor microphone. The system consists in part of a parallel plate capacitor connected into an electric circuit. Capacitor plate $a$ is rigidly fastened to the microphone frame. Sound waves pass through the mouthpiece and exert a force $f_s(t)$ on plate $b$, which has mass $M$ and is connected to the frame by a set of springs and dampers. The capacitance $C$ is a function of the distance $x$ between the plates, as follows:

$$C(x) = \frac{\varepsilon A}{x},$$

where

$\varepsilon =$ dielectric constant of the material between the plates,
$A =$ surface area of the plates.

The charge $q$ and the voltage $e$ across the plates are related by

$$q = C(x)e.$$

The electric field in turn produces the following force $f_e$ on the movable plate that opposes its motion:

$$f_e = \frac{q^2}{2\varepsilon A}$$

© 2015 Pearson Education, Inc., Upper Saddle River, NJ. All rights reserved. This publication is protected by Copyright and written permission should be obtained from the publisher prior to any prohibited reproduction, storage in a retrieval system, or transmission in any form or by any means, electronic, mechanical, photocopying, recording, or likewise. For information regarding permission(s), write to: Rights and Permissions Department, Pearson Education, Inc., Upper Saddle River, NJ 07458.

(a) Write differential equations that describe the operation of this system. (It is acceptable to leave in nonlinear form.)

(b) Can one get a linear model?

(c) What is the output of the system?

**Solution:**

(a)

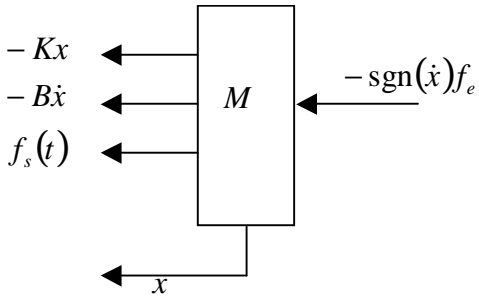

The free body diagram of the capacitor plate $b$

Free body diagram

So the equation of motion for the plate is

$$M\ddot{x} + B\dot{x} + Kx + f_e sgn\left(\dot{x}\right) = f_s\left(t\right).$$

The equation of motion for the circuit is

$$v = iR + L\frac{d}{dt}i + e$$

where $e$ is the voltage across the capacitor,

$$e = \frac{1}{C}\int i(t)dt$$

© 2015 Pearson Education, Inc., Upper Saddle River, NJ. All rights reserved. This publication is protected by Copyright and written permission should be obtained from the publisher prior to any prohibited reproduction, storage in a retrieval system, or transmission in any form or by any means, electronic, mechanical, photocopying, recording, or likewise. For information regarding permission(s), write to: Rights and Permissions Department, Pearson Education, Inc., Upper Saddle River, NJ 07458.

and where $C = \varepsilon A/x$, a variable. Because $i = \frac{d}{dt}q$ and $e = q/C$, we can rewrite the circuit equation as

$$v = R\dot{q} + L\ddot{q} + \frac{qx}{\varepsilon A}$$

In summary, we have these two, couptled, non-linear differential equation.

$$\begin{aligned} M\ddot{x} + b\dot{x} + kx + \operatorname{sgn}(\dot{x})\frac{q^2}{2\varepsilon A} &= f_s(t) \\ R\dot{q} + L\ddot{q} + \frac{qx}{\varepsilon A} &= v \end{aligned}$$

(b) The sgn function, $q^2$, and $qx$, terms make it impossible to determine a useful linearized version.

(c) The signal representing the voice input is the current, $i$, or $\dot{q}$.

20.

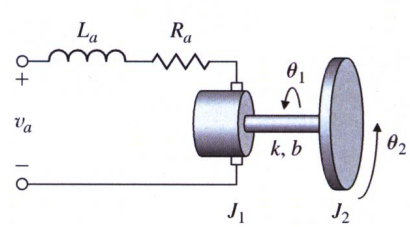

Figure 2.54: Motor with a flexible load

A very typical problem of electromechanical position control is an electric motor driving a load that has one dominant vibration mode. The problem arises in computer-disk-head control, reel-to-reel tape drives, and many other applications. A schematic diagram is sketched in Fig. 2.54. The motor has an electrical constant $K_e$, a torque constant $K_t$, an armature inductance $L_a$, and a resistance $R_a$. The rotor has an inertia $J_1$ and a viscous friction $B$. The load has an inertia $J_2$. The two inertias are connected by a shaft with a spring constant $k$ and an equivalent viscous damping $b$. Write the equations of motion.

(a)

**Solution:**

(a) Rotor:

$$J_1\ddot{\theta}_1 = -B\dot{\theta}_1 - b\left(\dot{\theta}_1 - \dot{\theta}_2\right) - k\left(\theta_1 - \theta_2\right) + T_m$$

© 2015 Pearson Education, Inc., Upper Saddle River, NJ. All rights reserved. This publication is protected by Copyright and written permission should be obtained from the publisher prior to any prohibited reproduction, storage in a retrieval system, or transmission in any form or by any means, electronic, mechanical, photocopying, recording, or likewise. For information regarding permission(s), write to: Rights and Permissions Department, Pearson Education, Inc., Upper Saddle River, NJ 07458.

Load:

$$J_2\ddot{\theta}_2 = -b\left(\dot{\theta}_2 - \dot{\theta}_1\right) - k\left(\theta_2 - \theta_1\right)$$

Circuit:

$$v_a - K_e\dot{\theta}_1 = L_a\frac{d}{dt}i_a + R_a i_a$$

Relation between the output torque and the armature current:

$$T_m = K_t i_a$$

© 2015 Pearson Education, Inc., Upper Saddle River, NJ. All rights reserved. This publication is protected by Copyright and written permission should be obtained from the publisher prior to any prohibited reproduction, storage in a retrieval system, or transmission in any form or by any means, electronic, mechanical, photocopying, recording, or likewise. For information regarding permission(s), write to: Rights and Permissions Department, Pearson Education, Inc., Upper Saddle River, NJ 07458.

21.

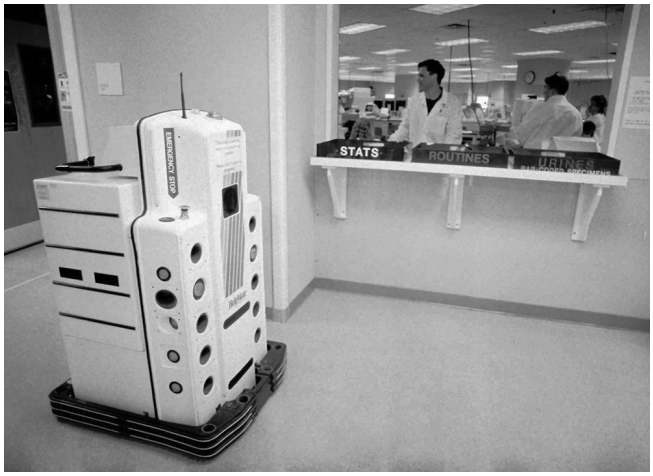

Fig. 2.45 Hospital robot

For the robot in Fig. 2.45, assume you have command of the torque on a servo motor that is connected to the drive wheels with gears that have a 2:1 ratio so that the torque on the wheels is increased by a factor of 2 over that delivered by the servo. Determine the dynamic equations relating the speed of the robot with respect to the torque command of the servo. Your equations will require certain quantities, e.g., mass of vehicle, inertia and radisus of the wheels, etc. Assume you have access to whatever you

need. .

(a) **Solution:** First, let's consider the problem for the case along the lines of the development in Section 2.3.3. That is, a system where the torque is applied by a motor on a gear that is simply accelerating an attached gear, like the picture in Fig. 2.35(b). This basically is assuming that the robot has no mass; but we'll come back to that. In order to multiply the torque by a factor of 2, the motor must have a gear that is half the size of the gear attached to the wheel, i.e., $n = 2$ in Eq. (2.78). For simplicity, let's also assume there is no damping on the motor shaft or the wheel shaft, so $b_1$ and $b_2$ are both $= 0$. If the wheel was not attached to the robot, Eq. (2.78) yields

$$(J_w + J_m n^2)\ddot{\theta}_w = nT_m$$

where $J_w =$ the inertia of the drive wheel, $J_m =$ motor inertia, $\ddot{\theta}_w =$ wheel angular acceleration, $n = 2$, and $T_m =$ commanded torque from the motor. However, the mass of the robot plus all it's wheels need to be taken into account, since the acceleration of the drive wheel is directly related to the acceleration of the robot and its other wheels provided there is no slippage. (And, hospital robots probably won't be burning rubber ). So that means we need to add the rotational inertia of the two other wheels and the inertia due to the translation

© 2015 Pearson Education, Inc., Upper Saddle River, NJ. All rights reserved. This publication is protected by Copyright and written permission should be obtained from the publisher prior to any prohibited reproduction, storage in a retrieval system, or transmission in any form or by any means, electronic, mechanical, photocopying, recording, or likewise. For information regarding permission(s), write to: Rights and Permissions Department, Pearson Education, Inc., Upper Saddle River, NJ 07458.

of the cart plus the center of mass of the 3 wheels. The acceleration of all these quantities are directly related through kinematics because of the nonslip assumption. Let's assume the other two wheels have the same radius as the drive wheel; therefore, their angular acceleration is also $\ddot{\theta}_w$ and we'll also assume they have the same inertia as the drive wheel. That means, if we neglect the translation inertia of the system, the equation becomes

$$(3J_w + J_m n^2)\ddot{\theta}_w = nT_m$$

When you apply a torque to a drive wheel, that torque partly provides an angular accelation of the wheel and the remainder is tranferred to the contact point as a friction force that accelerates the mass of the vehicle. That friction force is

$$f = m_{tot}a = m_{tot}r_w\ddot{\theta}_w$$

where $m_{tot}$ = the mass of the cart plus all three wheels. By looking at a FBD of the wheel, we see that the friction force acts as a torque ($= r_w f$) applied to the wheel; and, therefore, it is essentially another angular inertia term in the equation above. So the end result is:

$$\begin{aligned}(m_{tot}r_w^2 + 3J_w + J_m n^2)\ddot{\theta}_w &= nT_m \\ (m_{tot}r_w^2 + 3J_w + 4J_m)\ddot{\theta}_w &= 2T_m\end{aligned}$$

22.

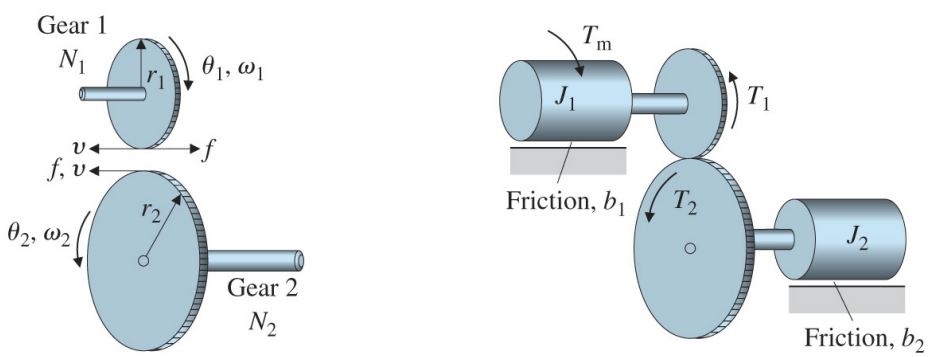

Using Fig. 2.35, derive the transfer function between the applied torque, $T_m$, and the output, $\theta_2$, for the case when there is a spring attached to the output load. That is, there is a torque applied to the output load, $T_s$, where $T_s = -K_s\theta_2$

(a) (b)

Fig. 2.35 (a) geometry definitions and forces on teeth (b) definitions for the dynamic analysis.

© 2015 Pearson Education, Inc., Upper Saddle River, NJ. All rights reserved. This publication is protected by Copyright and written permission should be obtained from the publisher prior to any prohibited reproduction, storage in a retrieval system, or transmission in any form or by any means, electronic, mechanical, photocopying, recording, or likewise. For information regarding permission(s), write to: Rights and Permissions Department, Pearson Education, Inc., Upper Saddle River, NJ 07458.

**Solution:** Equation (2.78), repeated, is

$$(J_2 + J_1 n^2)\ddot{\theta}_2 + (b_2 + b_1 n^2)\dot{\theta}_2 = nT_m$$

Since the spring is only applied to the second rotational mass, its torque only effects Eq. (2.77). Adding the spring torque to Eq. 2.77 yields

$$J_2\ddot{\theta}_2 + b_2\dot{\theta}_2 + K_s\theta_2 = T_2$$

and following the devleopment in the text on page 57, we see that the result is a revised version of Eq. (2.78), that is

$$(J_2 + J_1 n^2)\ddot{\theta}_2 + (b_2 + b_1 n^2)\dot{\theta}_2 + K_s\theta_2 = nT_m$$

# Problems and Solutions for Section 2.4

23.

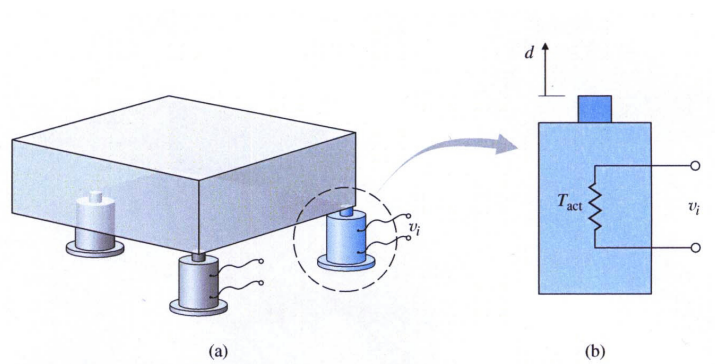

Fig. 2.57 (a) Precision table kept level by actuators; (b) side view of one actuator

A precision-table leveling scheme shown in Fig. 2.57 relies on thermal expansion of actuators under two corners to level the table by raising or lowering their respective corners. The parameters are:

$$\begin{aligned} T_{\text{act}} &= \text{actuator temperature,} \\ T_{\text{amb}} &= \text{ambient air temperature,} \\ R_f &= \text{heat} - \text{flow coefficient between the actuator and the air,} \\ C &= \text{thermal capacity of the actuator,} \\ R &= \text{resistance of the heater.} \end{aligned}$$

Assume that (1) the actuator acts as a pure electric resistance, (2) the heat flow into the actuator is proportional to the electric power input, and (3) the motion $d$ is proportional to the difference between $T_{act}$ and $T_{amb}$ due to thermal expansion. Find the differential equations relating the height of the actuator $d$ versus the applied voltage $v_i$.

© 2015 Pearson Education, Inc., Upper Saddle River, NJ. All rights reserved. This publication is protected by Copyright and written permission should be obtained from the publisher prior to any prohibited reproduction, storage in a retrieval system, or transmission in any form or by any means, electronic, mechanical, photocopying, recording, or likewise. For information regarding permission(s), write to: Rights and Permissions Department, Pearson Education, Inc., Upper Saddle River, NJ 07458.

**Solution:**

Electric power in is proportional to the heat flow in

$$\dot{Q}_{in} = K_q \frac{v_i^2}{R}$$

and the heat flow out is from heat transfer to the ambient air

$$\dot{Q}_{out} = \frac{1}{R_f} \left( T_{act} - T_{amb} \right).$$

The temperature is governed by the difference in heat flows

$$\begin{aligned} \dot{T}_{act} &= \frac{1}{C} \left( \dot{Q}_{in} - \dot{Q}_{out} \right) \\ &= \frac{1}{C} \left( K_q \frac{v_i^2}{R} - \frac{1}{R_f} \left( T_{act} - T_{amb} \right) \right) \end{aligned}$$

and the actuator displacement is

$$d = K \left( T_{act} - T_{amb} \right).$$

where $T_{amb}$ is a given function of time, most likely a constant for a table inside a room. The system input is $v_i$ and the system output is $d$.

24.

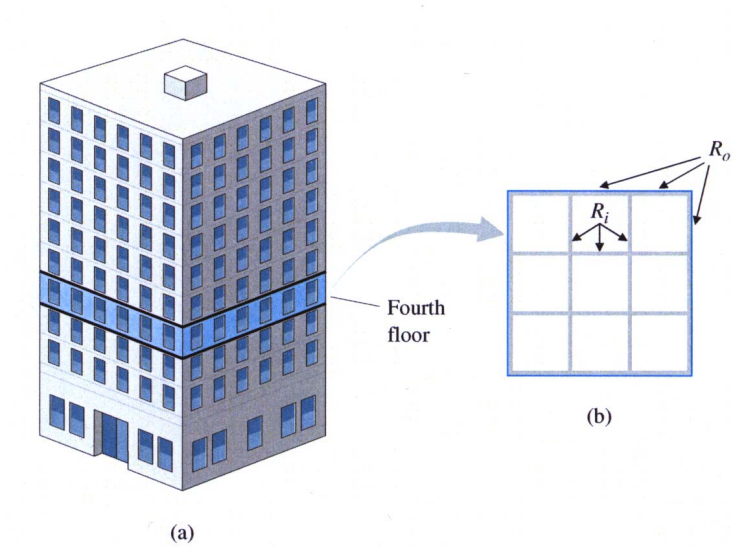

Fig. 2.58 Building air conditioning: (a) high-rise building, (b) floor plan of the fourth floor

**Solution:**

An air conditioner supplies cold air at the same temperature to each room on the fourth floor of the high-rise building shown in Fig. 2.58(a). The floor plan is shown in Fig. 2.58(b). The cold air flow produces an equal amount of heat flow $q$ out of each room. Write a set of differential equations governing the temperature in each room, where

$$\begin{aligned} T_o &= \text{temperature outside the building,} \\ R_o &= \text{resistance to heat flow through the outer walls,} \\ R_i &= \text{resistance to heat flow through the inner walls.} \end{aligned}$$

Assume that (1) all rooms are perfect squares, (2) there is no heat flow through the floors or ceilings, and (3) the temperature in each room is uniform throughout the room. Take advantage of symmetry to reduce the number of differential equations to three.

© 2015 Pearson Education, Inc., Upper Saddle River, NJ. All rights reserved. This publication is protected by Copyright and written permission should be obtained from the publisher prior to any prohibited reproduction, storage in a retrieval system, or transmission in any form or by any means, electronic, mechanical, photocopying, recording, or likewise. For information regarding permission(s), write to: Rights and Permissions Department, Pearson Education, Inc., Upper Saddle River, NJ 07458.

We can classify 9 rooms to 3 types by the number of outer walls they have.

| | | |
|---|---|---|
| Type 1 | Type 2 | Type 1 |
| Type 2 | Type 3 | Type 2 |
| Type 1 | Type 2 | Type 1 |

We can expect the hotest rooms on the outside and the corners hotest of all, but solving the equations would confirm this intuitive result. That is,

$$T_o > T_1 > T_2 > T_3$$

and, with a same cold air flow into every room, the ones with some sun load will be hotest.

Let's redefince the resistances

$$R_o = \text{resistance to heat flow through one unit of outer wall}$$
$$R_i = \text{resistance to heat flow through one unit of inner wall}$$

Room type 1:

$$\begin{aligned} q_{out} &= \frac{2}{R_i}(T_1 - T_2) + q \\ q_{in} &= \frac{2}{R_o}(T_o - T_1) \end{aligned}$$

© 2015 Pearson Education, Inc., Upper Saddle River, NJ. All rights reserved. This publication is protected by Copyright and written permission should be obtained from the publisher prior to any prohibited reproduction, storage in a retrieval system, or transmission in any form or by any means, electronic, mechanical, photocopying, recording, or likewise. For information regarding permission(s), write to: Rights and Permissions Department, Pearson Education, Inc., Upper Saddle River, NJ 07458.

$$\begin{aligned}\dot{T}_1 &= \frac{1}{C}\left(q_{in} - q_{out}\right) \\ &= \frac{1}{C}\left[\frac{2}{R_o}\left(T_o - T_1\right) - \frac{2}{R_i}\left(T_1 - T_2\right) - q\right]\end{aligned}$$

Room type 2:

$$\begin{aligned}q_{in} &= \frac{1}{R_o}\left(T_o - T_2\right) + \frac{2}{R_i}\left(T_1 - T_2\right) \\ q_{out} &= \frac{1}{R_i}\left(T_2 - T_3\right) + q\end{aligned}$$

$$\dot{T}_2 = \frac{1}{C}\left[\frac{1}{R_o}\left(T_o - T_2\right) + \frac{2}{R_i}\left(T_1 - T_2\right) - \frac{1}{R_i}\left(T_2 - T_3\right) - q\right]$$

Room type 3:

$$\begin{aligned}q_{in} &= \frac{4}{R_i}\left(T_2 - T_3\right) \\ q_{out} &= q\end{aligned}$$

$$\dot{T}_3 = \frac{1}{C}\left[\frac{4}{R_i}\left(T_2 - T_3\right) - q\right]$$

25.

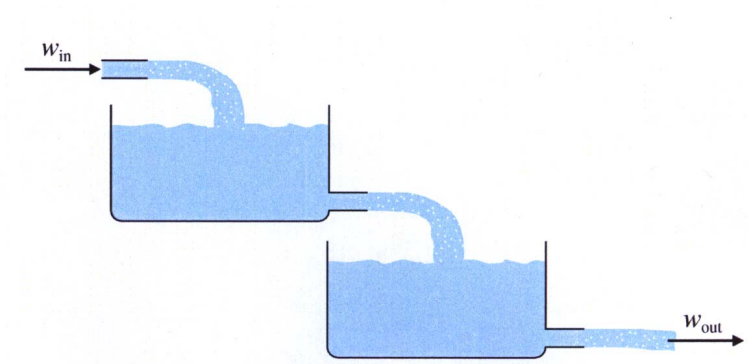

Fig. 2.59 Two-tank fluid-flow system for Problem 25

For the two-tank fluid-flow system shown in Fig. 2.59, find the differential equations relating the flow into the first tank to the flow out of the second

tank.

© 2015 Pearson Education, Inc., Upper Saddle River, NJ. All rights reserved. This publication is protected by Copyright and written permission should be obtained from the publisher prior to any prohibited reproduction, storage in a retrieval system, or transmission in any form or by any means, electronic, mechanical, photocopying, recording, or likewise. For information regarding permission(s), write to: Rights and Permissions Department, Pearson Education, Inc., Upper Saddle River, NJ 07458.

**Solution:**

This is a variation on the problem solved in Example 2.19 and the definitions of terms is taken from that. From the relation between the height of the water and mass flow rate, the continuity equations are

$$\begin{aligned} \dot{m}_1 &= \rho A_1 \dot{h}_1 = w_{in} - w \\ \dot{m}_2 &= \rho A_2 \dot{h}_2 = w - w_{out} \end{aligned}$$

Also from the relation between the pressure and outgoing mass flow rate,

$$\begin{aligned} w &= \frac{1}{R_1} (\rho g h_1)^{\frac{1}{2}} \\ w_{out} &= \frac{1}{R_2} (\rho g h_2)^{\frac{1}{2}} \end{aligned}$$

Finally,

$$\begin{aligned} \dot{h}_1 &= -\frac{1}{\rho A_1 R_1} (\rho g h_1)^{\frac{1}{2}} + \frac{1}{\rho A_1} w_{in} \\ \dot{h}_2 &= \frac{1}{\rho A_2 R_1} (\rho g h_1)^{\frac{1}{2}} - \frac{1}{\rho A_2 R_2} (\rho g h_2)^{\frac{1}{2}} . \end{aligned}$$

26.

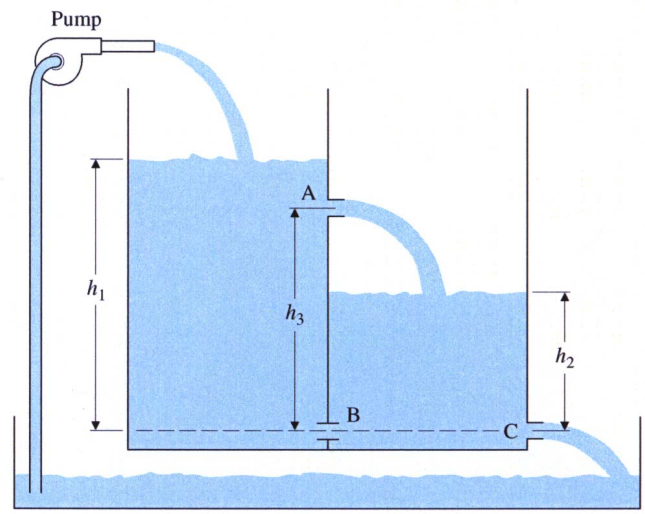

Fig. 2.60 Two-tank fluid-flow system for Problem 26

**Solution:**

A laboratory experiment in the flow of water through two tanks is sketched in Fig. 2.60. Assume that Eq. (2.93) describes flow through the equal-sized holes at points A, B, or C.

    (a) With holes at B and C but none at A, write the equations of motion for this system in terms of $h_1$ and $h_2$. Assume that when $h_2 = 10$ cm, the outflow is 200 g/min.

    (b) At $h_1 = 30$ cm and $h_2 = 10$ cm, compute a linearized model and the transfer function from pump flow (in cubic centimeters per minute) to $h_2$.

    (c) Repeat parts (a) and (b) assuming hole B is closed and hole A is open. Assume that $h_3 = 20$ cm, $h_1 > 20$ cm, and $h_2 < 20$.cm.

© 2015 Pearson Education, Inc., Upper Saddle River, NJ. All rights reserved. This publication is protected by Copyright and written permission should be obtained from the publisher prior to any prohibited reproduction, storage in a retrieval system, or transmission in any form or by any means, electronic, mechanical, photocopying, recording, or likewise. For information regarding permission(s), write to: Rights and Permissions Department, Pearson Education, Inc., Upper Saddle River, NJ 07458.

(a) Following the solution of Example 2.19, and assuming the area of both tanks is $A$, the values given for the heights ensure that the water will flow according to

$$\begin{aligned} W_B &= \frac{1}{R}\left[\rho g\left(h_1 - h_2\right)\right]^{\frac{1}{2}} \\ W_C &= \frac{1}{R}\left[\rho g h_2\right]^{\frac{1}{2}} \\ W_B - W_C &= \rho A \dot{h}_2 \\ W_{in} - W_B &= \rho A \dot{h}_1 \end{aligned}$$

From the outflow information given, we can compute the orifice resistance, $R$, noting that for water, $\rho = 1$ gram/cc and $g = 981$ cm/sec$^2 \simeq 1000$ cm/sec$^2$.

$$\begin{aligned} W_C &= 200\,\mathrm{g/\,mn} = \frac{1}{R}\sqrt{\rho g h_2} = \frac{1}{R}\sqrt{\rho g \times 10\,\mathrm{cm}} \\ R &= \frac{\sqrt{\rho g \times 10\,\mathrm{cm}}}{200\,\mathrm{g/\,mn}} = \frac{\sqrt{1\,\mathrm{g/\,cm^3} \times 1000\,\mathrm{cm/\,s^2} \times 10\,\mathrm{cm}}}{200\,\mathrm{g/60\,s}} \\ &= \frac{100}{200}60\sqrt{\frac{\mathrm{g\,cm^2\,s^2}}{\mathrm{cm^3\,s^2\,g^2}}} = 30\,\mathrm{g}^{-\frac{1}{2}}\,\mathrm{cm}^{-\frac{1}{2}} \end{aligned}$$

(b) The nonlinear equations from above are

© 2015 Pearson Education, Inc., Upper Saddle River, NJ. All rights reserved. This publication is protected by Copyright and written permission should be obtained from the publisher prior to any prohibited reproduction, storage in a retrieval system, or transmission in any form or by any means, electronic, mechanical, photocopying, recording, or likewise. For information regarding permission(s), write to: Rights and Permissions Department, Pearson Education, Inc., Upper Saddle River, NJ 07458.

$$\begin{aligned}
\dot{h}_1 &= -\frac{1}{\rho AR}\sqrt{\rho g\left(h_1-h_2\right)}+\frac{1}{\rho A}W_{in} \\
\dot{h}_2 &= \frac{1}{\rho AR}\sqrt{\rho g\left(h_1-h_2\right)}-\frac{1}{\rho AR}\sqrt{\rho g h_2}
\end{aligned}$$

The square root functions need to be linearized about the nominal heights. In general the square root function can be linearized as below

$$\begin{aligned}
\sqrt{x_0+\delta x} &= \sqrt{x_0\left(1+\frac{\delta x}{x_0}\right)} \\
&\cong \sqrt{x_0}\left(1+\frac{1}{2}\frac{\delta x}{x_0}\right)
\end{aligned}$$

So let's assume that $h_1 = h_{10}+\delta h_1$ and $h_2 = h_{20}+\delta h_2$ where $h_{10} = 30$ cm and $h_{20} = 10$ cm. And for round numbers, let's assume the area of each tank $A = 100$ cm$^2$. The equations above then reduce to

$$\begin{aligned}
\delta\dot{h}_1 &= -\frac{1}{(1)(100)(30)}\sqrt{(1)(1000)\left(30+\delta h_1-10-\delta h_2\right)}+\frac{1}{(1)(100)}W_{in} \\
\delta\dot{h}_2 &= \frac{1}{(1)(100)(30)}\sqrt{(1)(1000)\left(30+\delta h_1-10-\delta h_2\right)}-\frac{1}{(1)(100)(30)}\sqrt{(1)(1000)(10+\delta h_2)}
\end{aligned}$$

which, with the square root approximations, is equivalent to,

$$\begin{aligned}
\delta\dot{h}_1 &= -\frac{\sqrt{2}}{30}(1+\frac{1}{40}\delta h_1-\frac{1}{40}\delta h_2)+\frac{1}{100}W_{in} \\
\delta\dot{h}_2 &= \frac{\sqrt{2}}{30}(1+\frac{1}{40}\delta h_1-\frac{1}{40}\delta h_2)-\frac{1}{30}(1+\frac{1}{20}\delta h_2)
\end{aligned}$$

The nominal inflow $W_{nom} = \frac{10}{3}\sqrt{2}$cc/sec is required in order for the system to be in equilibrium, as can be seen from the first equation. So we will define the total inflow to be $W_{in} = W_{nom}+\delta W$. Including the nominal inflow, the equations become

$$\begin{aligned}
\delta\dot{h}_1 &= -\frac{\sqrt{2}}{1200}(\delta h_1-\delta h_2)+\frac{1}{100}\delta W \\
\delta\dot{h}_2 &= \frac{\sqrt{2}}{1200}\delta h_1+(\frac{\sqrt{2}}{1200}-\frac{1}{600})\delta h_2+\frac{\sqrt{2}-1}{30}
\end{aligned}$$

However, holding the nominal flow rate maintains $h_1$ at equilibrium, but $h_2$ will not stay at equilibrium. Instead, there will be a constant term increasing $h_2$. Thus the standard transfer function will not result.

© 2015 Pearson Education, Inc., Upper Saddle River, NJ. All rights reserved. This publication is protected by Copyright and written permission should be obtained from the publisher prior to any prohibited reproduction, storage in a retrieval system, or transmission in any form or by any means, electronic, mechanical, photocopying, recording, or likewise. For information regarding permission(s), write to: Rights and Permissions Department, Pearson Education, Inc., Upper Saddle River, NJ 07458.

(c) With hole B closed and hole A open, the relevant relations are

$$\begin{aligned} W_{in} - W_A &= \rho A \dot{h}_1 \\ W_A &= \frac{1}{R}\sqrt{\rho g(h_1 - h_3)} \\ W_A - W_C &= \rho A \dot{h}_2 \\ W_C &= \frac{1}{R}\sqrt{\rho g h_2} \end{aligned}$$

$$\begin{aligned} \dot{h}_1 &= -\frac{1}{\rho A R}\sqrt{\rho g(h_1 - h_3)} + \frac{1}{\rho A} W_{in} \\ \dot{h}_2 &= \frac{1}{\rho A R}\sqrt{\rho g(h_1 - h_3)} - \frac{1}{\rho A R}\sqrt{\rho g h_2} \end{aligned}$$

With the same definitions for the perturbed quantities as for part (b), plus $h_3 = 20$ cm,.we obtain

$$\begin{aligned} \delta\dot{h}_1 &= -\frac{1}{(1)(100)(30)}\sqrt{(1)(1000)(30 + \delta h_1 - 20)} + \frac{1}{(1)(100)} W_{in} \\ \delta\dot{h}_2 &= \frac{1}{(1)(100)(30)}\sqrt{(1)(1000)(30 + \delta h_1 - 20)} \\ &\quad - \frac{1}{(1)(100)(30)}\sqrt{(1)(1000)(10 + \delta h_2)} \end{aligned}$$

which, with the linearization carried out, reduces to

$$\begin{aligned} \delta\dot{h}_1 &= -\frac{1}{(30)}(1 + \frac{1}{20}\delta h_1) + \frac{1}{(100)} W_{nom} + \frac{1}{(100)}\delta W \\ \delta\dot{h}_2 &= \frac{1}{(30)}(1 + \frac{1}{20}\delta h_1) - \frac{1}{(30)}(1 + \frac{1}{20}\delta h_2) \end{aligned}$$

and with the nominal flow rate of $W_{in} = \frac{10}{3}$ removed

$$\begin{aligned} \delta\dot{h}_1 &= -\frac{1}{600}\delta h_1 + \frac{1}{100}\delta W \\ \delta\dot{h}_2 &= \frac{1}{600}\delta h_1 - \frac{1}{600}\delta h_2 \end{aligned}$$

Taking the Laplace transform of these two equations, and solving for the desired transfer function (in cc/sec) yields

$$\frac{\delta H_2(s)}{\delta W(s)} = \frac{1}{600}\frac{0.01}{(s + 1/600)^2}.$$

which becomes, with the inflow in grams/min,

$$\frac{\delta H_2(s)}{\delta W(s)} = \frac{1}{600}\frac{(0.01)(60)}{(s + 1/600)^2} = .\frac{0.001}{(s + 1/600)^2}$$

© 2015 Pearson Education, Inc., Upper Saddle River, NJ. All rights reserved. This publication is protected by Copyright and written permission should be obtained from the publisher prior to any prohibited reproduction, storage in a retrieval system, or transmission in any form or by any means, electronic, mechanical, photocopying, recording, or likewise. For information regarding permission(s), write to: Rights and Permissions Department, Pearson Education, Inc., Upper Saddle River, NJ 07458.

27. The equations for heating a house are given by Eqs. (2.81) and (2.82) and, in a particular case can be written with time in *hours* as

$$C\frac{dT_h}{dt} = Ku - \frac{T_h - T_o}{R}$$

where

(a) $C$ is the Thermal capacity of the house, $BTU/^oF$
(b) $T_h$ is the temperature in the house, $^oF$
(c) $T_o$ is the temperature outside the house, $^oF$
(d) $K$ is the heat rating of the furnace, $= 90,000\ BTU/hour$
(e) $R$ is the thermal resistance, $^oF$ per $BTU/hour$
(f) $u$ is the furnace switch, =1 if the furnace is on and =0 if the furnace is off.

It is measured that, with the outside temperature at 32 $^oF$ and the house at 60 $^oF$, the furnace raises the temperature 2 $^oF$ in 6 minutes (0.1 hour). With the furnace off, the house temperature falls 2 $^oF$ in 40 minutes. What are the values of $C$ and $R$ for the house?

**Solution:**

For the first case, the furnace is on which means $u = 1$.

$$\begin{aligned} C\frac{dT_h}{dt} &= K - \frac{1}{R}(T_h - T_o) \\ \dot{T}_h &= \frac{K}{C} - \frac{1}{RC}(T_h - T_o) \end{aligned}$$

and with the furnace off,

$$\dot{T}_h = -\frac{1}{RC}(T_h - T_o)$$

In both cases, it is a first order system and thus the solutions involve exponentials in time. The approximate answer can be obtained by simply looking at the slope of the exponential at the outset. This will be fairly accurate because the temperature is only changing by 2 degrees and this represents a small fraction of the 30 degree temperature difference. Let's solve the equation for the furnace off first

$$\frac{\Delta T_h}{\Delta t} = -\frac{1}{RC}(T_h - T_o)$$

plugging in the numbers available, the temperature falls 2 degrees in 2/3 hr, we have

$$-\frac{2}{2/3} = -\frac{1}{RC}(60 - 32)$$

© 2015 Pearson Education, Inc., Upper Saddle River, NJ. All rights reserved. This publication is protected by Copyright and written permission should be obtained from the publisher prior to any prohibited reproduction, storage in a retrieval system, or transmission in any form or by any means, electronic, mechanical, photocopying, recording, or likewise. For information regarding permission(s), write to: Rights and Permissions Department, Pearson Education, Inc., Upper Saddle River, NJ 07458.

Feedback Control of Dynamic Systems 7th Edition Franklin Solutions Manual



which means that

$$RC = 28/3$$

For the second case, the furnace is turned on which means

$$\frac{\Delta T_h}{\Delta t} = \frac{K}{C} - \frac{1}{RC}(T_h - T_o)$$

and plugging in the numbers yields

$$\frac{2}{0.1} = \frac{90,000}{C} - \frac{1}{28/3}(60 - 32)$$

and we have

$$\begin{aligned} C &= \frac{90,000}{23} = 3913 \\ R &= \frac{RC}{C} = \frac{28/3}{3913} = 0.00239 \end{aligned}$$

© 2015 Pearson Education, Inc., Upper Saddle River, NJ. All rights reserved. This publication is protected by Copyright and written permission should be obtained from the publisher prior to any prohibited reproduction, storage in a retrieval system, or transmission in any form or by any means, electronic, mechanical, photocopying, recording, or likewise. For information regarding permission(s), write to: Rights and Permissions Department, Pearson Education, Inc., Upper Saddle River, NJ 07458.

Visit TestBankDeal.com to get complete for all chapters