Chapter 2—Unsaturated Hydrocarbons

MULTIPLE CHOICE

1. **Name a difference between a saturated and an unsaturated hydrocarbon.**
   a. Saturated hydrocarbons are composed of only carbon and hydrogen, and unsaturated hydrocarbons include other atoms than just carbon and hydrogen.
   b. Saturated hydrocarbons do not contain multiple bonds between carbons, but unsaturated hydrocarbons do contain multiple bonds.
   c. Unsaturated hydrocarbons are flammable but saturated hydrocarbons are not.
   d. Saturated hydrocarbons are essentially insoluble. Unsaturated hydrocarbons are soluble.

   ANS: B PTS: 1

2. **Which characteristic relates to alkenes but not the other hydrocarbon families?**
   a. saturation
   b. halogen substitution
   c. double bonds
   d. triple bonds

   ANS: C PTS: 1

3. **What number would be used to indicate the double bond position in the IUPAC name for**

   $$CH_3–CH_2–CH=CH–CH_3$$

   a. 1 b. 2 c. 3 d. 4

   ANS: B PTS: 1

4. **In the IUPAC name for the following compound, the -Br group is located at what position of the compound shown?**

   $$CH_3CHBrCH=CH_2$$

   a. 1 b. 2 c. 3 d. 4

   ANS: C PTS: 1

5. **What is the IUPAC name for the compound shown below?**

   $$CH_3CH_2CH_2\overset{\overset{\displaystyle CH_2}{\|}}{C}CH_2CH_3$$

   a. 3-ethyl-1-pentene
   b. 2-ethyl-2-pentene
   c. 3-ethyl-3-pentene
   d. 2-ethyl-1-pentene

   ANS: D PTS: 1

6. **What is the IUPAC name for the compound shown below?**

   $$CH_3-\underset{\underset{\displaystyle CH_3}{|}}{C}=CH-CH=CH_2$$

   a. 2-methyl-1,4-pentadiene
   b. 2-methyl-2,4-dipentene
   c. 4-methyl-1,3-pentadiene
   d. 4-methyl-2,4-pentadiene

   ANS: C PTS: 1

7.

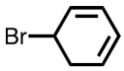

Which of the following is the correct IUPAC name for the following compound ?

   a. 5-bromo-1,3-cyclohexadiene
   c. 2-bromo-1,4-cyclohexadiene

Visit TestBankDeal.com to get complete for all chapters

b. 6-bromo-1,3-cyclohexadiene
d. 3-bromo-1,5-cyclohexadiene

ANS: A PTS: 1

8. **Which of the following compounds could exhibit geometric isomerism?**

a. 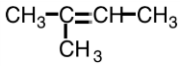
b. 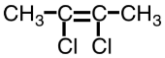
c. 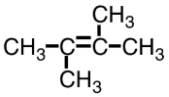
d. 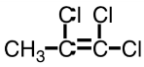

ANS: B PTS: 1

9. **Which of the following can exhibit geometric isomerism?**

a. 1-propene
b. 1,2,2-tribromoethene
c. 2,3-dimethyl-2-butene
d. 1-bromo-1-propene

ANS: D PTS: 1

10. **Which of the following compounds is *trans*-3-hexene?**

a. 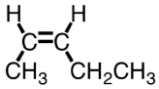
b. 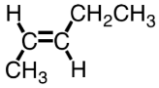
c. 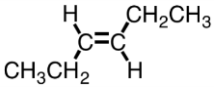
d. 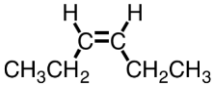

ANS: C PTS: 1

11. **Which of the compounds below could correctly be called a *cis* compound?**

a. 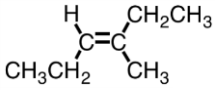
b. 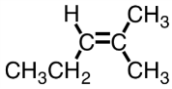
c. 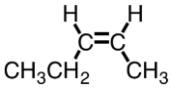
d. None of these

ANS: C PTS: 1

12. **Which of the following represents an addition reaction?**

a. $HX + C_4H_8 \rightarrow C_4H_9X$
b. $X_2 + C_3H_6 \rightarrow C_3H_5X + HX$
c. $C_4H_8 \rightarrow C_4H_6 + H_2$
d. more than one response is correct

ANS: A PTS: 1

13. **Select the major product that would result from the reaction below.**

$$CH_3{-}CH{=}CH_2 + H_2O \xrightarrow{H_2SO_4}$$

a. $CH_3CH(OH)CH_3$
b. $CH_3CH_2CH_2OH$
c. $CH_3CH_2CH_3$
d. $CH_3CH_2CH_2SO_4$

ANS: A PTS: 1

14. **Select the major product that would result from the reaction below.**

$$CH_3CH_2CH{=}CH_2 + HBr \rightarrow \_\_\_\_\_$$

a. $CH_3(CHBr)_2CH_3$
b. $CH_2CH_2CH_2CH_3$
c. $CH_3CHBrCH_2CH_3$
d. $CH_3CH_2CH_2CH_2Br$

ANS: C PTS: 1

15. **What reagent or reagents is required for the conversion of cyclohexene to cyclohexane?**
a. HCl
b. H_2O and H_2SO_4
c. H_2 and H_2SO_4
d. H_2 and Pt

ANS: D PTS: 1

16. **Which of the following is the polymer produced from CH_3–CH=CH–Cl?**
a. 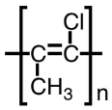
b. 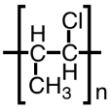
c. 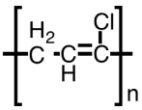
d. 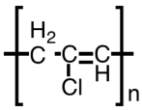

ANS: B PTS: 1

17.

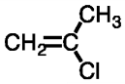

What is the addition polymer produced from the monomer shown below?

a. 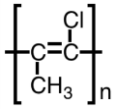
b. 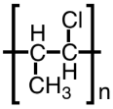
c. 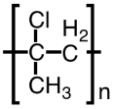
d. 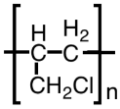

ANS: C PTS: 1

18.

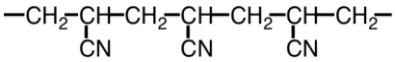

A portion of the structure of Acrilan® is shown. What is the structure of the monomer?

a. 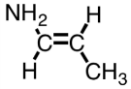
b. CH_3-CH_2-CN
c. 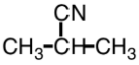
d. 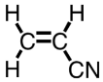

ANS: D PTS: 1

19. **Which of the following is the monomer used to produce Teflon®?**
a. 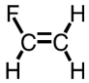
b. 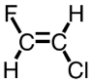
c. 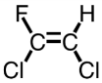
d. 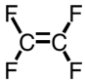

ANS: D PTS: 1

20. **Which is the formula for an alkene?**
a. CH_3CHCH_2
b. $CH_3CH_2CH_2$
c. $CH_3CH_3CH_2$
d. More than one response is correct.

ANS: A PTS: 1

21. **Which is the formula for an alkyne?**
a. $CH_3CH_2CCH_2$
b. $CH_3CH_2CH_2CH_3$
c. CH_3CH_2CCH
d. $CH_3CH_2CCH_2$

ANS: C PTS: 1

22. **Which is a difference between butane and butene?**
a. butane burns and butene does not
b. the presence of a double bond
c. they are isomers
d. the presence of a triple bond

ANS: B PTS: 1

23. **Which is a difference between butene and cyclobutene?**
    a. They are isomers.
    b. Cyclobutene has 2 double bonds, butene does not.
    c. The location of the double bond is terminal in cyclobutene, but between interior carbons in butene.
    d. Cyclobutene is missing more hydrogens than is butene.

    ANS: D PTS: 1

24. **Which is a difference between butyne and cyclobutyne?**
    a. Cyclobutyne does not exist.
    b. Butyne's multiple bond is interior, cyclobutyne is not between interior carbons.
    c. Cyclobutyne burns much hotter than butyne because of the greater unsaturation.
    d. Both b and c are differences between the molecules.

    ANS: A PTS: 1

25. **Which of the following is the correct IUPAC name for the compound $CH_2–C≡C–CH_2–CH_2–Br$?**
    a. 4-bromopentyne
    b. 1-bromo-2-pentyne
    c. 1-bromo-3-pentyne
    d. 5-bromo-2-pentyne

    ANS: D PTS: 1

26. **The addition of two moles of hydrogen to an alkyne produces an _____ .**
    a. alkane
    b. alkene
    c. aromatic
    d. alkyl halide

    ANS: B PTS: 1

27.

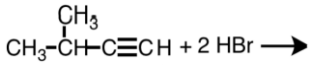

Select the product of the following reaction.

    a. 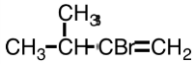
    b. 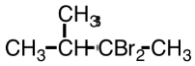
    c. 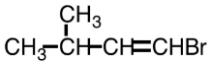
    d. 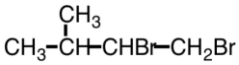

    ANS: B PTS: 1

28. **Acetylene is commercially useful as a fuel for torches and as**
    a. a starting material for plastics.
    b. an industrial solvent.
    c. an ingredient in pesticides.
    d. a component in paint formulations.

    ANS: A PTS: 1

29. **What is the characteristic of aromatic compounds that is responsible for them being named aromatic compounds?**
    a. The compounds have a pleasant smell.
    b. These compounds contain a benzene ring or structural relative.
    c. A requirement is to contain a hydrocarbon chain that is either saturated or unsaturated and at least 3 carbons long.
    d. There is more than one correct response.

    ANS: B PTS: 1

30. **Which of the following compounds is not considered aromatic?**

a. 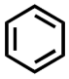
b. 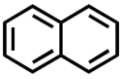
c. 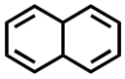
d. 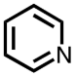

ANS: C PTS: 1

31. **Which of the following structures violates the octet rule?**

a. 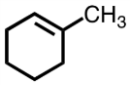

b. 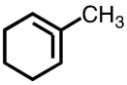

c. 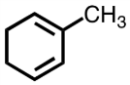

d. 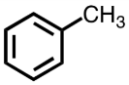

ANS: B PTS: 1

32. **The benzene ring as a branch is called a _____ group.**

a. hexyl b. benzyl c. phenol d. phenyl

ANS: D PTS: 1

33.

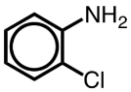

Which of the following is the correct name for the compound shown?

a. 2-chlorophenol
b. 2-chlorotoluene
c. 2-chloroaniline
d. 1-chloroaniline

ANS: C PTS: 1

34. **What is the correct name for** 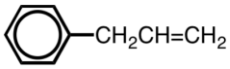

?

a. 3-phenyl-1-propene
b. 1-phenyl-1-propene
c. 1-phenyl-2-propene
d. 3-phenyl-2-propene

ANS: A PTS: 1

35. **Another acceptable name for 1-ethyl-3-methylbenzene is _____ .**

a. *m*-ethylmethyltoluene
b. *o*-ethylmethyltoluene
c. *p*-ethylmethyltoluene
d. *m*-ethyltoluene

ANS: D PTS: 1

36. **A major source of aromatic compounds is _____ .**

a. coal tar b. plants c. animals d. soils

ANS: A PTS: 1

37. **Which of the following is a useful organic solvent?**

a. aniline b. toluene c. naphthalene d. phenacetin

ANS: B PTS: 1

38. **Naphthalene is used as _____ .**

a. an explosive
b. moth repellent
c. a pain reliever
d. a solvent

ANS: B PTS: 1

39. **Identify the statement about lycopene that is true.**
   a. Lycopene is known as Vitamin C.
   b. Lycopene gives watermelon their red color.
   c. Raw tomatoes are a better source of lycopene than cooked tomatoes.
   d. Lycopene should not be eaten with fatty foods.

   ANS: B PTS: 1

40. **Which is a characteristic of alkenes and alkynes, but not a characteristic of alkanes?**
   a. Alkynes are not flammable, the others are flammable.
   b. Alkenes all have a scent similar to the aromatic compounds, but the alkanes and alkenes have a scent that is extremely sharp.
   c. Alkanes have only single bonds between carbons.
   d. There is more than one correct response.

   ANS: C PTS: 1

41. **Which of the following will not reduce your cancer risk?**
   a. not smoking
   b. being active
   c. maintaining proper weight
   d. cooking meats at high temperatures

   ANS: D PTS: 1

42.

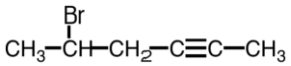

Name the following compound.

   a. 5-bromo-2-hexyne
   b. bromo-4-hexyne
   c. 1-bromo-1-methyl-3-pentyne
   d. none of these are correct

   ANS: A PTS: 1

43.

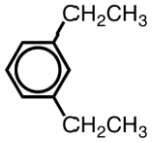

Name the following aromatic compound.

   a. 1,5-diethylbenzene
   b. *p*-diethylbenzene
   c. *o*-diethylbenzene
   d. 1,3-diethylbenzene

   ANS: D PTS: 1

44. **Which of the following compounds is not possible?**

   a. 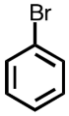

   b. 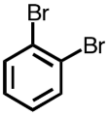

   c. 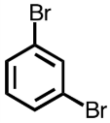

   d. 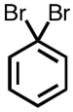

   ANS: D PTS: 1

45.

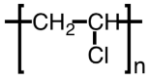

Poly (vinyl chloride), PVC, is used for water pipes and synthetic leather. What is the monomer of the PVC polymer shown below?

   a. $CH_2{=}CHCl$
   b. $CH{\equiv}CCl$
   c. $CH_3{-}CH_2Cl$
   d. $CH_2Cl{-}CH_2Cl$

ANS: A PTS: 1

46. **Lycopene has been shown to prevent certain types of cancer. Which of the following is not a good source of lycopene?**
a. tomatoes
b. pink grapefruit
c. guava
d. green beans

ANS: D PTS: 1

47. **Color is a property associated with which type of hydrocarbon?**
a. alkanes
b. alkenes
c. alkynes
d. cycloalkanes

ANS: B PTS: 1

48. **What would the reaction of hydrogen fluoride with ethene be an example of?**
a. hydration
b. halogenation
c. hydrohalogenation
d. fluorination

ANS: C PTS: 1

49. **Which of the following could exhibit *cis/trans* isomerism?**
a. propene
b. 1,2-dichloropropene
c. 1-butene
d. 2-butene

ANS: D PTS: 1

50. **What type of hybridization is associated with alkyne bonding?**
a. *sp*
b. sp^2
c. sp^3
d. sp^4

ANS: A PTS: 1

51. **Starting with cyclopentene, indicate which of the following reactants would produce the product listed.**
a. 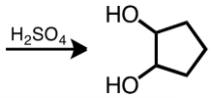

b. 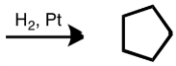

c. 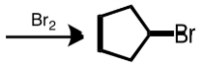

d. 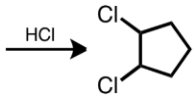

ANS: B PTS: 1

52.

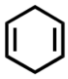

How many pi bonds are in the following two molecules, respectively from left to right?

$CH_3{-}CH_2{-}C{\equiv}CH$

a. 2, 1
b. 1, 2
c. 2, 2
d. 4, 3

ANS: C PTS: 1

53.

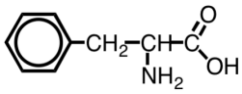

The following compound is a(n) ____.

a. vitamin
b. industrial solvent
c. amino acid
d. monomer for polystyrene

ANS: C PTS: 1

54.

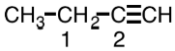

Indicate the hybridization on each of the carbon atoms designated by a number in the following molecule.

a. 1 - *sp*, 2 - sp^2
b. 1 - sp^3, 2 - sp^2
c. 1 - sp^2, 2 - sp^3
d. 1 - sp^3, 2 - *sp*

ANS: D PTS: 1

55.

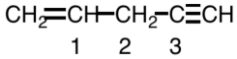

Indicate the geometry around each of the carbon atoms in the following molecule.

a. 1 - triangular, 2- tetrahedral, 3 - linear
b. 1 - linear, 2- tetrahedral, 3 - triangular
c. 1 - tetrahedral, 2- tetrahedral, 3 - linear
d. 1 - triangular, 2- linear, 3 - tetrahedral

ANS: A PTS: 1

56. **What type of hybridization is associated with the carbons in ethene?**
a. *sp* b. sp^2 c. sp^3 d. sp^4

ANS: B PTS: 1

57. **Which of the following accurately depicts *o*-iodotoluene?**
a. 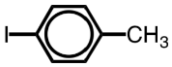

b. 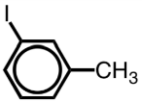

c. 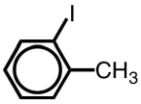

d. 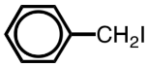

ANS: C PTS: 1

58. **Which of the following is a reasonable representation of an sp^2 hybridized orbital?**
a. 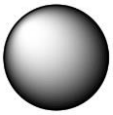
b. 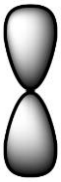
c. 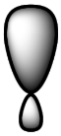
d. 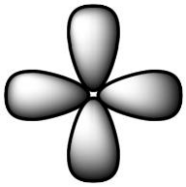

ANS: C PTS: 1

59. **According to Markovnikov's rule, when 3-methyl-1-butene undergoes and addition reaction with HCl, the chlorine will end up on which main chain carbon?**
a. #1 b. #2 c. #3 d. #4

ANS: B PTS: 1

60. **The ability to detect light is based, in part, to a change of one from of retinal to another. Specifically, what is this change?**
a. a *cis* to *trans* conversion
b. a *trans* to *cis* conversion
c. A hydrogenation reaction
d. A dehydrogenation reaction

ANS: A PTS: 1

61. **The reaction of bromine with an alkene can be detected by which of the following?**
   a. formation of hydrogen gas
   b. loss of bromine solution color
   c. precipitate formation
   d. color change from red to green

   ANS: B PTS: 1

62. **Which of the following can be used to represent a phenyl branch when drawing an organic structure?**
   a. 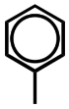
   b. 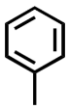
   c. C_6H_5
   d. More than one answer is correct.

   ANS: D PTS: 1

TRUE/FALSE

1. **$CH_3CH_2CH_2CH_2$ is the formula for a saturated hydrocarbon.**

   ANS: F PTS: 1

2. **The general formula for an alkene is C_nH_{2n}.**

   ANS: T PTS: 1

3. **Alkenes must have at least two carbon atoms.**

   ANS: T PTS: 1

4. **Alkenes can only have one double bond.**

   ANS: F PTS: 1

5. **The addition of bromine to an alkene results in an alkane because one bond of the multiple bond is broken.**

   ANS: T PTS: 1

6. **A characteristic of alkynes is a region of strong polarity caused by the multiple bond.**

   ANS: F PTS: 1

7. **One of the halogenation reactions occurs when a halogen, a member of group VIIA, reacts with alkene.**

   ANS: T PTS: 1

8. **Cyclic compounds do not undergo halogenation reactions.**

   ANS: F PTS: 1

9. **The general formula for an alkyne is C_nH_{2n}.**

ANS: F PTS: 1

10. **Markovnikov's rule indicates that in the addition of H-X to an alkene, the hydrogen becomes attached to the carbon atom that is already bonded to more hydrogens.**

ANS: T PTS: 1

11. **An alkene with one multiple bond can be converted to an alkane by hydration.**

ANS: T PTS: 1

12. **Polymers are compounds that are composed of repeating units chemically bound to each other.**

ANS: T PTS: 1

13. **The physical properties of alkynes are very different from those of alkenes.**

ANS: F PTS: 1

14. **2-butyne can exist as *cis*- and *trans*- isomers.**

ANS: F PTS: 1

15. **The same substances which add to double bonds can add to triple bonds.**

ANS: T PTS: 1

16. **Two moles of hydrogen gas would be required to convert one mole of 2-butyne into butane.**

ANS: T PTS: 1

17. **Benzene is an alkene with more than one multiple bond.**

ANS: F PTS: 1

18. **Phenyl is the name given to the ion produced when benzene loses one hydrogen, making it a substituent.**

ANS: T PTS: 1

19. **Aromatic compounds dissolve well in a nonpolar solvent.**

ANS: T PTS: 1

20. **The alkynes belong to an extensive family of compounds that have a large biological significance, especially when discussing digestion.**

ANS: F PTS: 1

21. **Benzene is an aromatic hydrocarbon while cyclohexane and cyclohexene are aliphatic hydrocarbons.**

    ANS: T PTS: 1

22. **Another name for 1,2-dimethylbenzene is *m*-dimethylbenzene.**

    ANS: F PTS: 1

23.

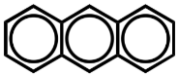

Anthracene has the structure given below and is an example of a polycyclic aromatic compound.

    ANS: T PTS: 1

24. **As the number of double bonds increases in a alkene compound, the color shifts from a higher to lower energy range.**

    ANS: T PTS: 1

25.

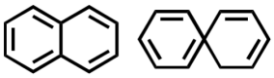

Consider the diagram below. Both materials would be considered polycyclic aromatic compounds.

    ANS: F PTS: 1

26. **Comparing unbranched alkanes and alkenes of the same length, alkenes have higher melting and boiling points.**

    ANS: F PTS: 1

27.

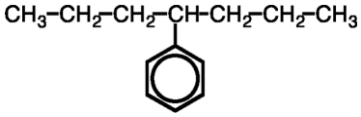

The branch name for a benzene group in the compound below is phenyl.

    ANS: T PTS: 1

Visit TestBankDeal.com to get complete for all chapters